 Name .....

Patterns of 1s and 2s

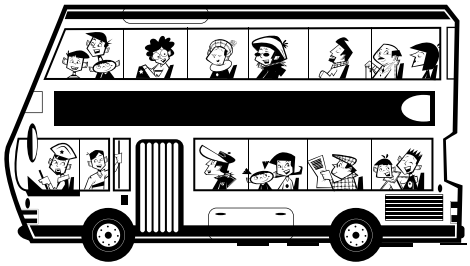

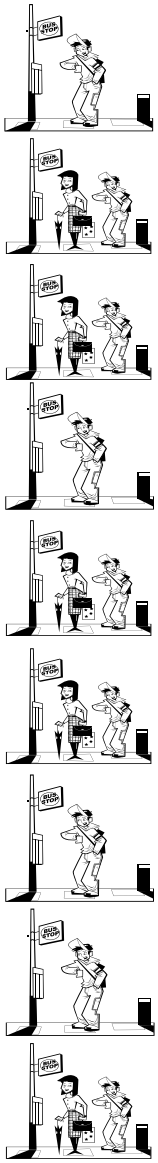

There are 17 people on a bus. Find the total number of people on the bus after people get on at each stop.

People getting on	Total on bus
1	18
2	
2	
1	
2	
2	
1	
1	
2	

Heinemann Active Maths First Level Exploring Number PPM © Pearson Education Limited 2010

I can say 1 and 2 more than a number