 Name .....

Adding to 100

Write a number sentence to show how much longer each tortoise must live to be 100 years old. Use a 1–100 number square to help.

1. 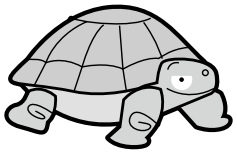

60 years old

60 + 40 = 100

2. 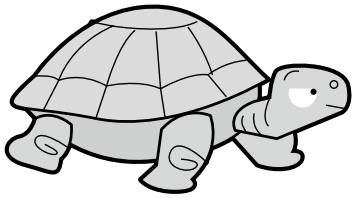

80 years old

3. 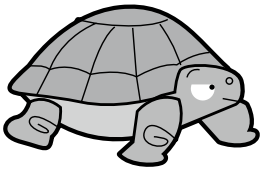

70 years old

4. 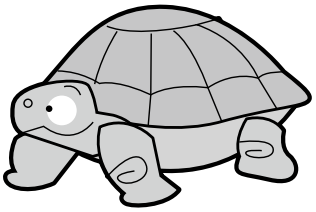

90 years old

5. 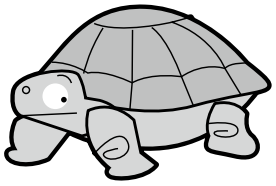

55 years old

6. 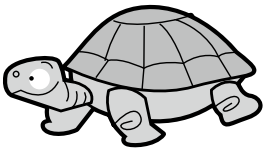

40 years old

7. 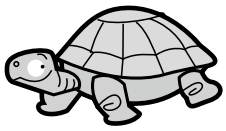

10 years old

8. 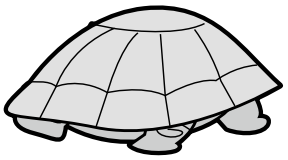

30 years old

9. 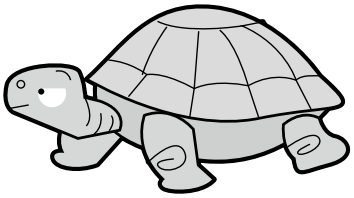

75 years old

10. 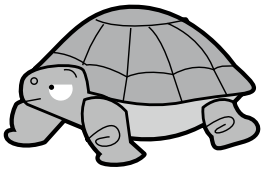

65 years old

11. 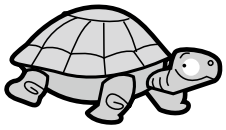

5 years old

12. 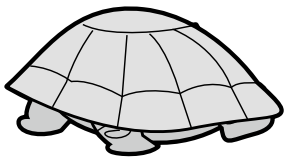

25 years old

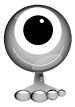

I can use a number square to help me write number sentences

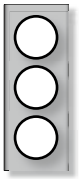

Heinemann Active Maths First Level Exploring Number PPM © Pearson Education Limited 2010