 Name .....

Subtracting

Write a number sentence to show the difference between the temperatures in each thermometer.

1.

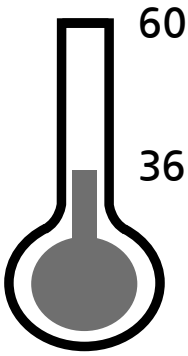

2.

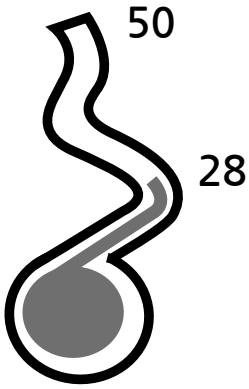

3.

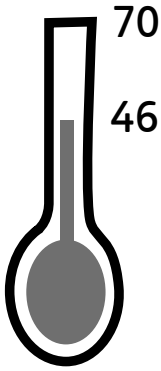

4.

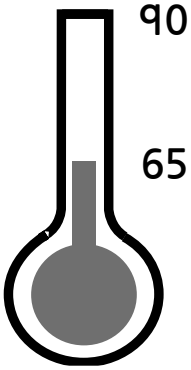

36 + = 60 _____ _____ _____

Write a number sentence to show the difference between the number of fish the two cats have eaten.

5.

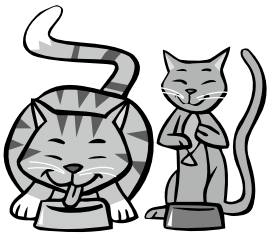

61 fish 37 fish

6.

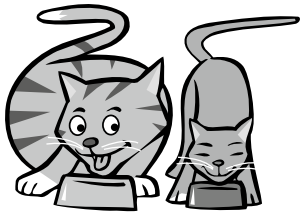

73 fish 28 fish

7.

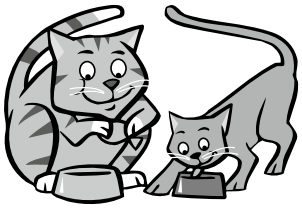

86 fish 52 fish

8.

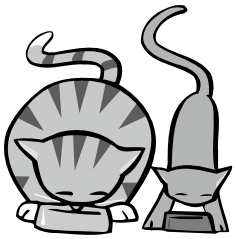

58 fish 23 fish

37 + = 61 _____ _____ _____

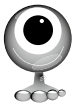

I can write complete number sentences using 2-digit numbers

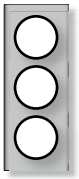

Heinemann Active Maths First Level Exploring Number PPM © Pearson Education Limited 2010