Name .....

Special offers

Find which is the better offer in each pair and say how much cheaper it is.

1. Buying 3 t-shirts

3 for 2 offer!

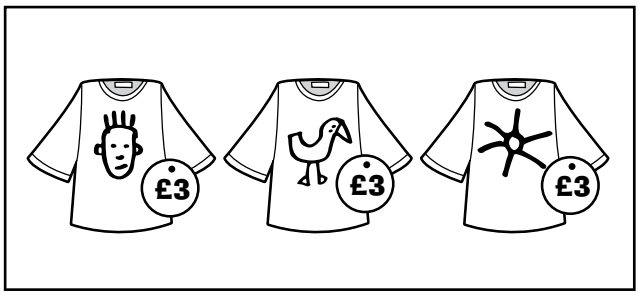

Was £13 – now half price!

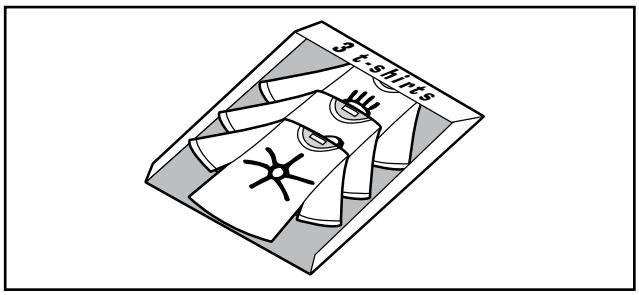

2. Buying 6 lemons

3 for 2 offer!

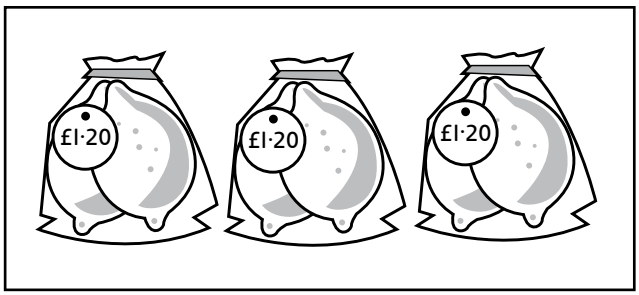

Sale – 50p each

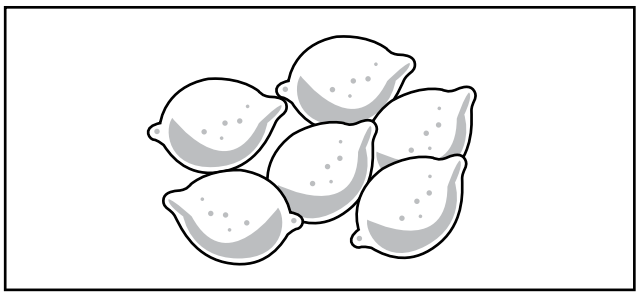

3. Buying 24 pencils

3 for 2 offer!

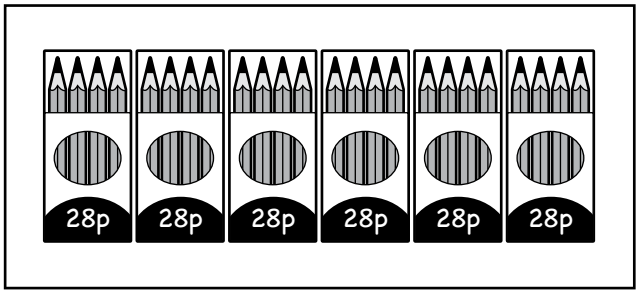

Buy one get one free!

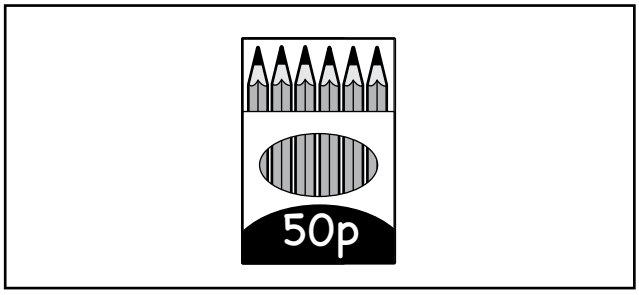

4. Make up two special offer questions on the back of this sheet for your partner to solve.

I can compare special offers and say which is cheaper

Heinemann Active Maths Second Level Beyond Number PPM © Pearson Education Limited 2011