Name .....

Wholes and tenths

Write the fractions in numbers and words.

1.

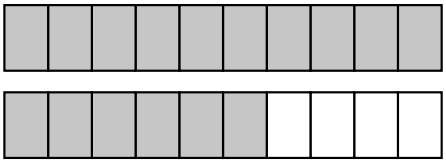

$1\frac{6}{10}$ shaded

one and six tenths

2.

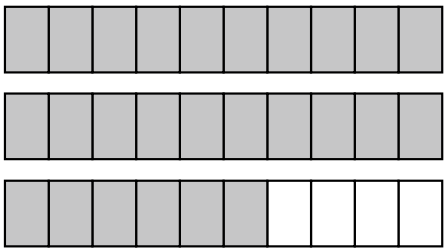

_____ shaded

_____

3.

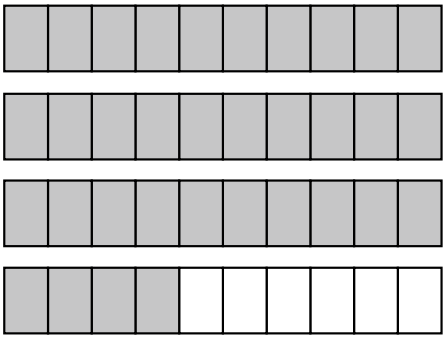

_____ shaded

_____

4.

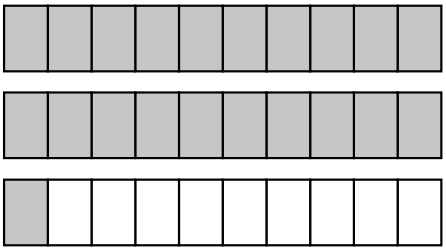

_____ shaded

_____

Colour the shapes in to show the fraction.

5.

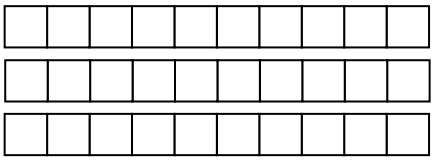

$2\frac{7}{10}$

6.

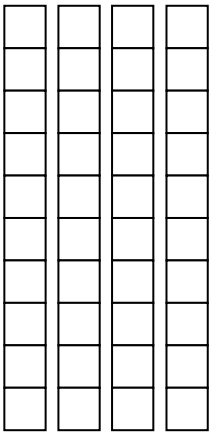

$3\frac{4}{10}$

7. $3\frac{1}{10}$

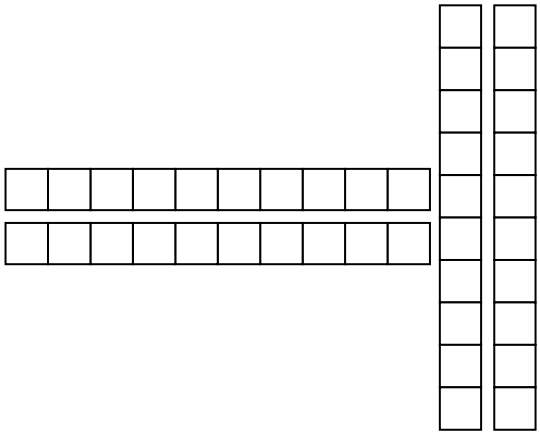

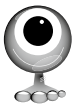

I can write tenths in words and numbers

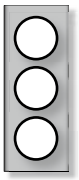

Heinemann Active Maths First Level Exploring Number PPM © Pearson Education Limited 2010