 Name .....

How many?

Circle four pieces to make each whole fruit and write a mixed number.

1.

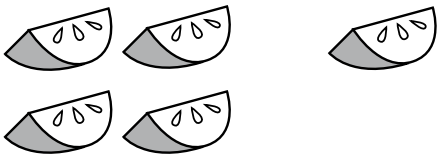

$1\frac{1}{4}$ apples

2.

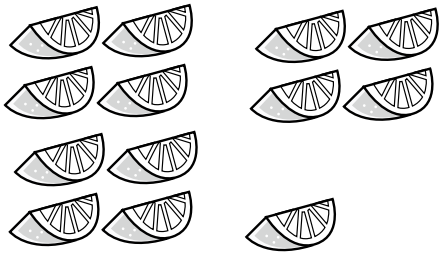

_____ lemons

3.

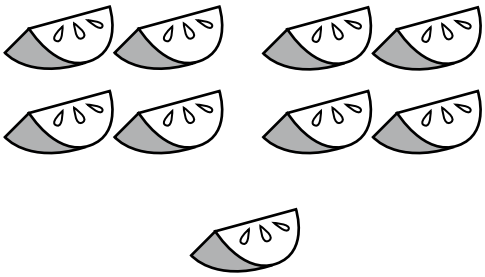

_____ apples

4.

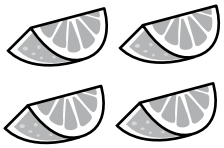

_____ oranges

5.

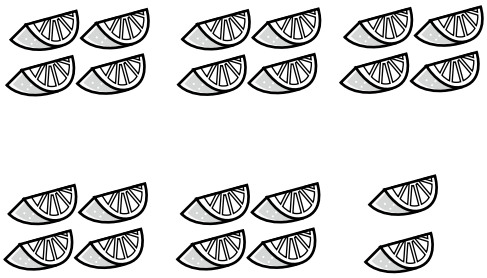

_____ lemons

6.

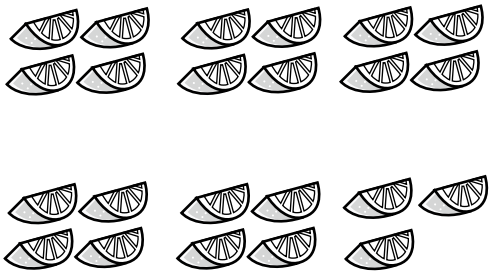

_____ lemons

7.

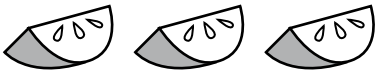

_____ apples

8.

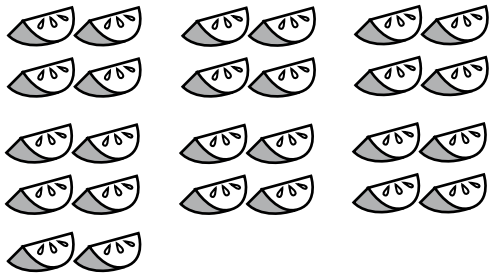

_____ apples

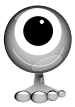

I can make the link between pictures of quarters and the way I write the fractions

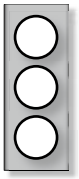

Heinemann Active Maths First Level Exploring Number PPM © Pearson Education Limited 2010