 Name .....

How many?

Write the number of pieces of fruit. What do you notice about the numbers?

1.

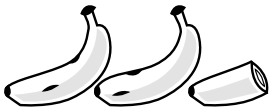

$2\frac{1}{2}$ bananas

2.

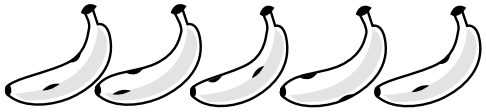

_____ bananas

3.

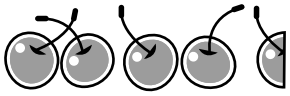

_____ cherries

4.

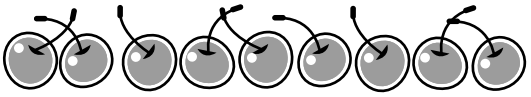

_____ cherries

5.

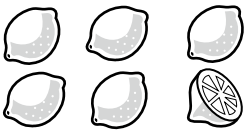

_____ lemons

6.

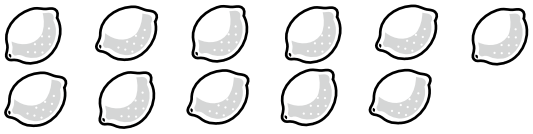

_____ lemons

7.

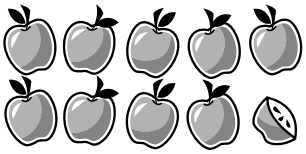

_____ apples

8.

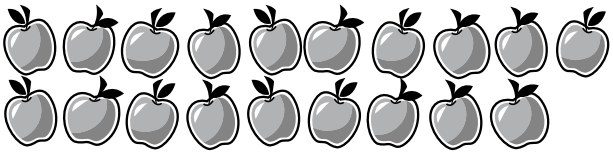

_____ apples

9.

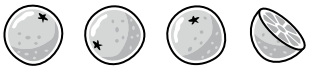

_____ oranges

10.

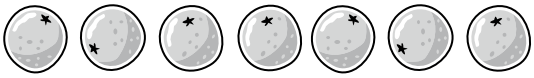

_____ oranges

11.

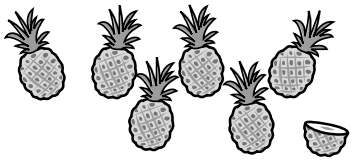

_____ pineapples

12.

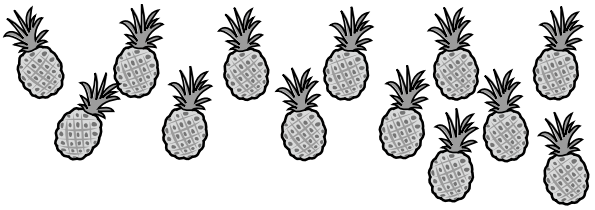

_____ pineapples

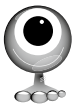

I can write a half in numbers

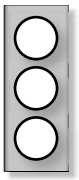

Heinemann Active Maths First Level Exploring Number PPM © Pearson Education Limited 2010