Name .....

Tenths on a number line

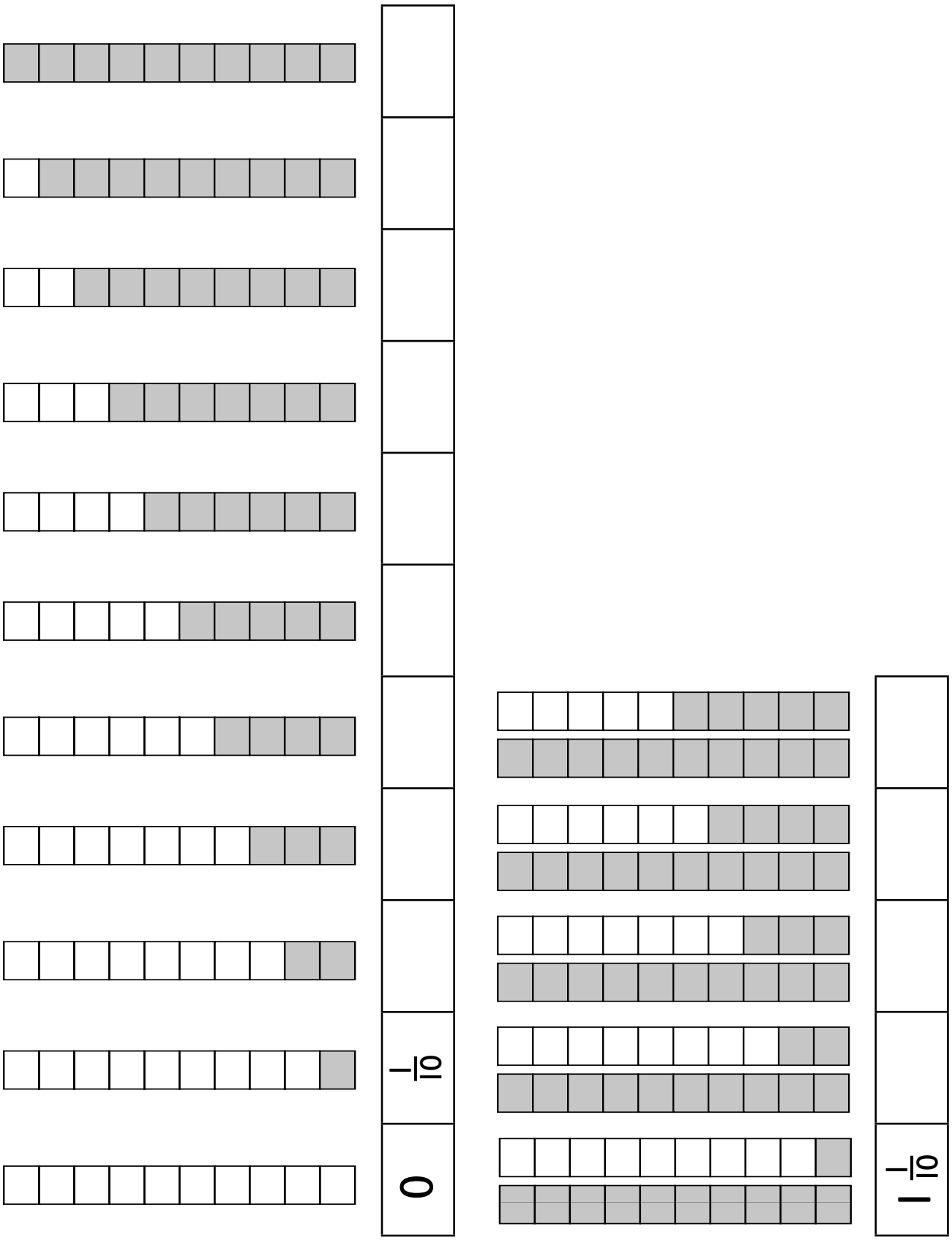

Fill in the fractions on the number line. Use the bars to help you.

I can count in tenths and record this on a number line

Heinemann Active Maths First Level Exploring Number PPM © Pearson Education Limited 2010