Name .....

Halving with none left over

Which of these groups of cubes could you share with no cubes left over? Write Yes or No for each number of cubes.

1.

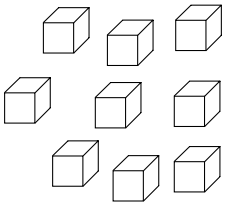

9

No

2.

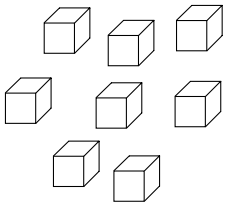

8

_____

3.

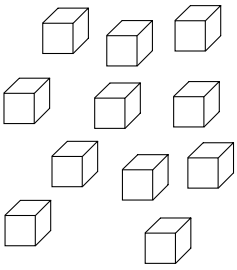

11

_____

4.

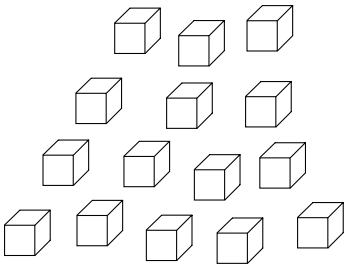

15

_____

5.

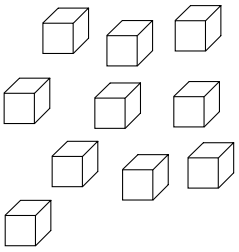

10

_____

6.

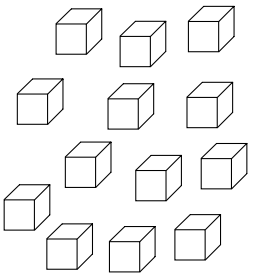

13

_____

7.

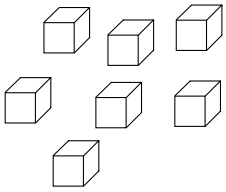

7

_____

8.

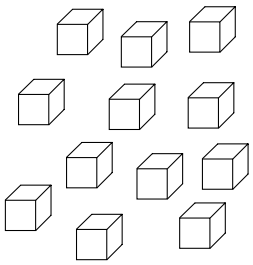

12

_____

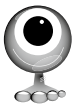

I can say when you can share a number of objects into two groups with nothing left over

Heinemann Active Maths First Level Exploring Number PPM © Pearson Education Limited 2010