Discovery EDUCATION | espresso

Name _____ Date _____

Eating apples: quarters as parts of a whole

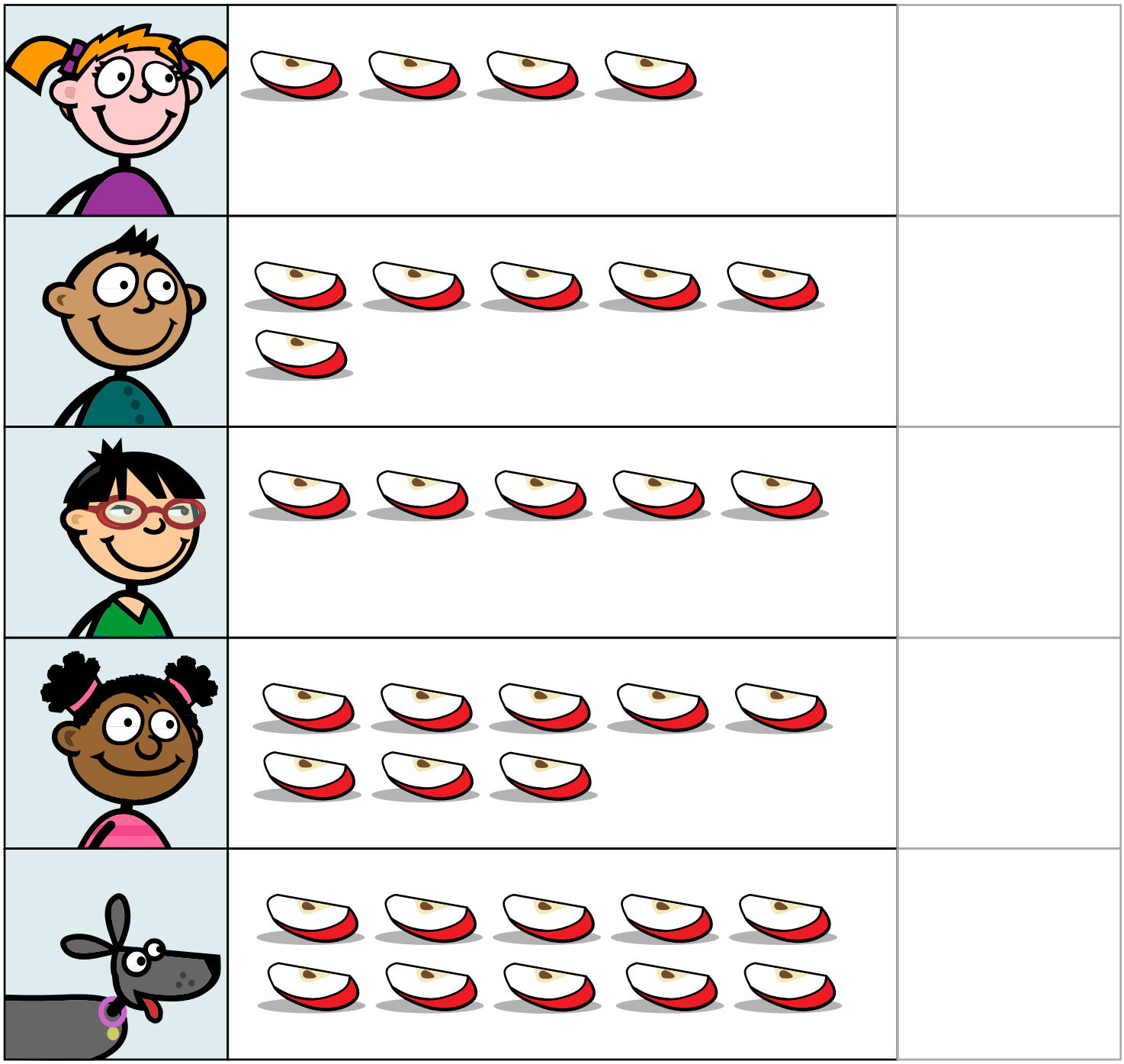

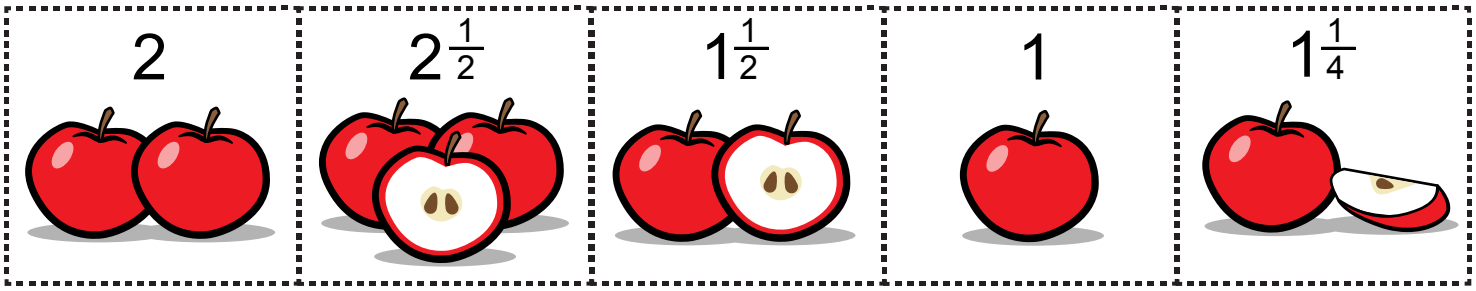

How many whole apples? Cut and paste the answer into the empty box.

© Discovery Education Europe Ltd.