Downloaded on the 23/03/20 by Anthonys Primary (acct. 150249)

9. Use your ruler to draw each of the following :-

a A **rectangle** measuring **6 cm** long and **2 cm** wide.

b A **rectangle** measuring **8 cm** long and **5 cm** wide.

c A **square** with all its sides **5 cm**.

10. a Which insect is **smaller** ?

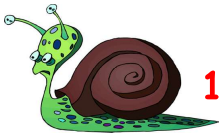

1

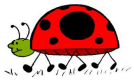

2

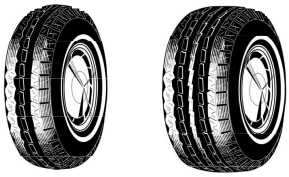

b Which tyre is **narrower** ?

1 2

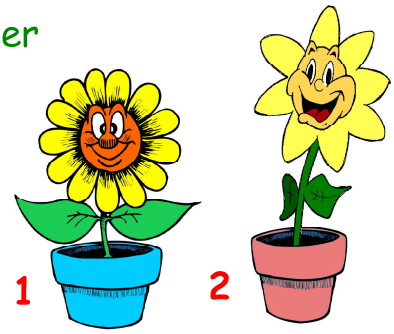

c Which flower is **taller** ?

1 2

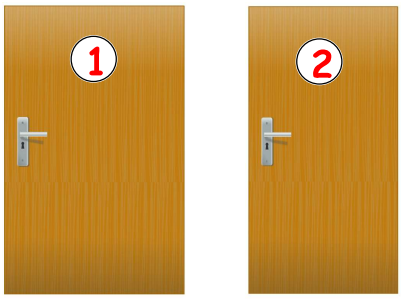

d Which door is **wider** ?

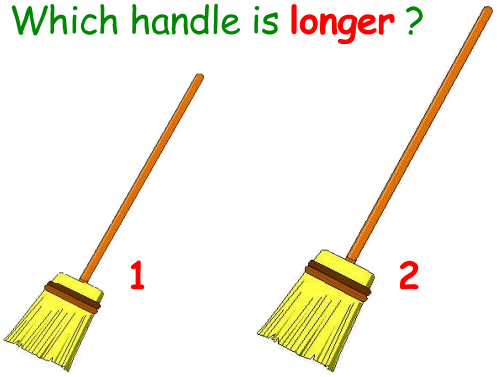

e Which handle is **longer** ?

1 2

11.

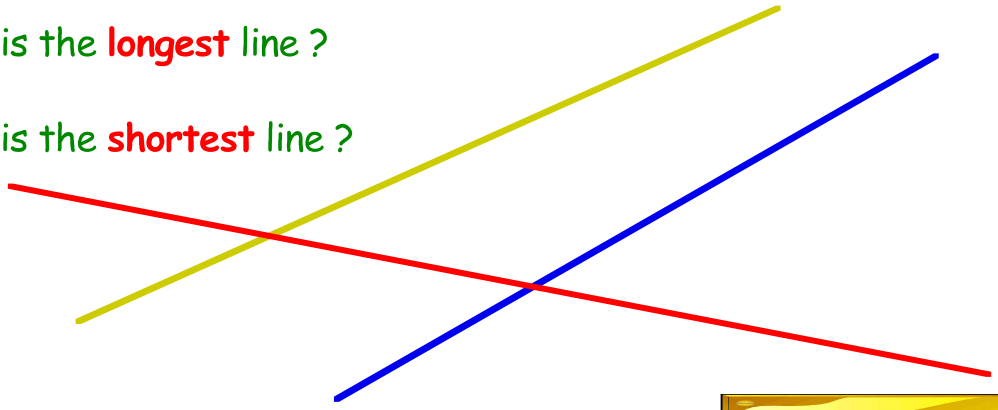

a Measure each coloured line below and write down each length.

b Which is the **longest** line ?

c Which is the **shortest** line ?

Worksheet 17·2