Finding Quarters

Shade **a quarter** of these shapes. You may need a ruler.

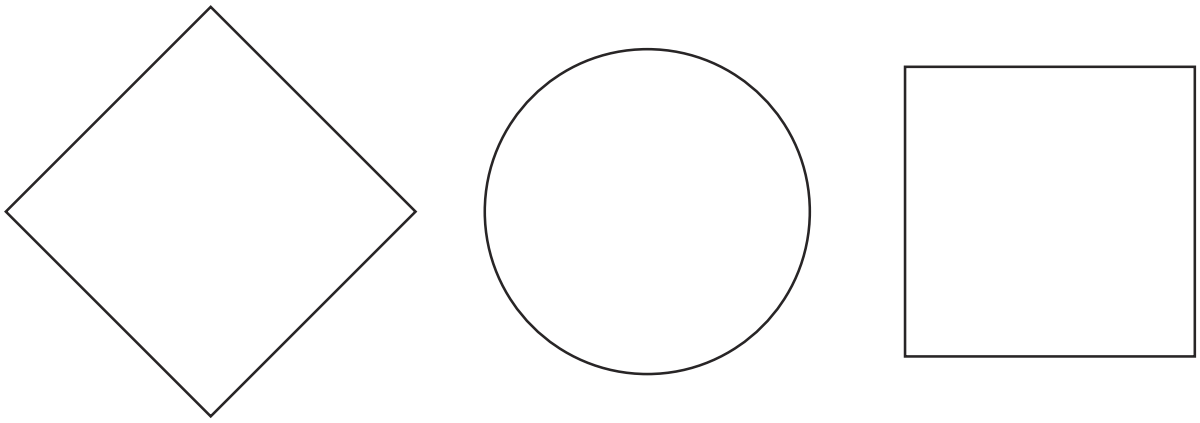

Shade **three-quarters** of these shapes.

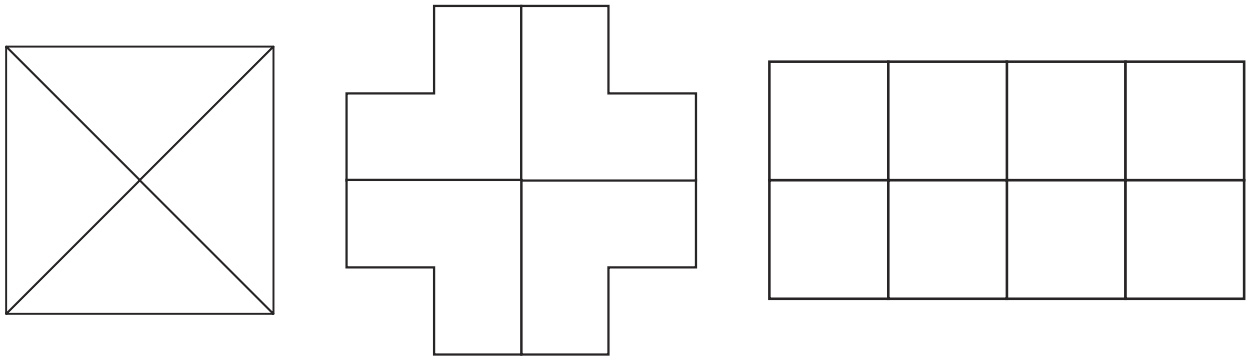

Tick (✓) the shapes that have **one quarter** shaded.

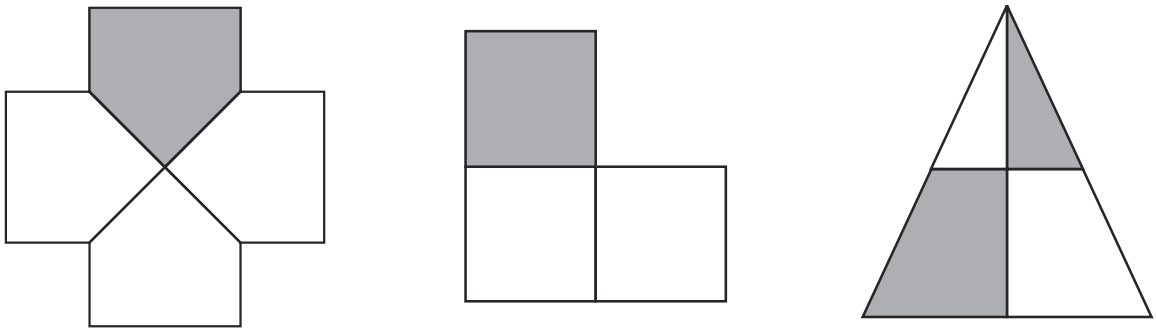

visit twinkl.com