Finding Quarters

Shade **a quarter** of these shapes. You may need a ruler.

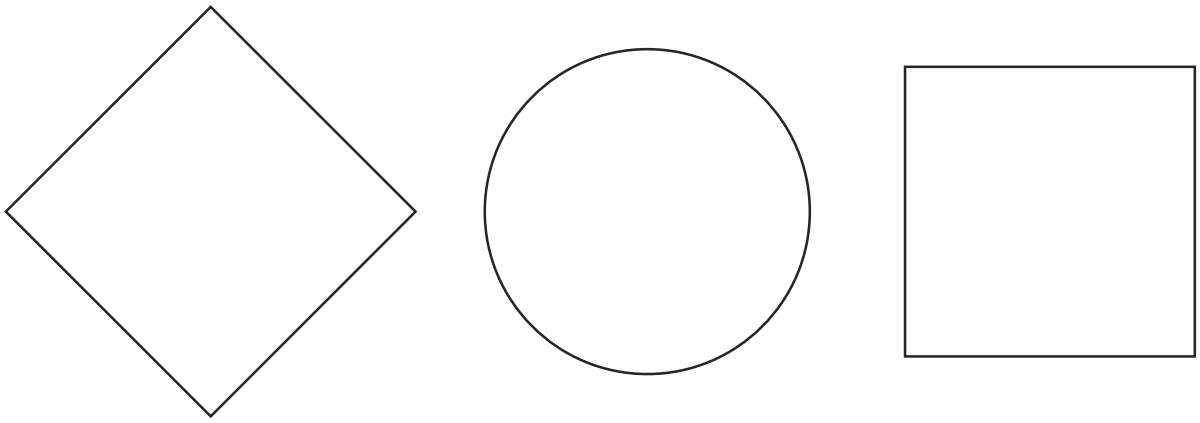

Find two ways to shade **a quarter** of this shape.

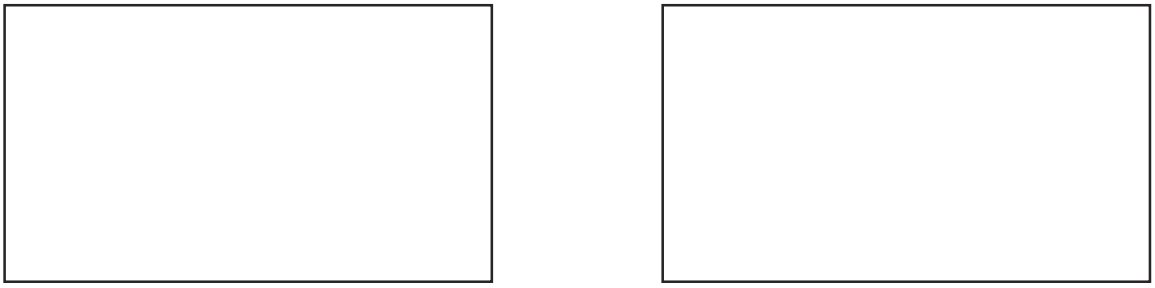

Shade **three-quarters** of these shapes.

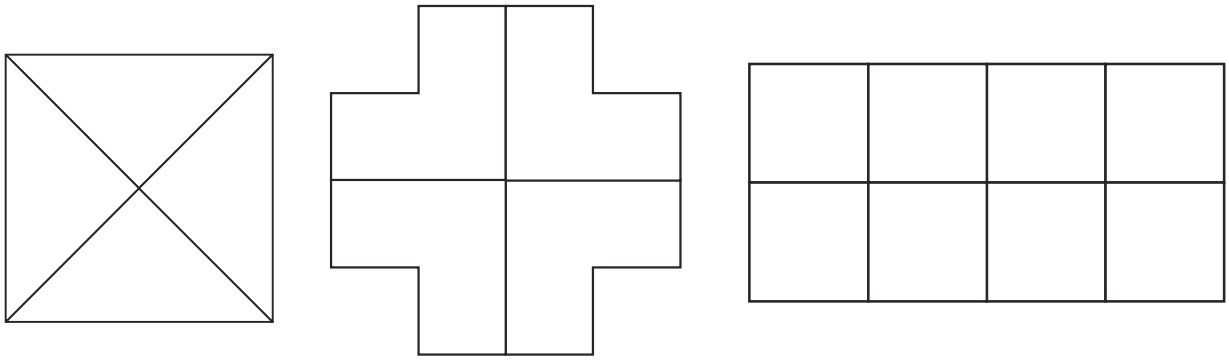

visit twinkl.com