Easter Addition to 20

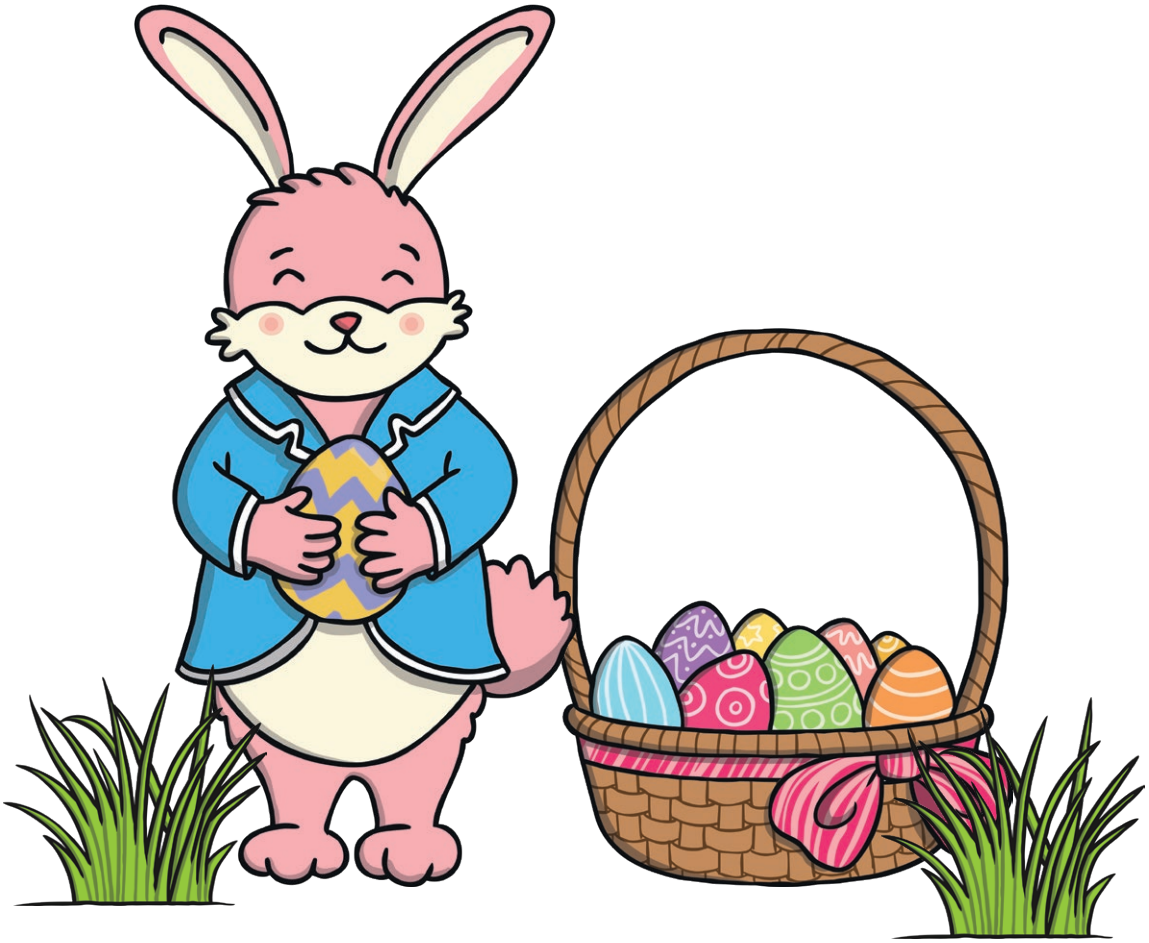

Activity Booklet

Name:

Chicks and Eggs
Ten-Frame Addition

Count the chicks and eggs shown on the ten-frames and write an addition sum.

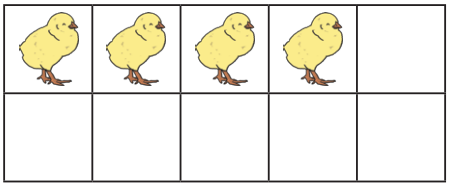
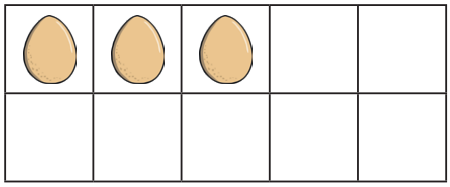

___ + ___ = ___

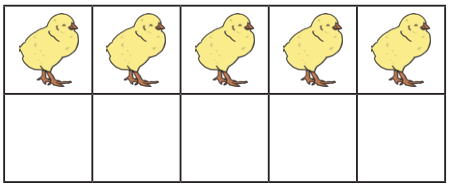
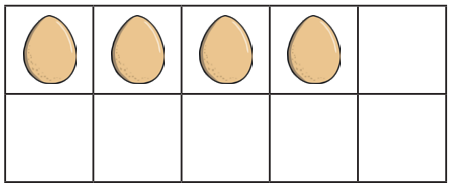

___ + ___ = ___

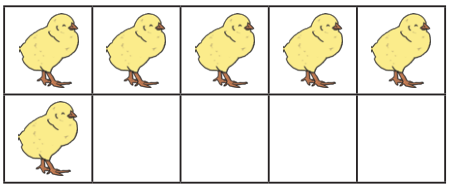
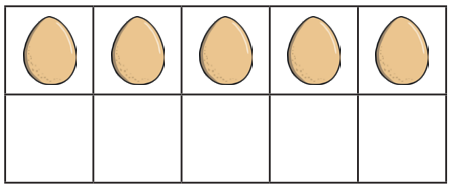

___ + ___ = ___

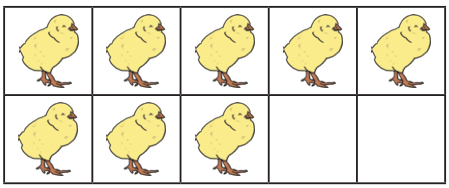
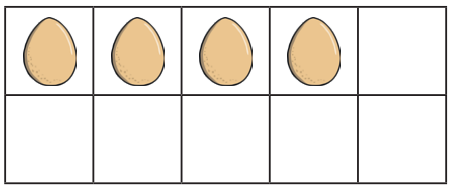

___ + ___ = ___

visit twinkl.com

Easter Bunny Number Shape Addition

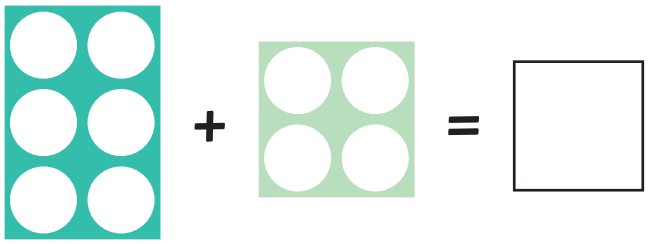

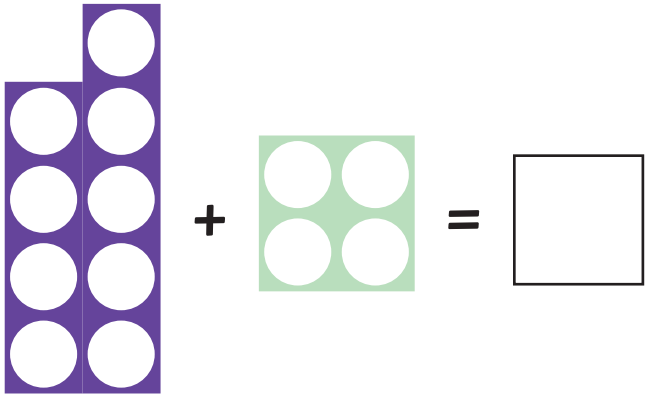

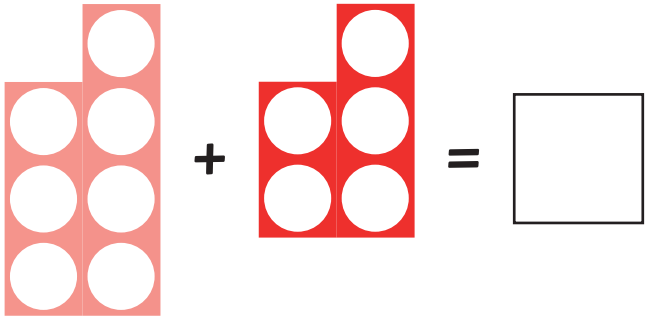

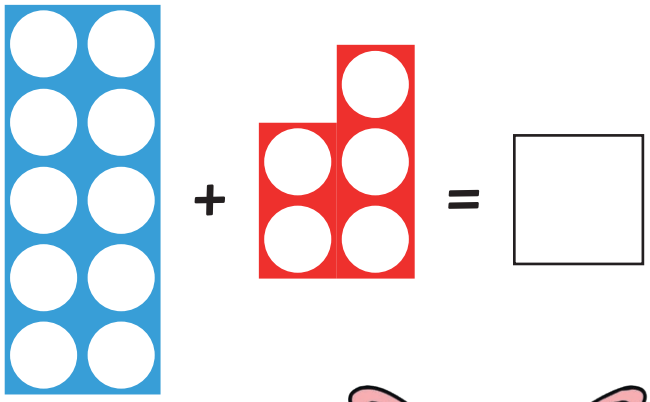

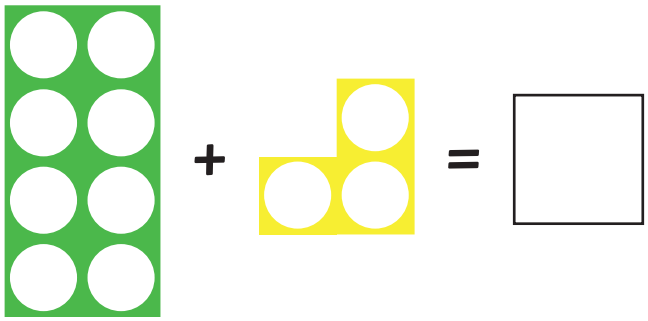

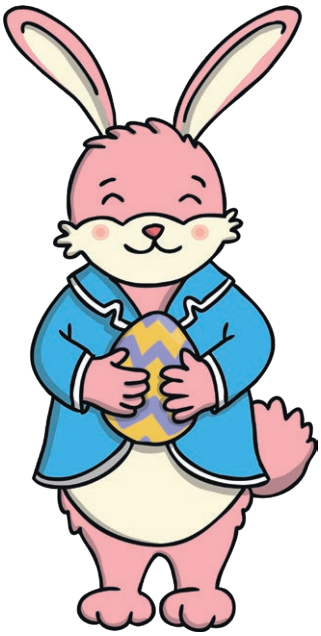

The Easter Bunny has found lots of number shapes! Use the number shapes to work out the answers to the addition questions.

visit twinkl.com

Easter Pictures Addition

Count the Easter pictures and work out how many there are in total.

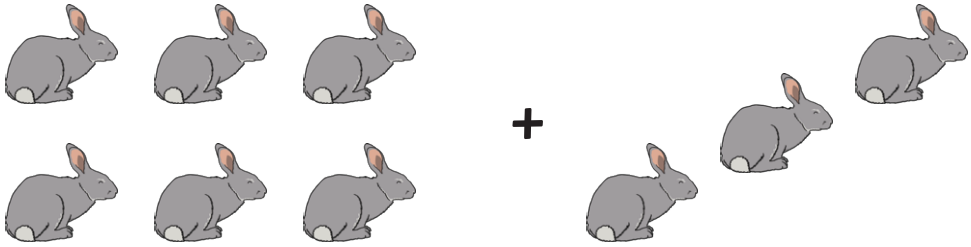

+ = ☐

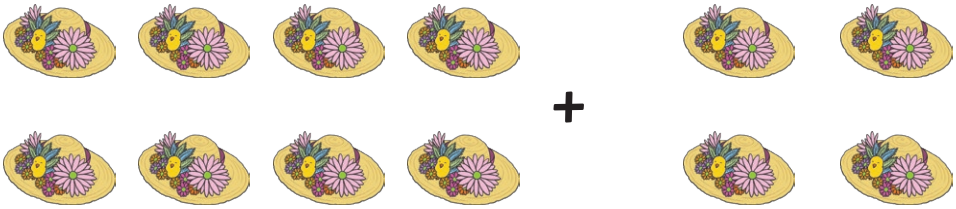

+ = ☐

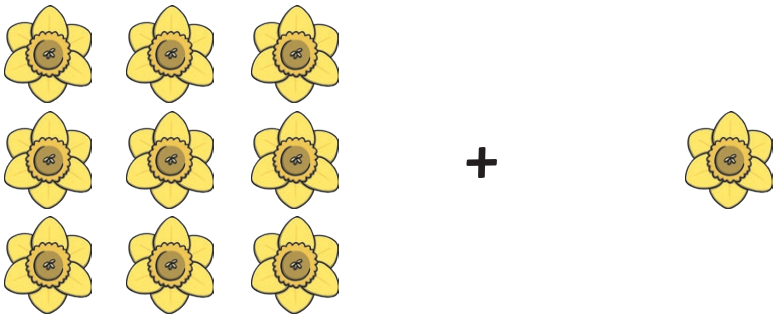

+ = ☐

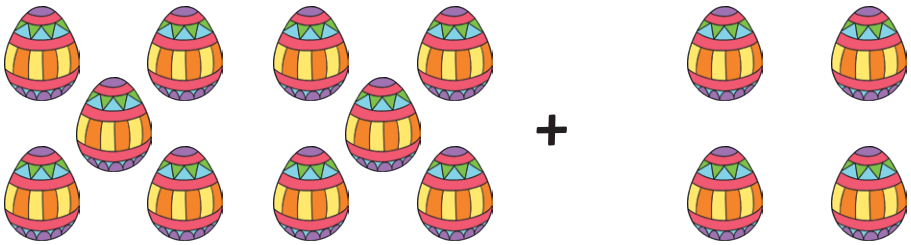

+ = ☐

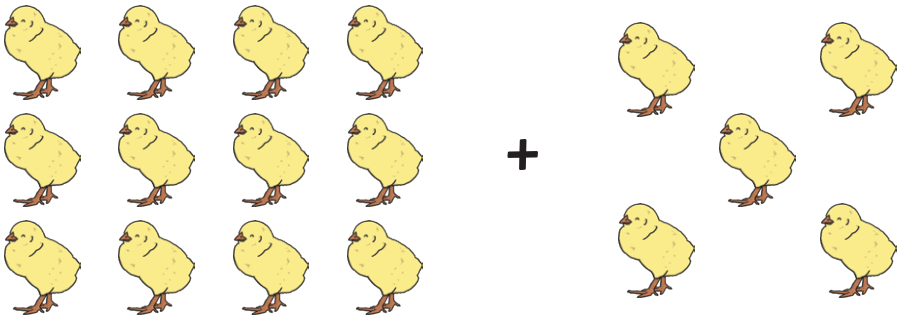

+ = ☐

visit twinkl.com

Easter Eggs Addition

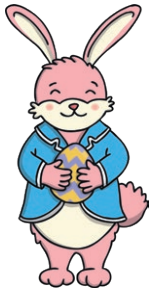

The Easter Bunny has hidden lots of Easter eggs! Count the eggs, write the addition sum and work out the answer.

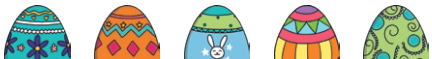

___ + ___ = ___

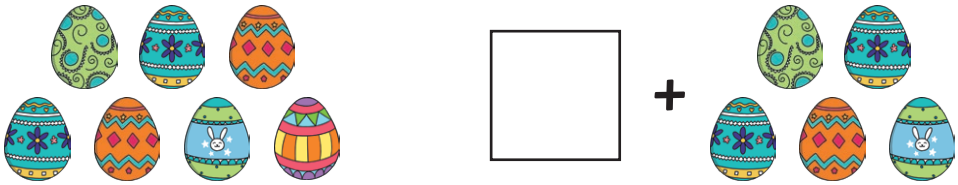

___ + ___ = ___

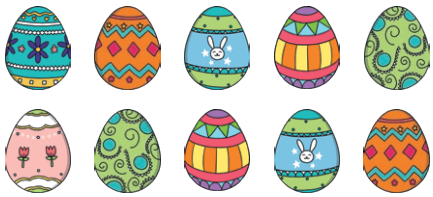

___ + ___ = ___

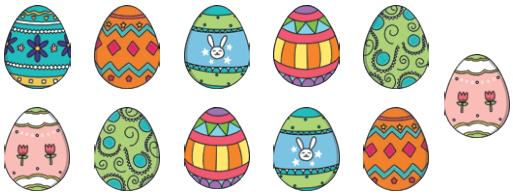

___ + ___ = ___

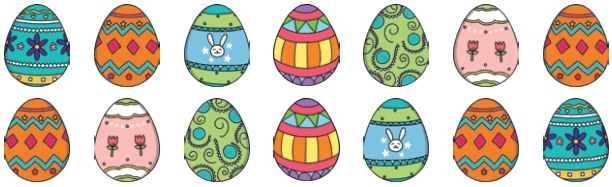

___ + ___ = ___

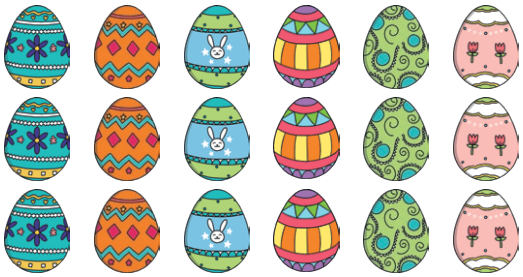

___ + ___ = ___

visit twinkl.com

Number Line Addition

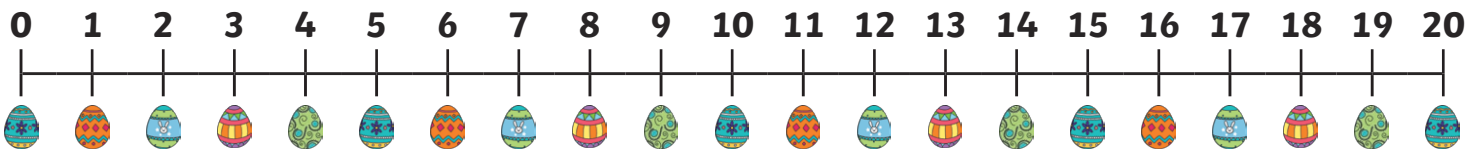

Use the number line to help you work out the answers to the addition sums.

6 + 2 = ☐

8 + 6 = ☐

7 + 3 = ☐

12 + 6 = ☐

9 + 2 = ☐

17 + 2 = ☐

10 + 5 = ☐

10 + 10 = ☐

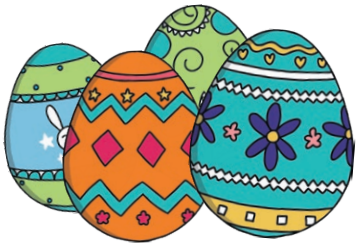

visit twinkl.com