Counting to 10

Warm up

What is the next number?

3 → ☐ 5 → ☐ 8 → ☐

Learn about

Make sure you can write the numbers properly.

0 1 2 3 4 5 6 7 8 9 10

Now try these

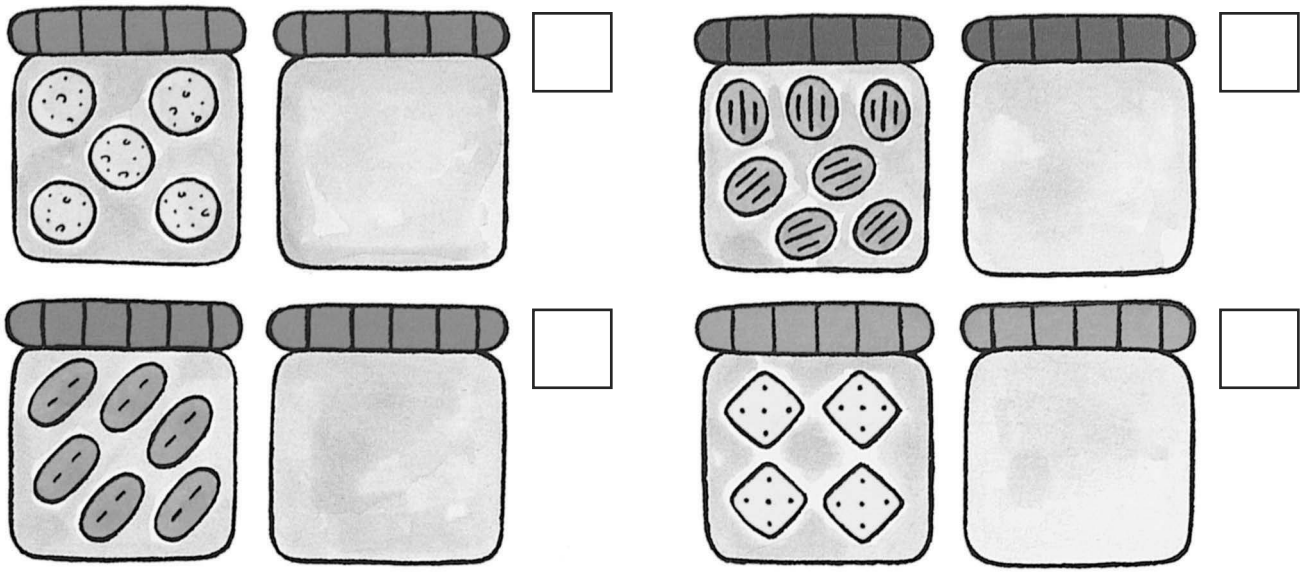

Draw the same number of biscuits in the empty jar.
Write how many you have drawn.

Measuring

Warm up

Add 2 to each number.

1 → ☐ 3 → ☐ 4 → ☐ 6 → ☐

Learn about

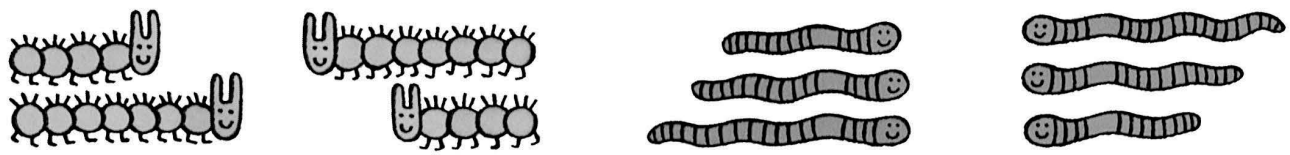

We use these words when talking about measuring.

shorter longer shortest longest

Now try these

Tick (✓) the longest in each set.

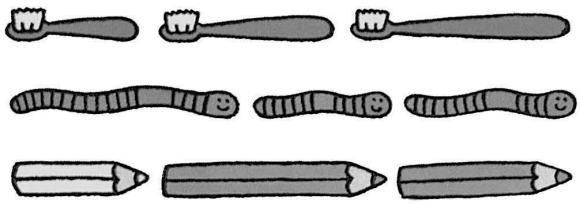

Tick (✓) the shortest in each set.

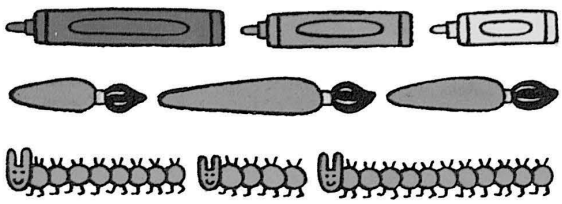

Look at the 4 items in each set. Join them up in order of size.

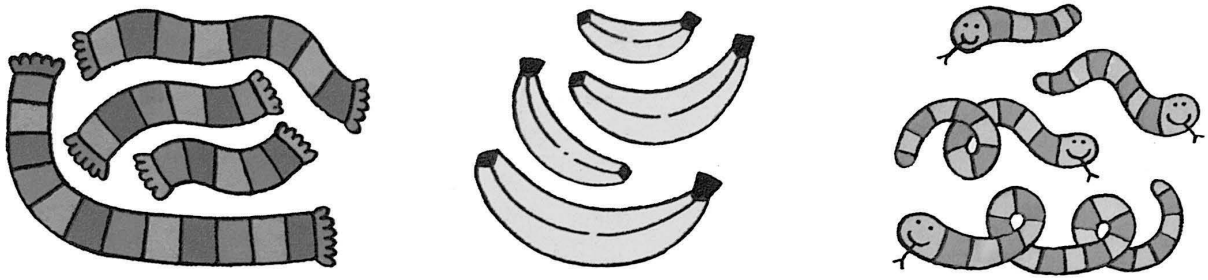

Shapes

Warm up

Write the answers.

2 − 1 = ☐ 4 − 2 = ☐ 3 − 2 = ☐

Learn about

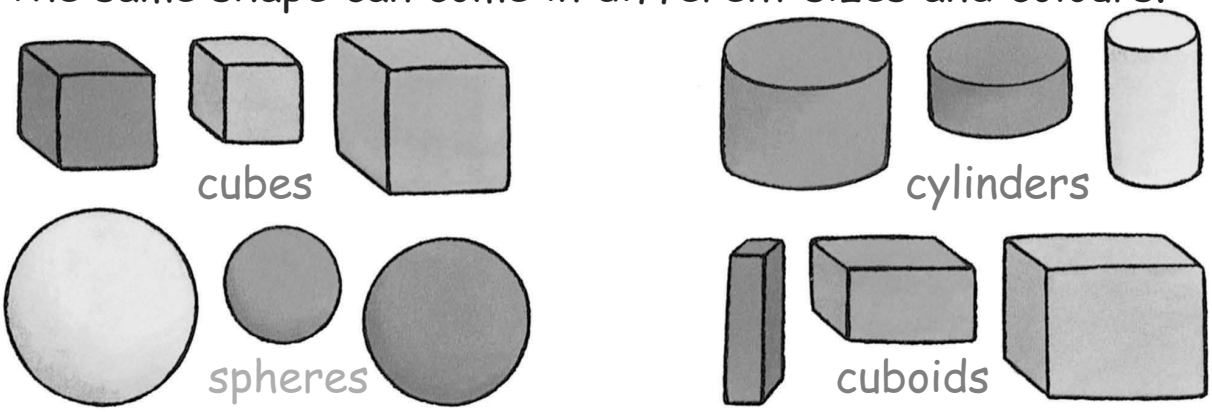

The same shape can come in different sizes and colours.

Now try these

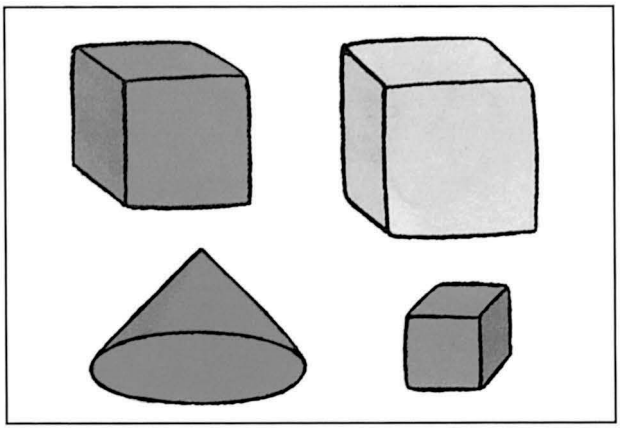

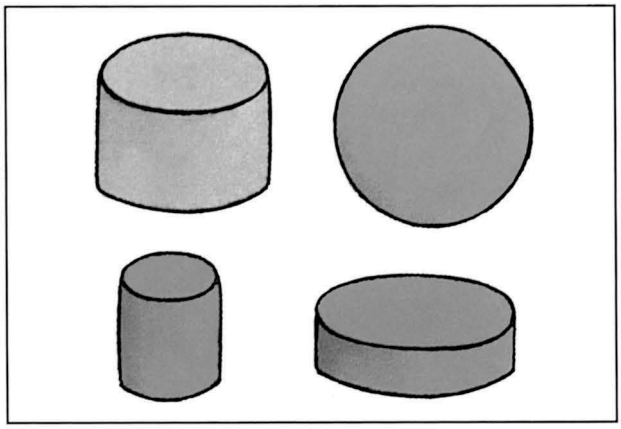

Draw a ring around the odd one out in each set.

Time

Warm up

Write the answers.

6 + 0 = ☐ 5 + 0 = ☐ 9 + 0 = ☐

Learn about

The minute hand points to 12 at o'clock times.

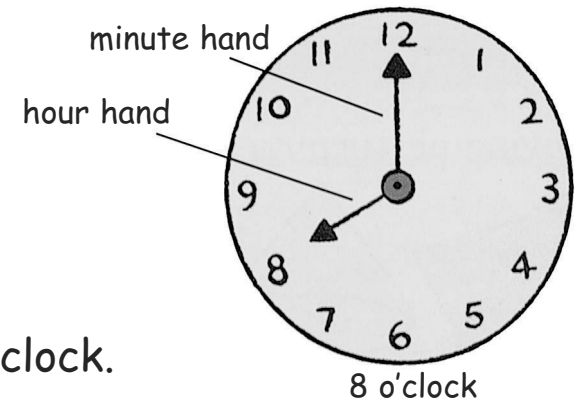

The hour hand tells you which o'clock.

Now try these

Write the times under each clock.

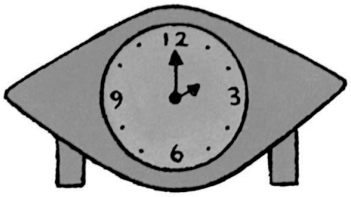

☐ o'clock

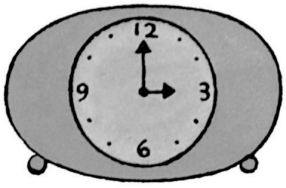

☐ o'clock

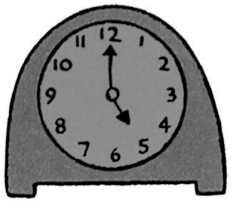

☐ o'clock

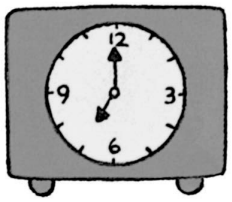

☐ o'clock

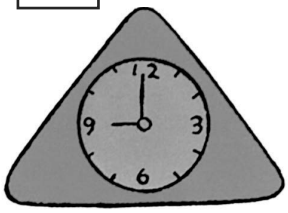

☐ o'clock

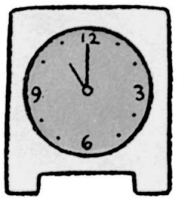

☐ o'clock