Reading Time on Analog Clocks (A)

Name: _____ Date: _____

Read each time and write it in the space under the clock.

1.
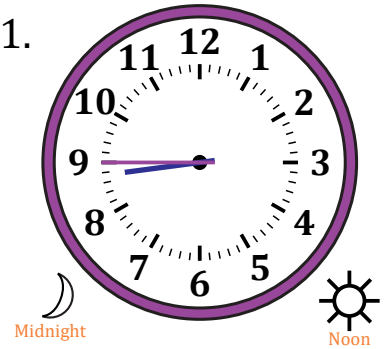

_____

2.
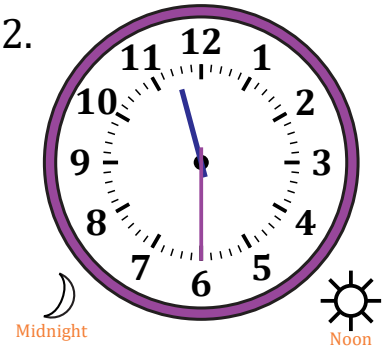

_____

3.
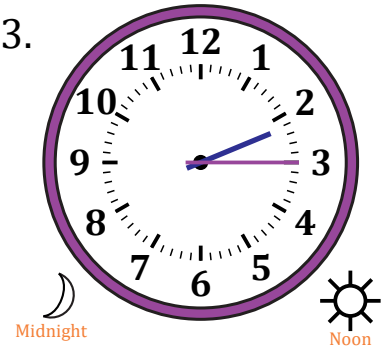

_____

4.
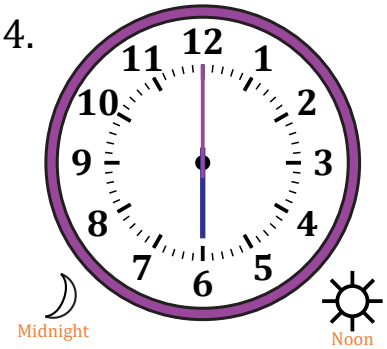

_____

5.
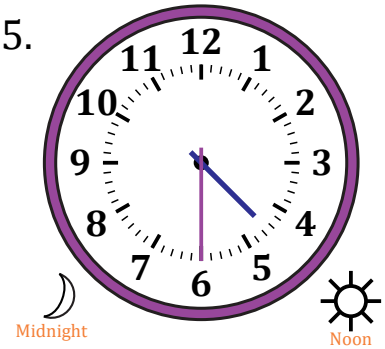

_____

6.
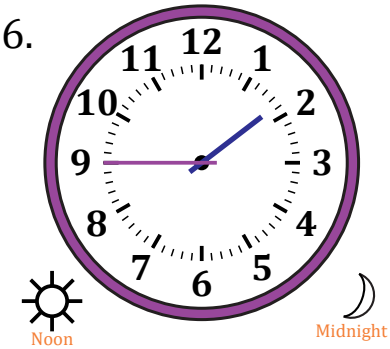

_____

7.
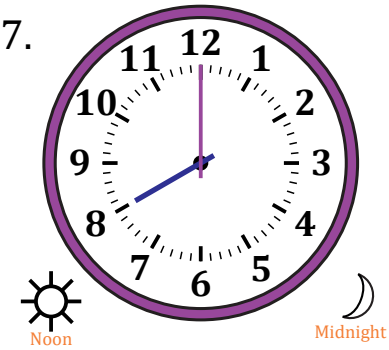

_____

8.
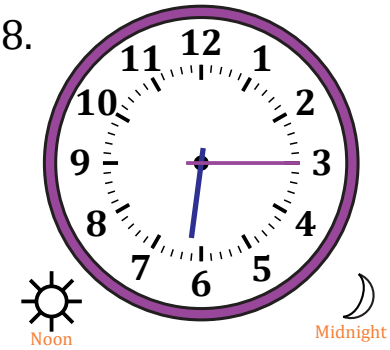

_____

9.
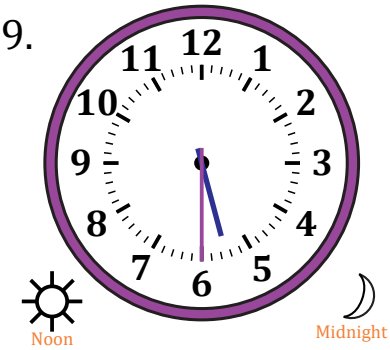

_____

10.
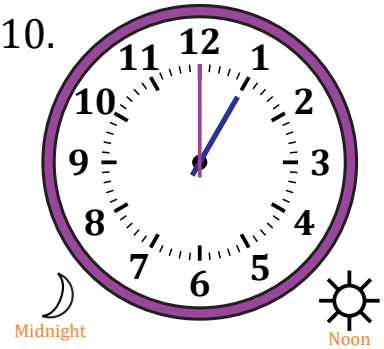

_____

11.
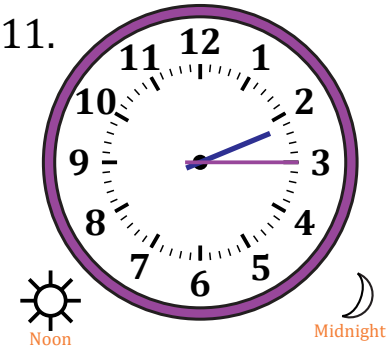

_____

12.
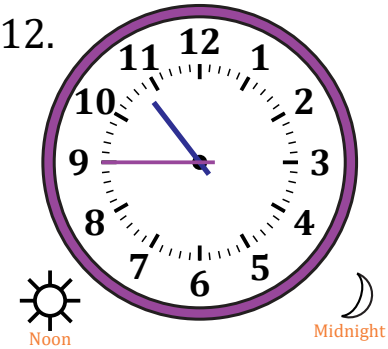

_____

Reading Time on Analog Clocks (A) Answers

Name: _____ Date: _____

Read each time and write it in the space under the clock.

1. 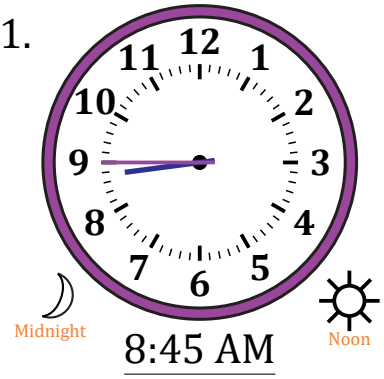

8:45 AM

2. 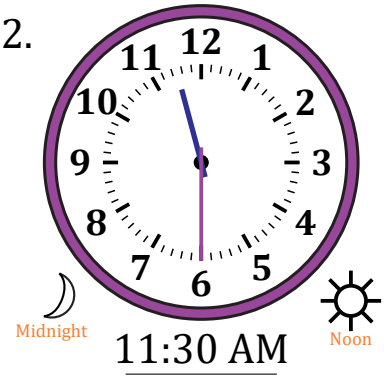

11:30 AM

3. 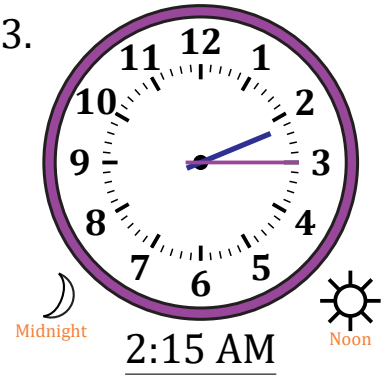

2:15 AM

4. 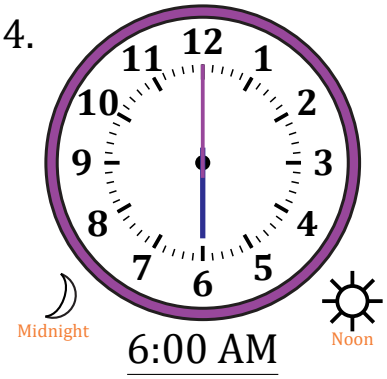

6:00 AM

5. 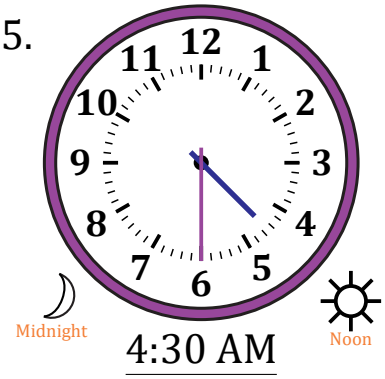

4:30 AM

6. 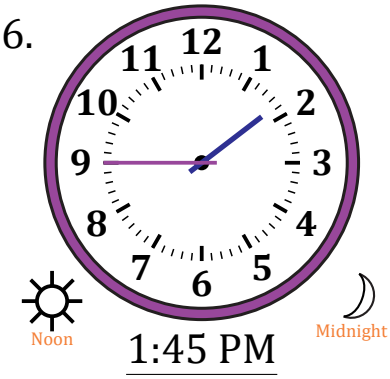

1:45 PM

7. 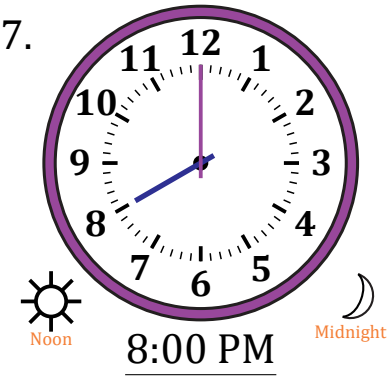

8:00 PM

8. 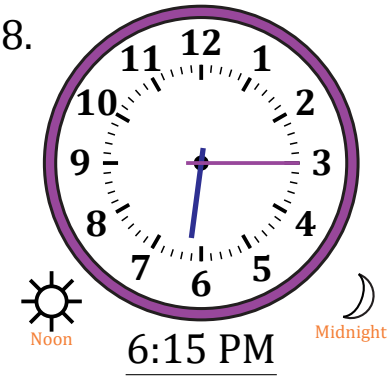

6:15 PM

9. 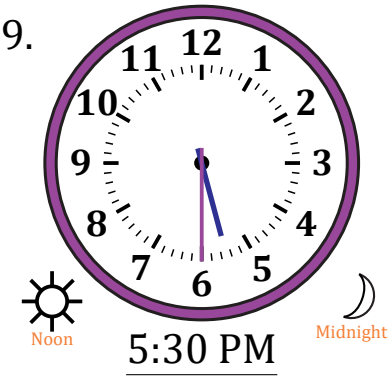

5:30 PM

10. 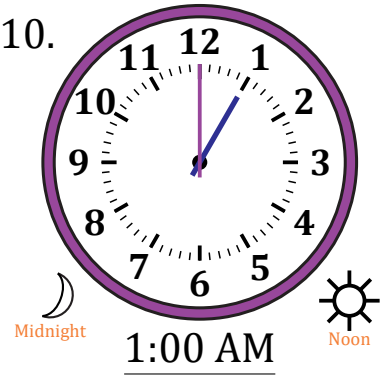

1:00 AM

11. 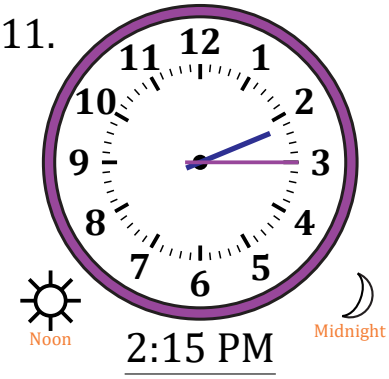

2:15 PM

12. 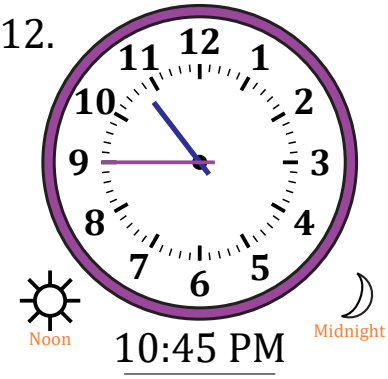

10:45 PM