Reading Time on Analog Clocks (A)

Name: _____ Date: _____

Read each time and write it in the space under the clock.

1.
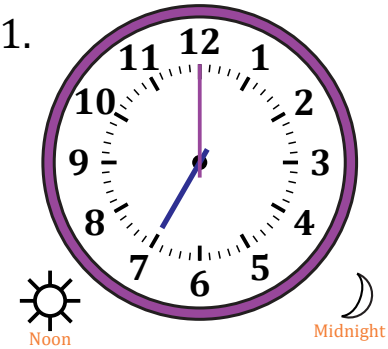

_____

2.
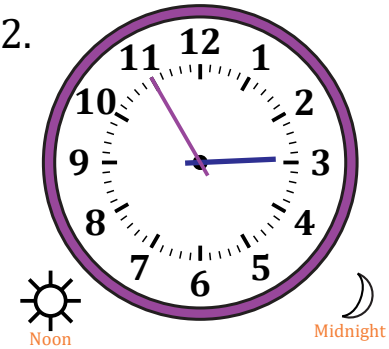

_____

3.
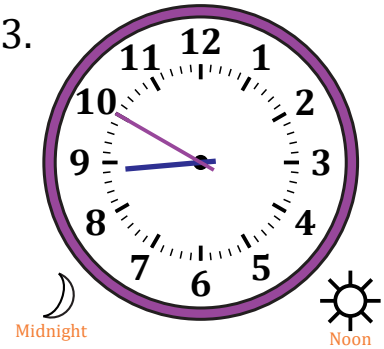

_____

4.
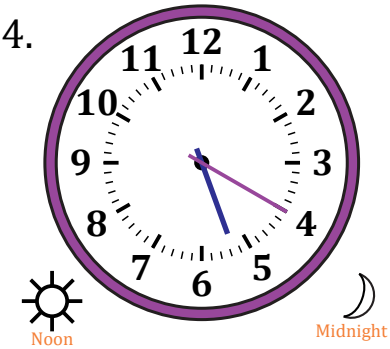

_____

5.
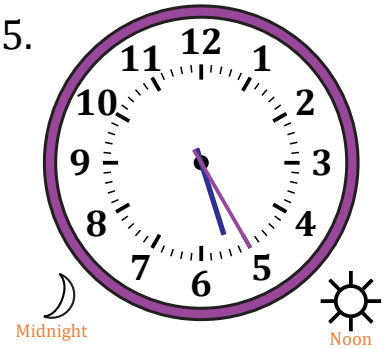

_____

6.
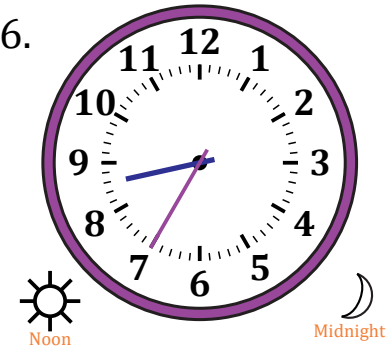

_____

7.
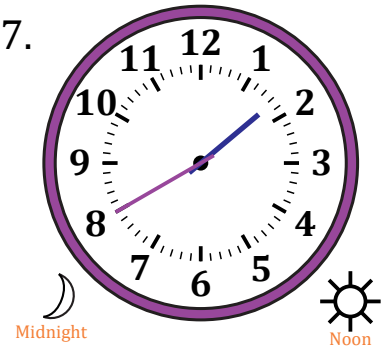

_____

8.
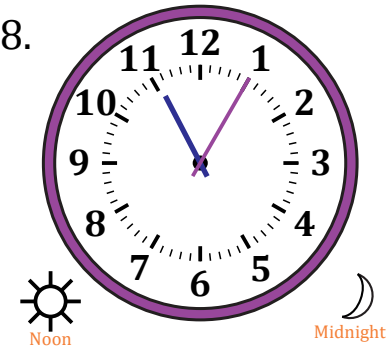

_____

9.
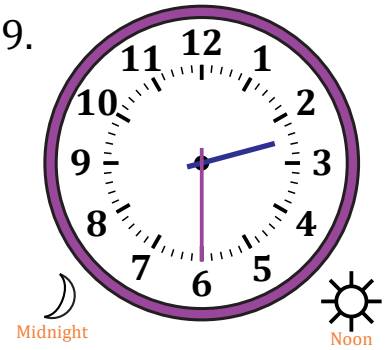

_____

10.
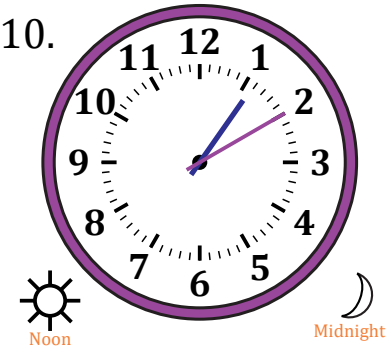

_____

11.
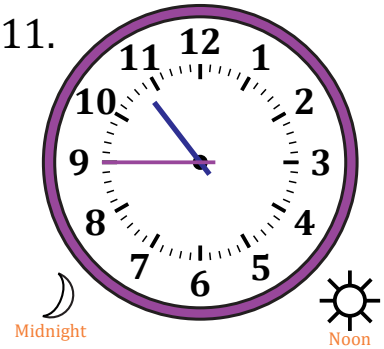

_____

12.
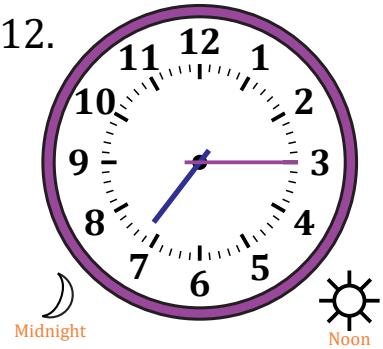

_____

Reading Time on Analog Clocks (A) Answers

Name: _____ Date: _____

Read each time and write it in the space under the clock.

1. 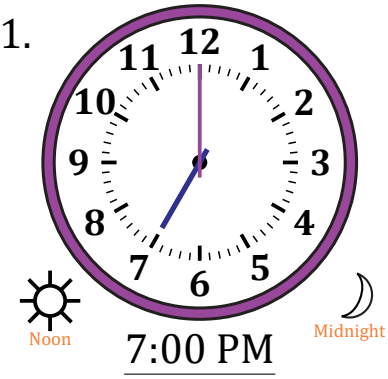

7:00 PM

2. 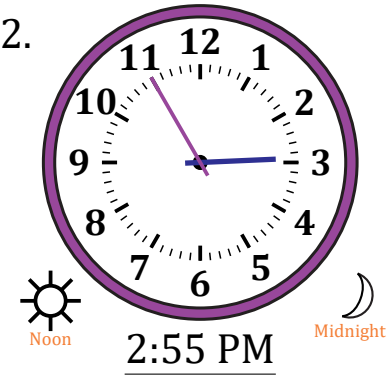

2:55 PM

3. 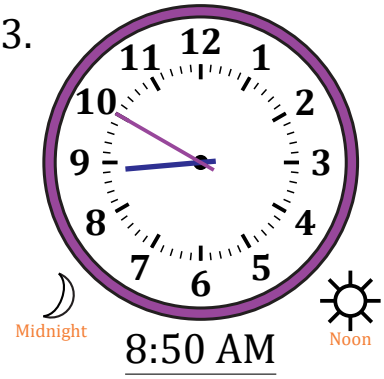

8:50 AM

4. 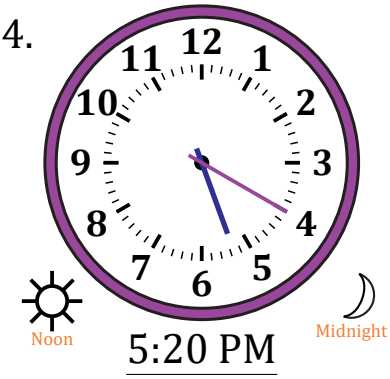

5:20 PM

5. 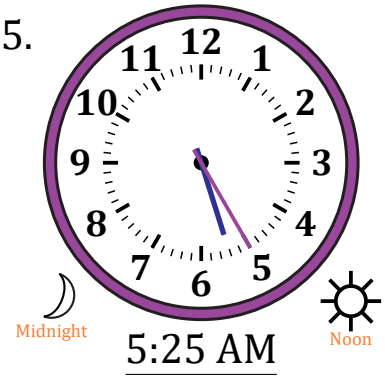

5:25 AM

6. 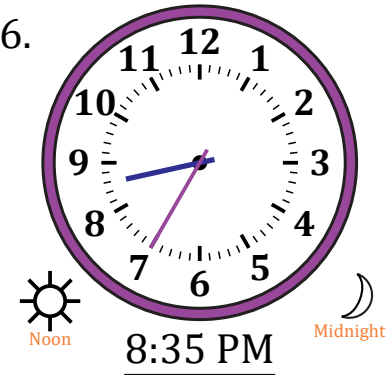

8:35 PM

7. 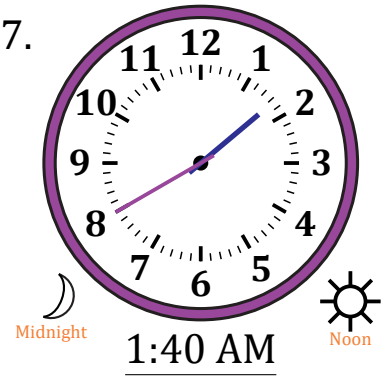

1:40 AM

8. 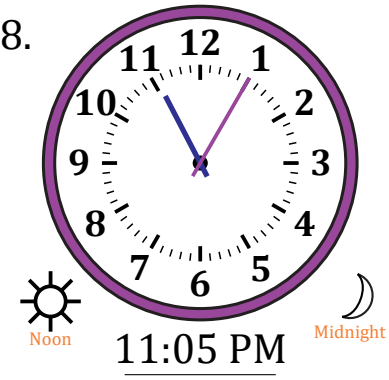

11:05 PM

9. 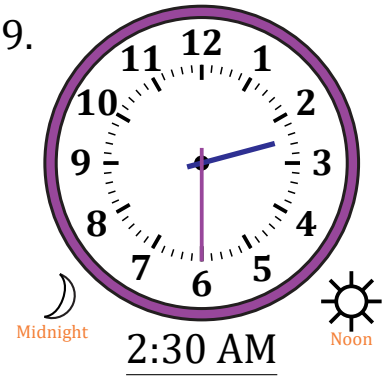

2:30 AM

10. 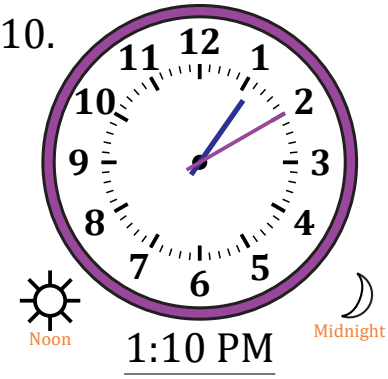

1:10 PM

11. 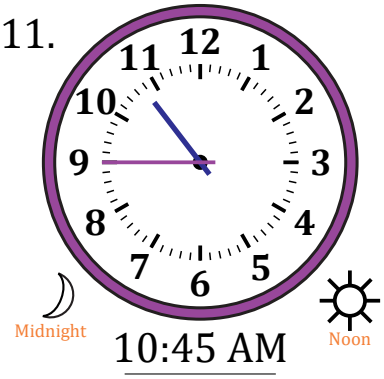

10:45 AM

12. 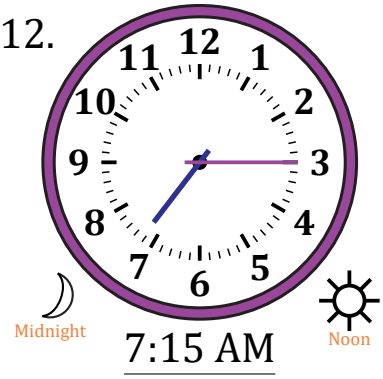

7:15 AM