Describe turns

1 Match the shapes to the turns.

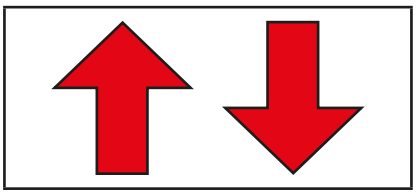

quarter turn

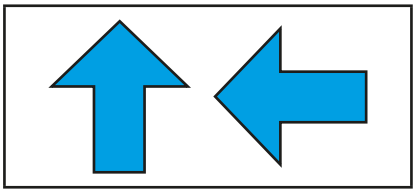

half turn

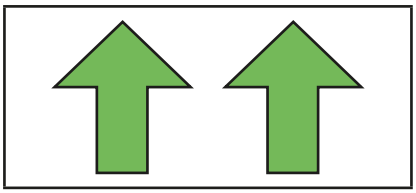

full turn

2 Draw what the shapes will look like after each turn.

a)

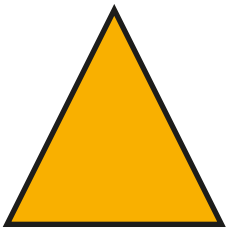

a half turn

b)

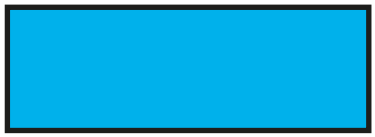

a quarter turn

c)

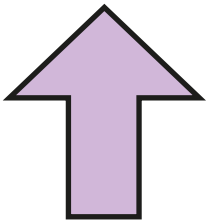

a three-quarter turn

3 Complete the sentences to describe the turns.

quarter | half | three-quarter | full

a)

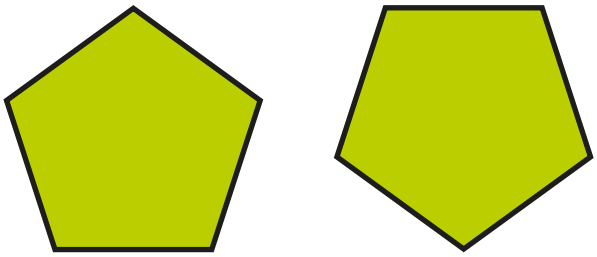

The pentagon has turned

a _____ turn

b)

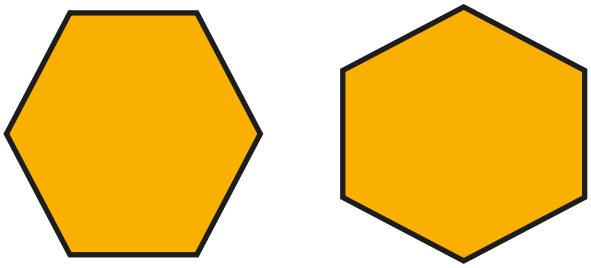

The hexagon has turned

a _____ turn

Is there more than one answer for each shape?

4

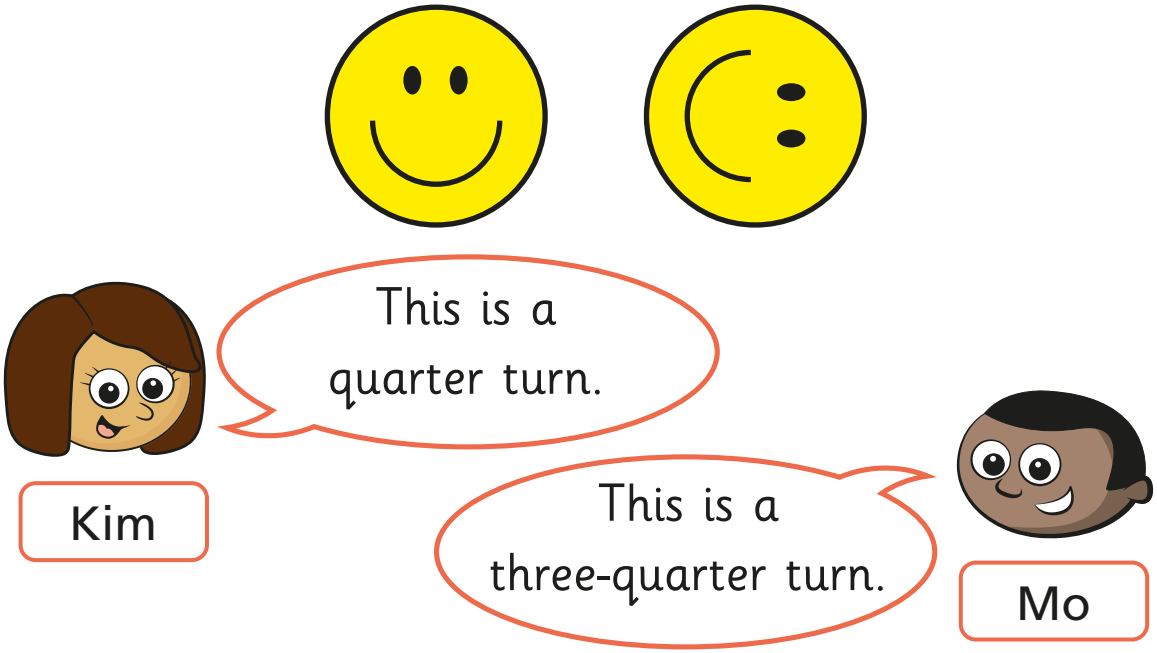

Kim and Mo are describing turns.

Who do you agree with? _____

Talk about it with a partner.

© White Rose Maths 2020