Flashback 4

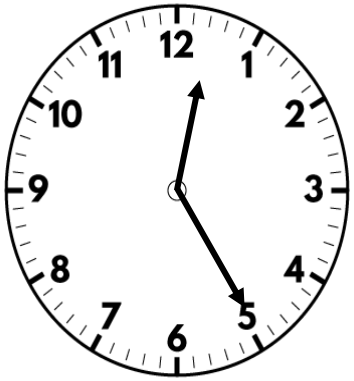

1) Which clubs does Tim go to?

	Sam	Beth	Tim	Jane	Paul
Art Club	✓		✓	✓	
Chess Club	✓	✓			✓
Cooking Club		✓	✓		✓

2) Write 14 in tally marks.

3) Subtract 75p from £4 and 16p

4) What is 100 more than 382?

White Rose Maths

Flashback 4

Year 3 | Week 6 | Day 4

1)

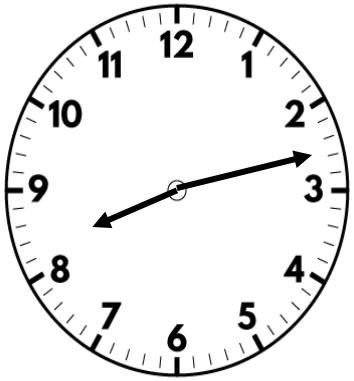

Which children go to Chess and Cooking Club?

	Sam	Beth	Tim	Jane	Paul
Art Club	✓		✓	✓	
Chess Club	✓	✓			✓
Cooking Club		✓	✓		✓

2) Hannah buys a comic for £3 and 75p

How much change does she get from a £10 note?

3) What is 32 divided by 8?

4) Which is greater, 345 or 354?

White Rose Maths

Flashback 4

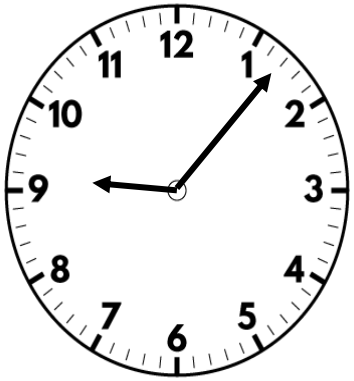

1) Find the difference between the number of visitors on Wednesday and Friday.

Day	Number of visitors
Wednesday	132
Thursday	194
Friday	321

2) Alex has a £20 note. She buys a purse for £12 and 49p. How much change does she receive?

3) What is 320 divided by 8?

4) Partition the number 492

White Rose Maths

Flashback 4

1)

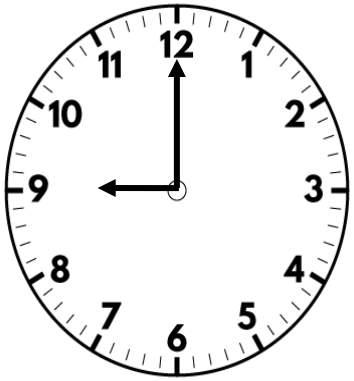

How many tens are there in 100?

2) How many visitors were there all weekend?

Day	Number of visitors
Saturday	493
Sunday	413

3) Find the difference between £4 and 42p and £2 and 50p

4) What is 8 × 6?

White Rose Maths

Flashback 4

1)

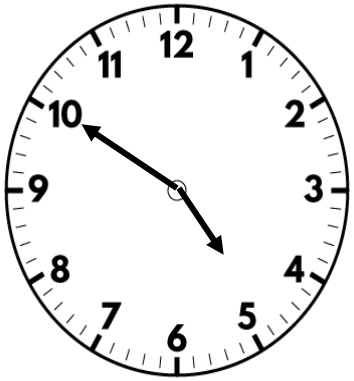

Which unit of measurement is the best to measure a 5p coin?

millimetres centimetres metres

2) How many more visitors were there on Saturday?

Day	Number of visitors
Saturday	●●●●●
Sunday	●●

Key

● = 100 visitors

3) Write 376p in pounds and pence.

4) What is 32 divided by 4?

White Rose Maths