Greater Than or Less Than

Compare these numbers in numerals and words. Circle the correct sign.

56	> < =	forty-nine
two tens and three ones	> < =	32
87	> < =	eighty-seven
sixty-three	> < =	36

visit twinkl.com

100	> < =	nine tens and two ones
83	> < =	thirty-eight
26	> < =	two tens and nine ones
fifteen	> < =	50

visit twinkl.com

Greater Than or Less Than **Answers**

Compare these numbers in numerals and words. Circle the correct sign.

56	**>** < =	forty-nine
two tens and three ones	> **<** =	32
87	> < **=**	eighty-seven
sixty-three	**>** < =	36

100	> < =	nine tens and two ones
83	> < =	thirty-eight
26	> < =	two tens and nine ones
fifteen	> < =	50