Flashback 4

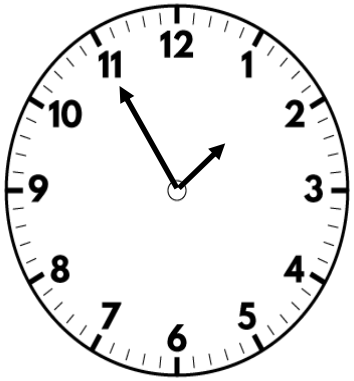

1) Calculate 38 ÷ 3

2) What is 13 × 3?

3) What is 90 × 3?

4) Subtract 45 from 450

White Rose Maths

Flashback 4

1)

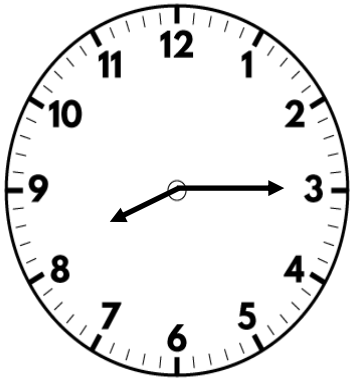

There are 12 cakes in a shop.
There are 3 times as many pies as cakes.
How many pies are there?

2) Divide 42 by 3

3) What is 160 ÷ 8?

4) Calculate 145 + 137

White Rose Maths

Flashback 4

Year 3 | Week 5 | Day 1

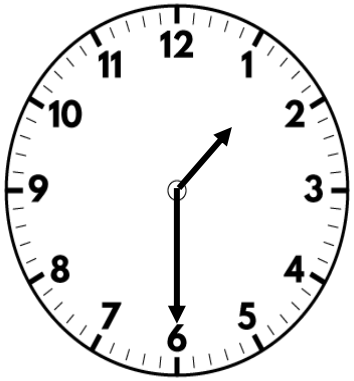

1)

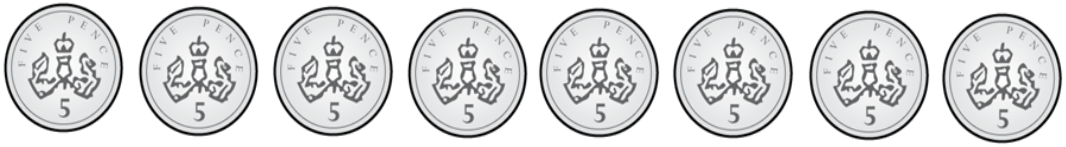

How much money is there altogether?

2) Multiply 24 by 2

3) What is 4 × 12?

4) How many points do Class 3 have?

Class	Tally	Total points
Class 3	𝍸 𝍸 𝍸 II	

White Rose Maths

Flashback 4

Year 3 | Week 5 | Day 2

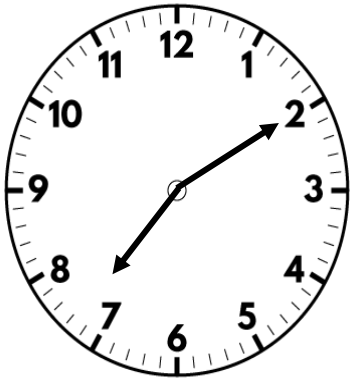

1) How many bikes were seen in the morning?

Time	Bikes seen
Morning	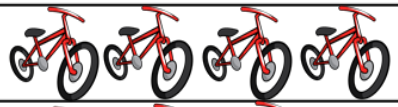
Afternoon	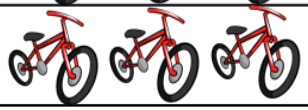

Key

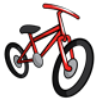 = 5 bikes

2)

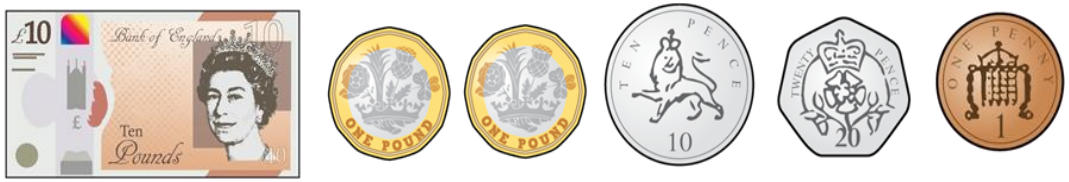

How much money is there altogether?

3) Calculate 24 × 3

4) What is 345 + 100?

White Rose Maths