Flashback 4

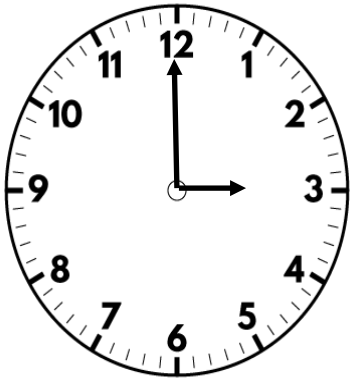

1) What is 3×8?

2) Calculate 8×6

3) Multiply four by twelve

4) Write down a 3-digit number with 2 in the tens column.

White Rose Maths

Flashback 4

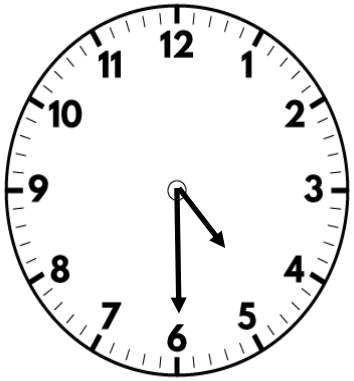

1) Compare using <, > or =

3×8 ◯ 3×4

2) What is $88 \div 8$?

3) Divide 28 by 4

4) What is 10 more than 475?

White Rose Maths

Flashback 4

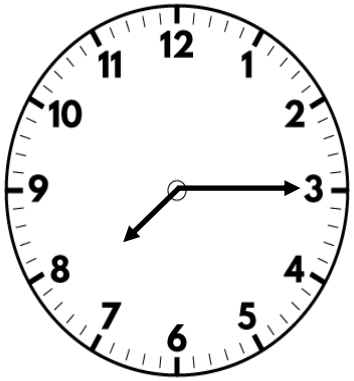

1) If $2 \times 8 = 16$, what is 2×80?

2) Calculate 8×4

3) If one car has 4 wheels, how many wheels do nine cars have?

4) Work out $135 + 142$

White Rose Maths

Flashback 4

1)

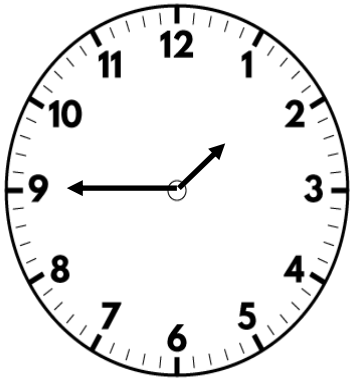

If $3 \times 4 = 12$, what is 30×4?

2) What is $48 \div 8$?

3) Multiply six by four

4) Find the sum of 179 and 241

White Rose Maths

Flashback 4

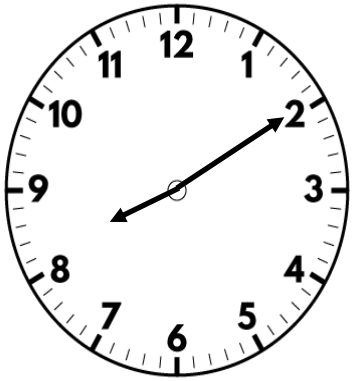

1) Multiply 22 by 4

2) Work out 11 × 8

3) Divide thirty-two by four

4) Toby saves £120

He spends £47 on a game.

How much money does he have left?

White Rose Maths