Pounds and pence

1 Match the amounts that are equal.

16p	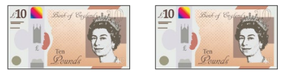
twenty-five pence	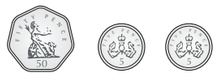
£25	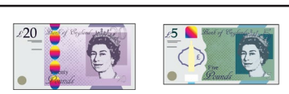
sixty pence	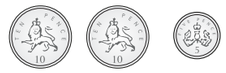
twenty pounds	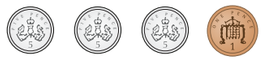

2 How much money does each person have?

a) 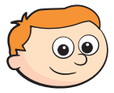 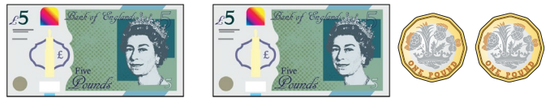 £ ☐

b) 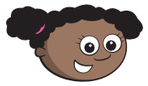 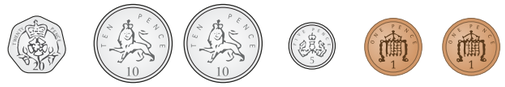 ☐ p

c) 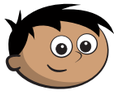 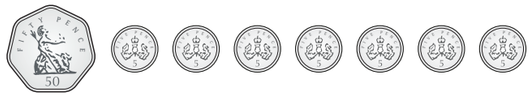 ☐ p

3

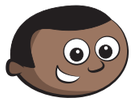

I can make the same amount of money in many ways.

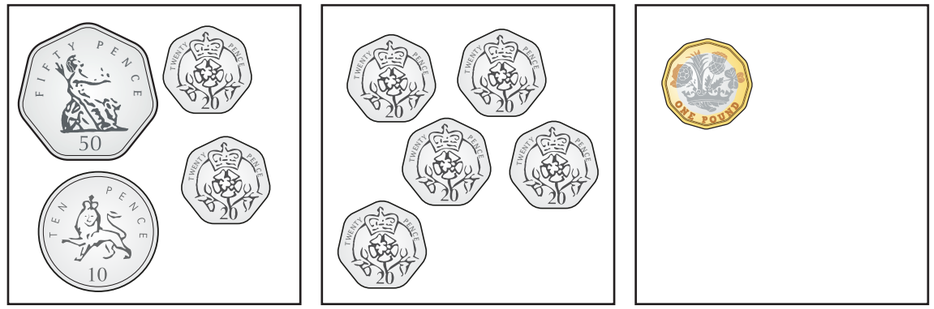

What amount has Mo made? £ ☐

Make this amount another way.

Draw your coins.

Compare answers with a partner. Is there another way?

© White Rose Maths 2019

4 Dora earns £10 for walking the dog.

Tick the money Dora is given.

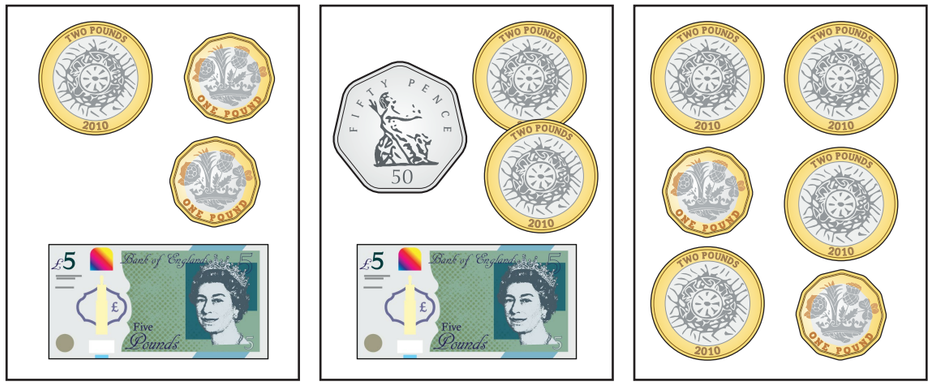

☐ ☐ ☐

5 Count the money.

a)

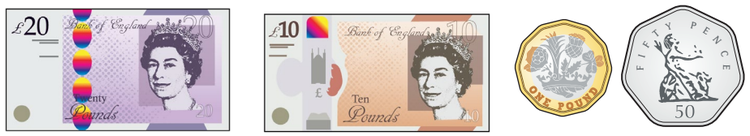

£ ☐ and ☐ p

b)

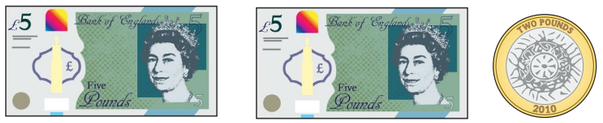

£ ☐ and ☐ p

c)

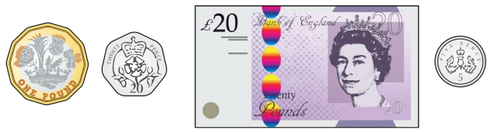

£ ☐ and ☐ p

d)

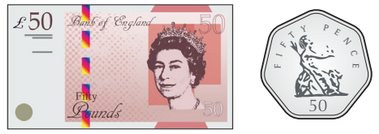

£ ☐ and ☐ p

e)

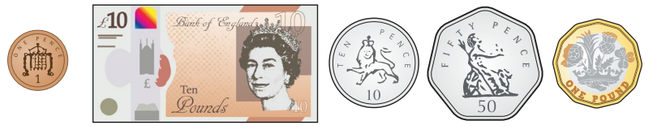

£ ☐ and ☐ p

6 Jack has 4 silver coins and Rosie has 5 silver coins.

Show that Jack can have more money than Rosie.

Compare answers with a partner.

© White Rose Maths 2019