Make equal groups

1 Complete the sentences.

a)

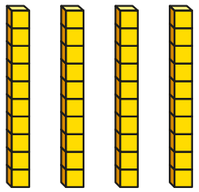

There are ☐ equal groups of 10

There are ☐ tens.

b)

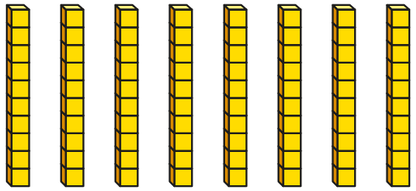

There are ☐ equal groups of 10

There are ☐ tens.

c)

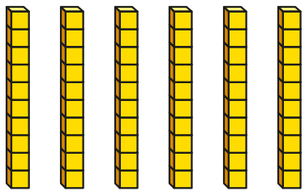

There are ☐ tens.

2 The ten frames show equal groups.

a)

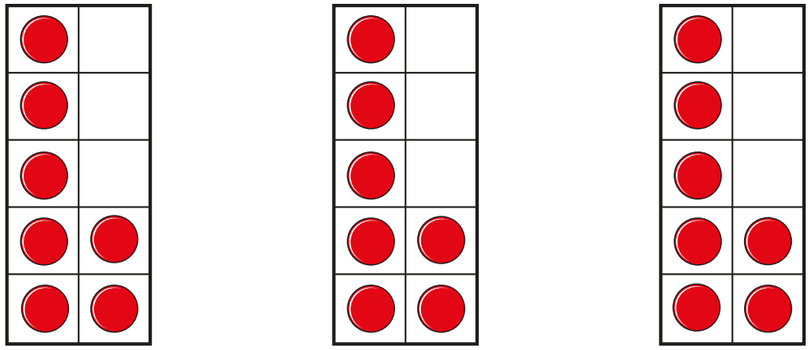

There are ☐ equal groups with ☐ in each group.

b)

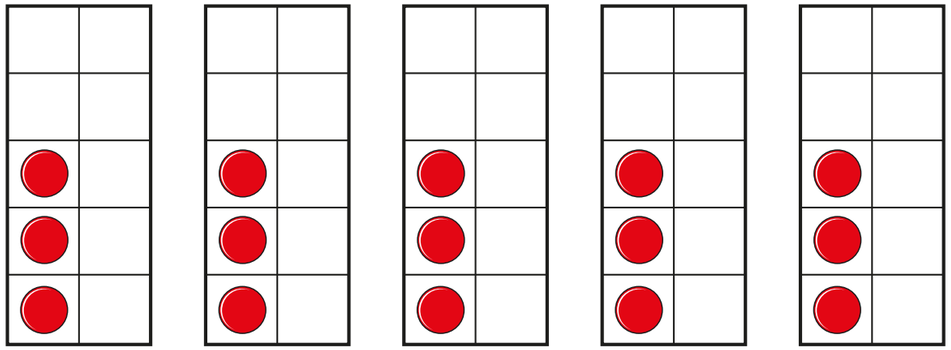

There are ☐ equal groups with ☐ in each group.

© White Rose Maths 2019

3

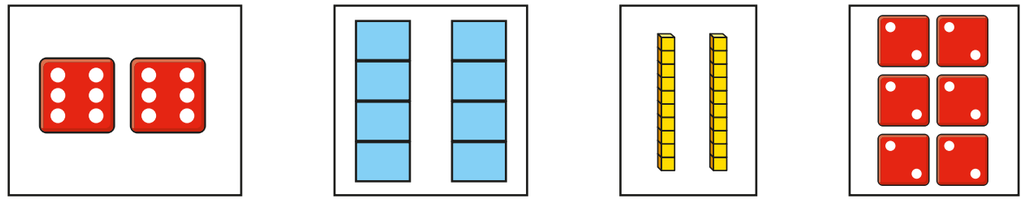

Match the equal groups.

two 10s	2 sixes	6 twos	two 4s

4

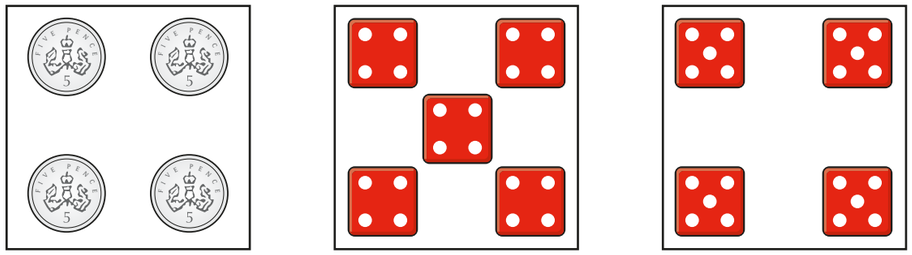

Which pictures represent 4 equal groups with 5 in each group?

Tick your answers.

5

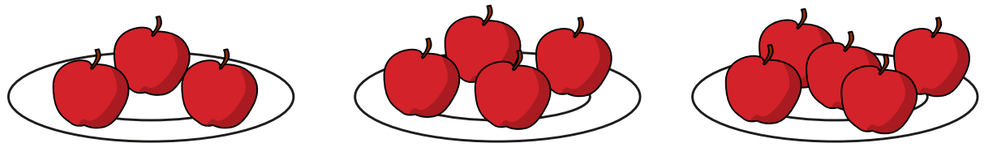

How can Eva make the groups equal?

6 Draw triangles to match each sentence.

a) There are 3 equal groups with 2 in each group.

b) There are 2 equal groups with 3 in each group.

What do you notice about your drawings?

© White Rose Maths 2019