LI: To tell the time – o'clock / hours

Write the correct time underneath each clock. The first one has been done for you.

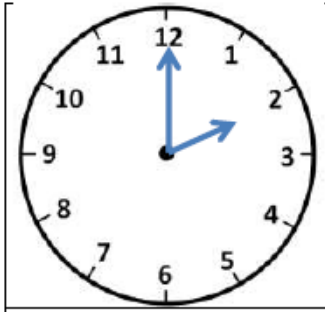	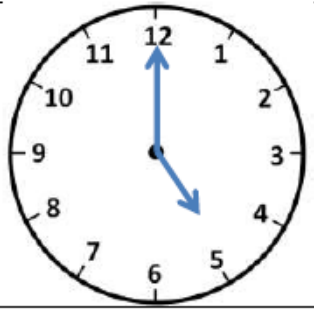	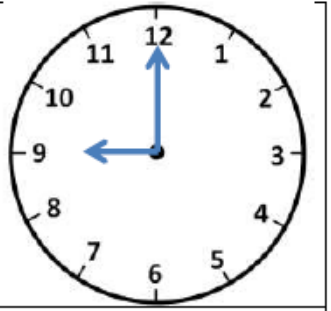
2 o'clock	_____ o'clock	_____ o'clock
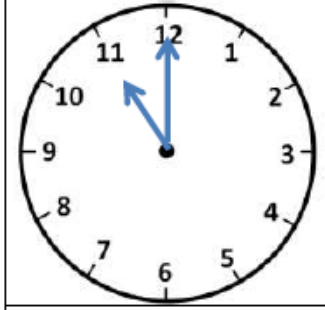	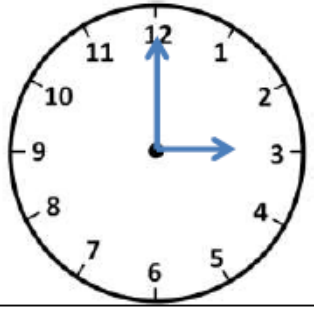	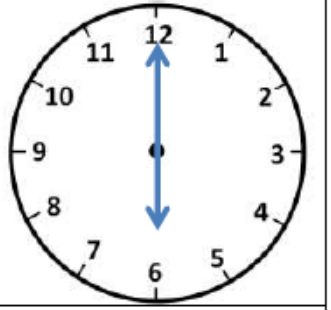
_____ o'clock	_____ o'clock	_____ o'clock

When the time is an o'clock, which number does the big hand point to?

Draw in the hands to show the correct time. The first one has been done for you.

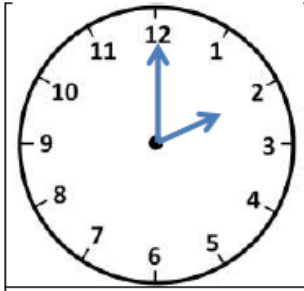	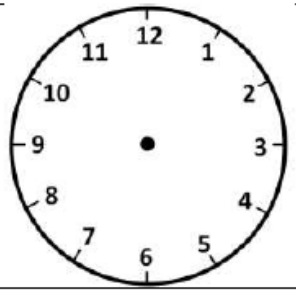	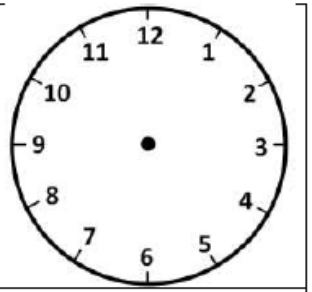
2 o'clock	9 o'clock	5 o'clock
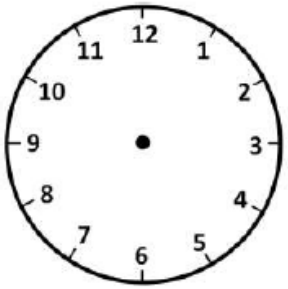	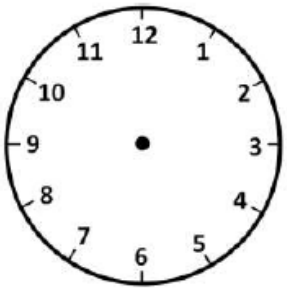	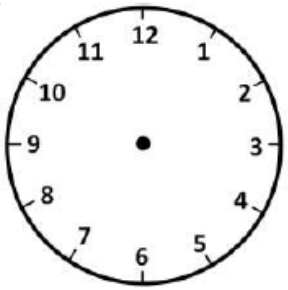
10 o'clock	2 o'clock	7 o'clock

How many minutes are there in an hour?