LI: To tell the time – o'clock and half past

Write the correct time underneath each clock. The first one has been done for you.

| | | |
|---|---|---|
| 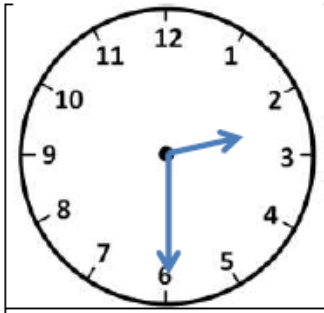 | 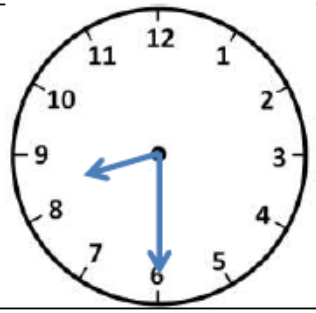 | 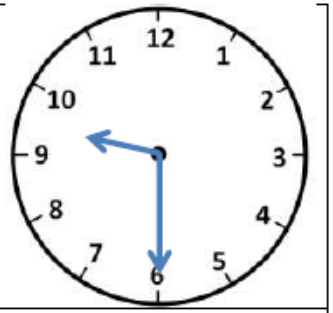 |
| Half past 2 | | |
| 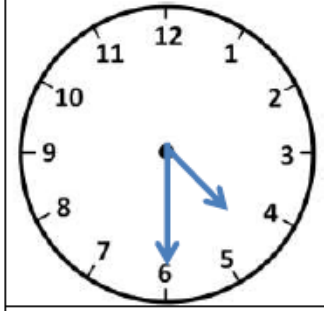 | 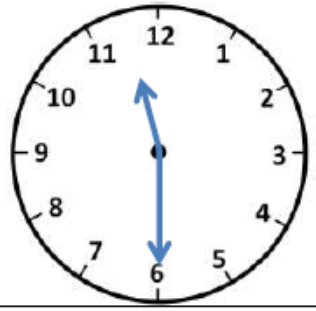 | 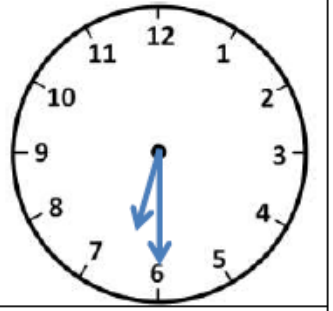 |
| | | |

When the time is half past the hour, which number does the big hand point to?

Write the correct time underneath each clock. The first one has been done for you.

| | | |
|---|---|---|
| 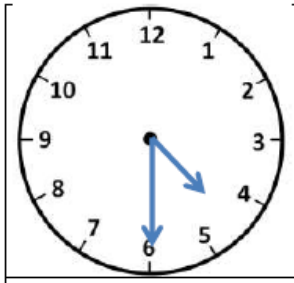 | 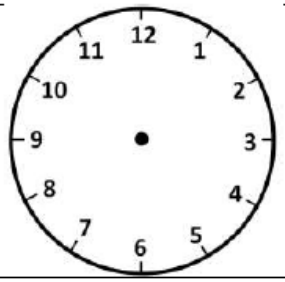 | 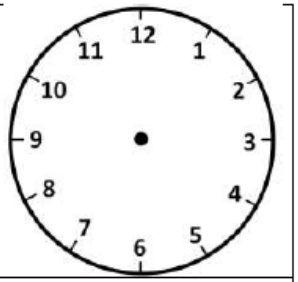 |
| Half past 4 | Half past 2 | Half past 8 |
| 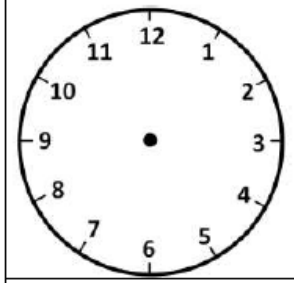 | 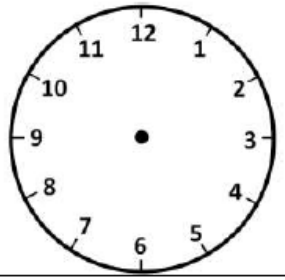 | 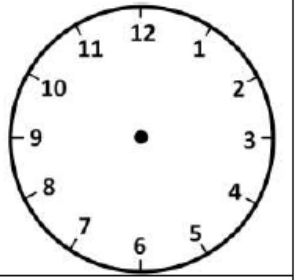 |
| Half past 6 | Half past 12 | Half past 10 |

How many minutes are there in half an hour?