



Zoo Animals Counting


Count and colour in the animals. Trace the number that shows the correct number of animals.




Three hippos are shown in a row. To their right are three large numbers: 2, 3, and 4. Each number has a small black dot at the starting point of the stroke and an arrow indicating the direction of the stroke.




A single panda is shown sitting and eating bamboo. To its right are three large numbers: 1, 4, and 5. Each number has a small black dot at the starting point of the stroke and an arrow indicating the direction of the stroke.



Five tigers are shown in a group. To their right are three large numbers: 3, 5, and 2. Each number has a small black dot at the starting point of the stroke and an arrow indicating the direction of the stroke.




Two elephants are shown standing side-by-side. To their right are three large numbers: 4, 2, and 1. Each number has a small black dot at the starting point of the stroke and an arrow indicating the direction of the stroke.



Four lions are shown in a group. To their right are three large numbers: 5, 4, and 3. Each number has a small black dot at the starting point of the stroke and an arrow indicating the direction of the stroke.

Zoo Animals Counting Answers


Count and colour in the animals. Trace the number that shows the correct number of animals.




Three hippos are shown in a row. To their right are three numbers: 2, 3, and 4. Each number has a starting dot and an arrow indicating the direction of the stroke.




A single panda is shown sitting and eating bamboo. To its right are three numbers: 1, 4, and 5. Each number has a starting dot and an arrow indicating the direction of the stroke.



Five tigers are shown in a group. To their right are three numbers: 3, 5, and 2. Each number has a starting dot and an arrow indicating the direction of the stroke.




















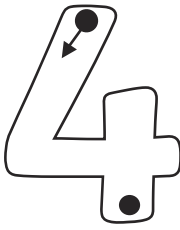


Two elephants are shown in a row. To their right are three numbers: 4, 2, and 1. Each number has a starting dot and an arrow indicating the direction of the stroke.



Four lions are shown in a group. To their right are three numbers: 5, 4, and 3. Each number has a starting dot and an arrow indicating the direction of the stroke.


Zoo Animals Counting

Count and colour in the animals. Trace the number that shows the correct number of animals.




Zoo Animals Counting Answers


Count and colour in the animals. Trace the number that shows the correct number of animals.




8 4 6




3 7 6



3 5 9







10 2 8



9 10 7


Zoo Animals Counting

Count and colour in the animals. Write the number to show the number of animals.




Zoo Animals Counting Answers

Count and colour in the animals. Write the number to show the number of animals.



Seven hippos are arranged in two rows: four in the top row and three in the bottom row.




7




Five pandas are sitting and eating bamboo, arranged in a single row.




5




Eight tigers are walking, arranged in two rows of four.




8




Ten elephants are standing, arranged in two rows of five.



10



Nine lions are walking, arranged in two rows: five in the top row and four in the bottom row.



9