# Tell the Time: Writing the Time

Write the time shown on each clock.

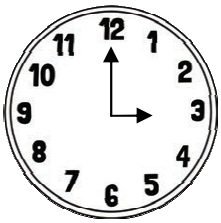

_____

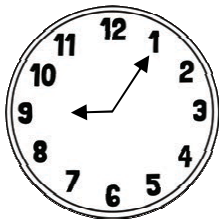

_____

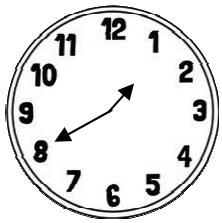

_____

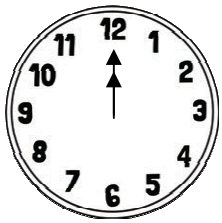

_____

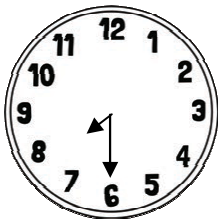

_____

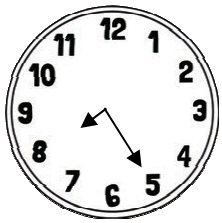

_____

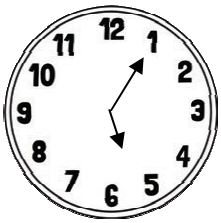

_____

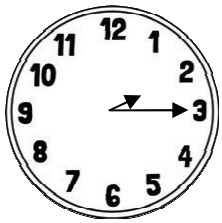

_____

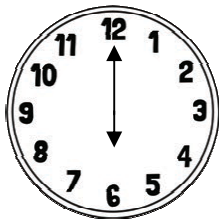

_____

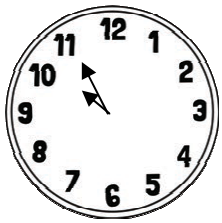

_____

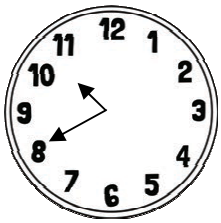

_____

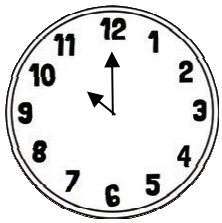

_____

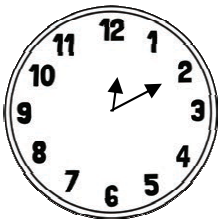

_____

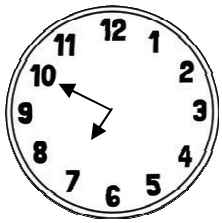

_____

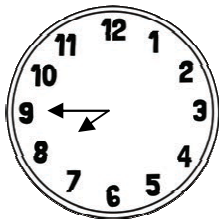

_____

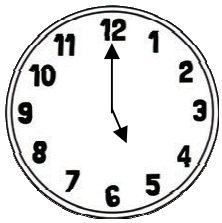

_____

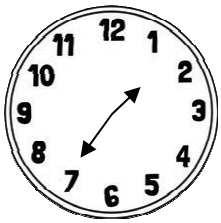

_____

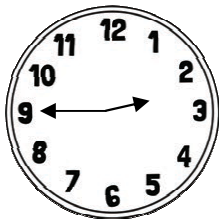

_____

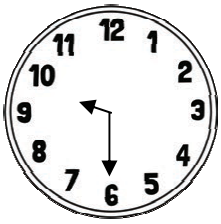

_____

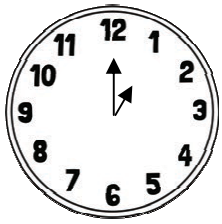

_____

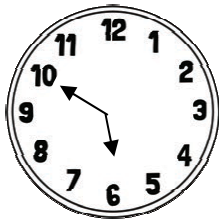

_____

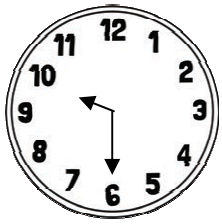

_____

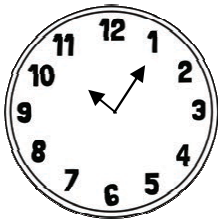

_____

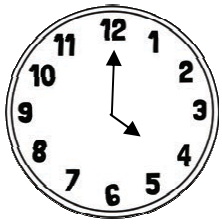

_____



visit twinkl.com

# Tell the Time: Drawing the Time

Draw the time on each clock.

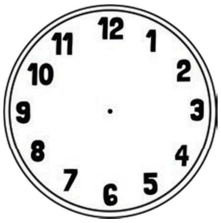
9 o'clock

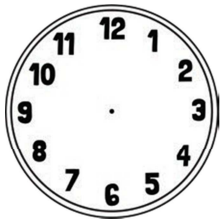
half past 3

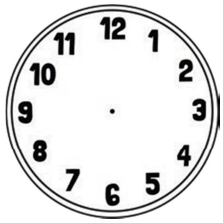
10 to 5

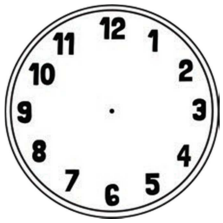
25 past 4

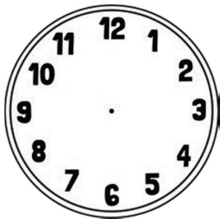
quarter past 2

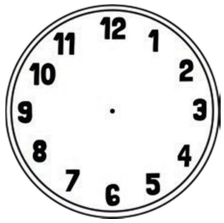
half past 12

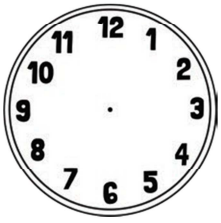
20 to 11

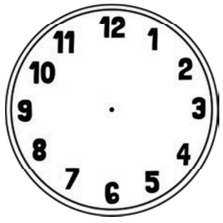
3 o'clock

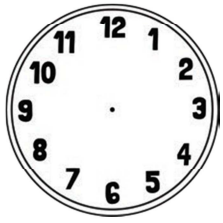
half past 9

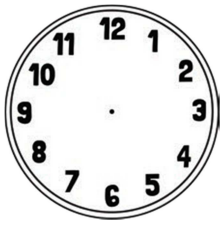
25 to 5

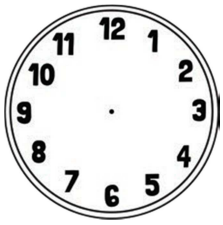
quarter to 1

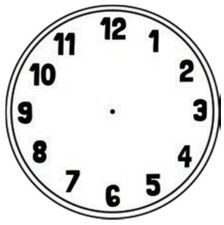
10 to 7

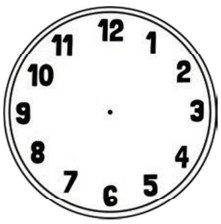
quarter to 8

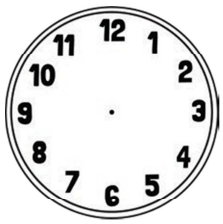
10 o'clock

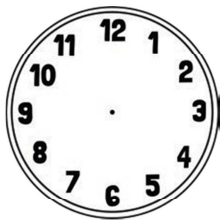
half past 6

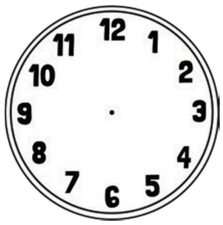
25 to 1

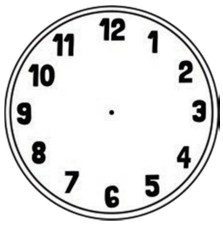
half past 7

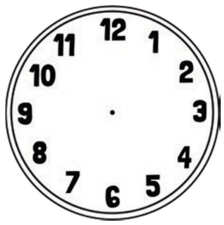
quarter past 8

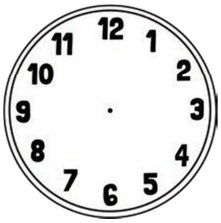
20 to 10

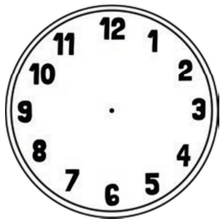
20 past 12

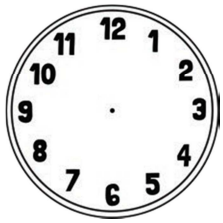
25 past 11

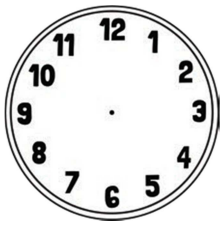
10 to 4

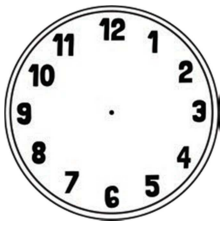
half past 6

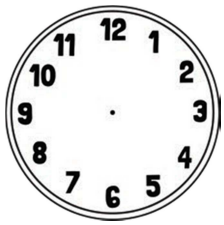
2 o'clock



visit twinkl.com