Fractions of Money

Can you find the fractions of these different amounts?

Amount	$\frac{1}{2}$	$\frac{1}{4}$
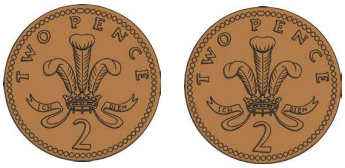		
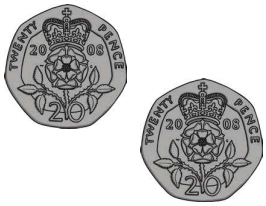		
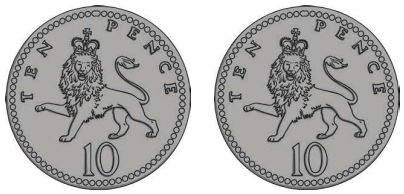		
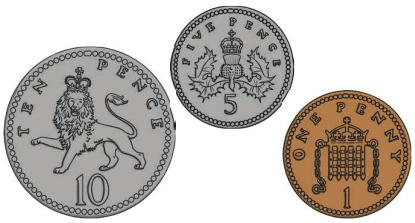		
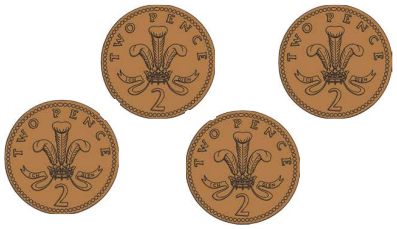		
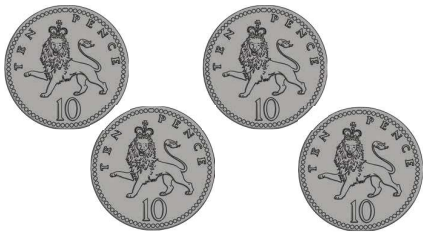		

Fractions of Money

Can you find the fractions of these different amounts?

Amount	$\frac{1}{2}$	$\frac{1}{4}$
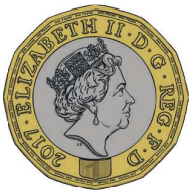		
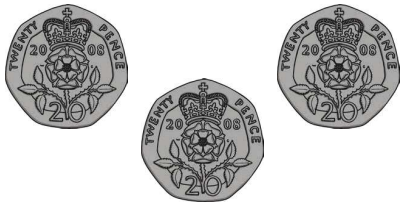		
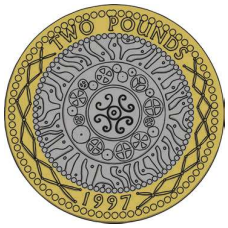		
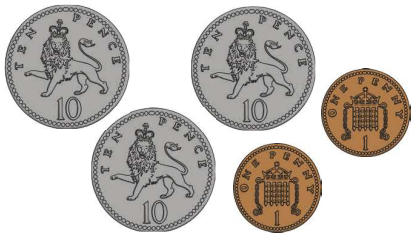		
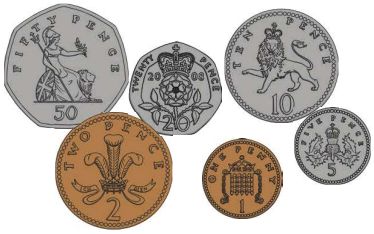		
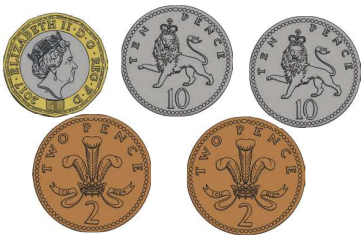		

Fractions of Money

Can you find the fractions of these different amounts?

Amount	$\frac{1}{2}$	$\frac{1}{4}$	$\frac{3}{4}$
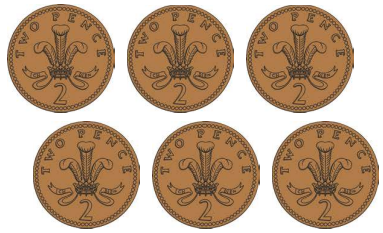			
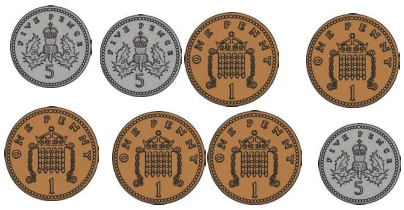			
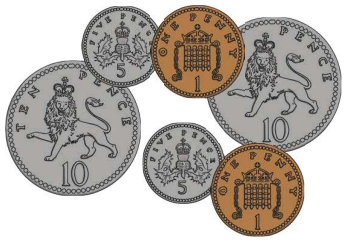			
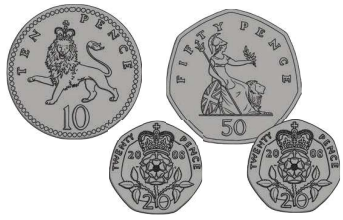			
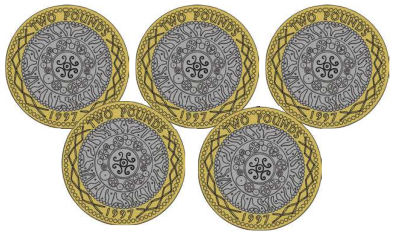			
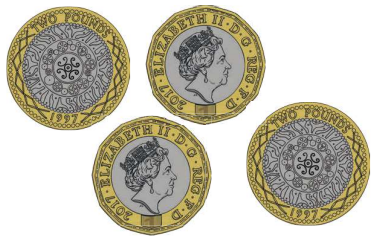			