Fractions of Money: Answers

Can you find the fractions of these different amounts?

Amount	$\frac{1}{2}$	$\frac{1}{4}$
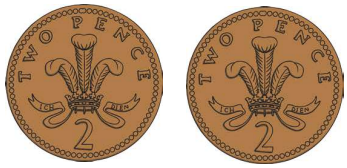	**2p**	**1p**
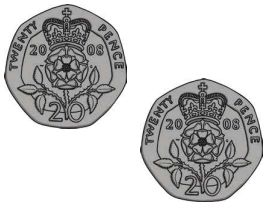	**20p**	**10p**
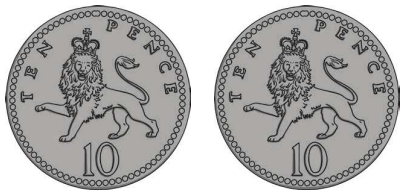	**10p**	**5p**
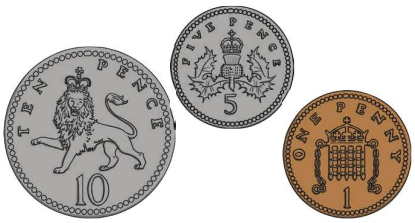	**8p**	**4p**
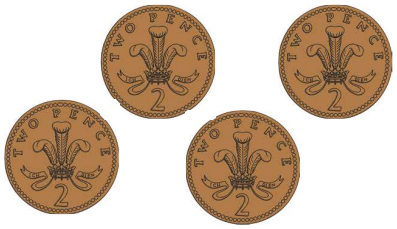	**4p**	**2p**
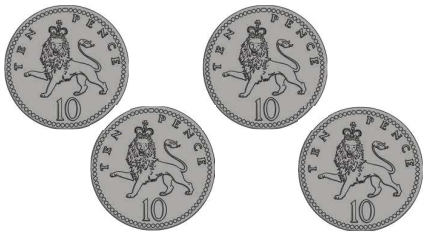	**20p**	**10p**

Fractions of Money: Answers

Can you find the fractions of these different amounts?

Amount	$\frac{1}{2}$	$\frac{1}{4}$
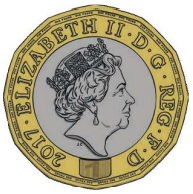	**50p**	**25p**
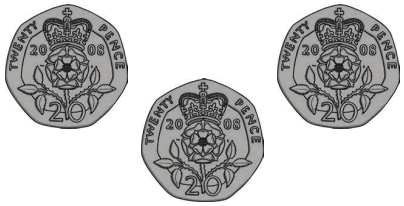	**30p**	**15p**
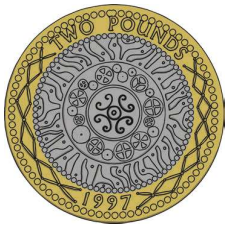	**£1**	**50p**
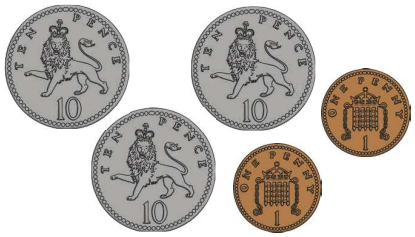	**16p**	**8p**
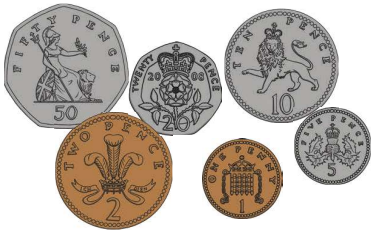	**44p**	**22p**
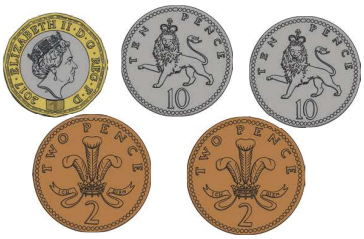	**62p**	**31p**

Fractions of Money: Answers

Can you find the fractions of these different amounts?

Amount	$\frac{1}{2}$	$\frac{1}{4}$	$\frac{3}{4}$
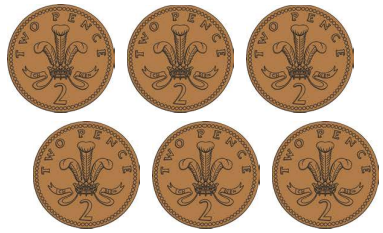	**6p**	**3p**	**9p**
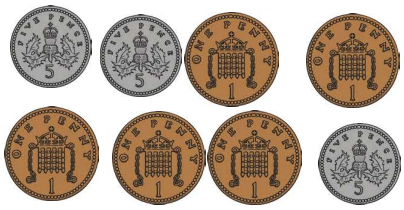	**10p**	**5p**	**15p**
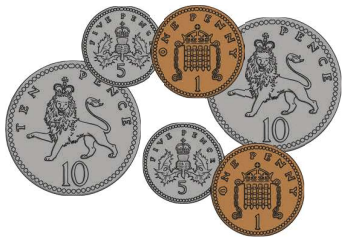	**16p**	**8p**	**24p**
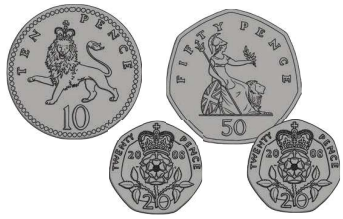	**50p**	**25p**	**75p**
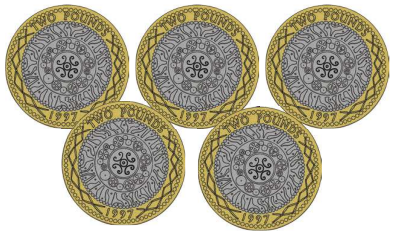	**£5**	**£2.50**	**£7.50**
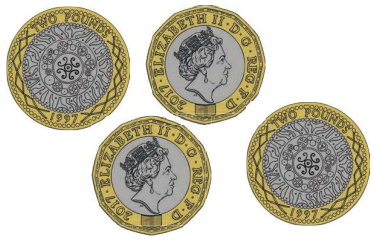	**£3**	**£1.50**	**£4.50**