Name .....

# Fewest coins

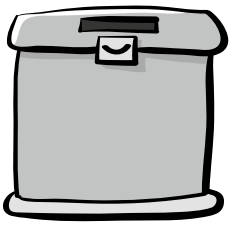

Write the values of coins needed to make each amount. Use as few coins as you can.

1. 13p 10p, 2p, 1p
2. 16p .....
3. 35p .....
4. 42p .....
5. 19p .....
6. 27p .....
7. 53p .....
8. 67p .....
9. 78p .....
10. 81p .....
11. 38p .....
12. 49p .....

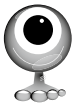

I can find the fewest coins needed to pay

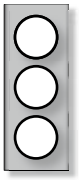



Heinemann Active Maths First Level Beyond Number PPM © Pearson Education Limited 2011