Name .....

Money problems

Choose the fewest coins you need to make each amount.
Write how many of each coin you need and how many coins in total.
Use real coins to help you.

	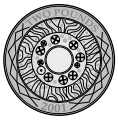	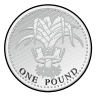	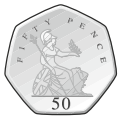	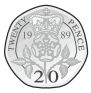	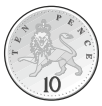	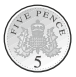	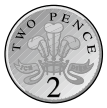	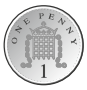	Total coins
68p			1		1	1	1	1	5
95p									
£1·21									
£2·40									
£1·64									
85p									
£1·07									
£3·60									
£3·17									

Heinemann Active Maths First Level Beyond Number PPM © Pearson Education Limited 2011

I can say the fewest coins needed to make amounts