Coin Caterpillar

I can identify and say the value of notes and coins.

Cut the coins out and put them in order of value to complete the caterpillar. Write how much each coin is worth.

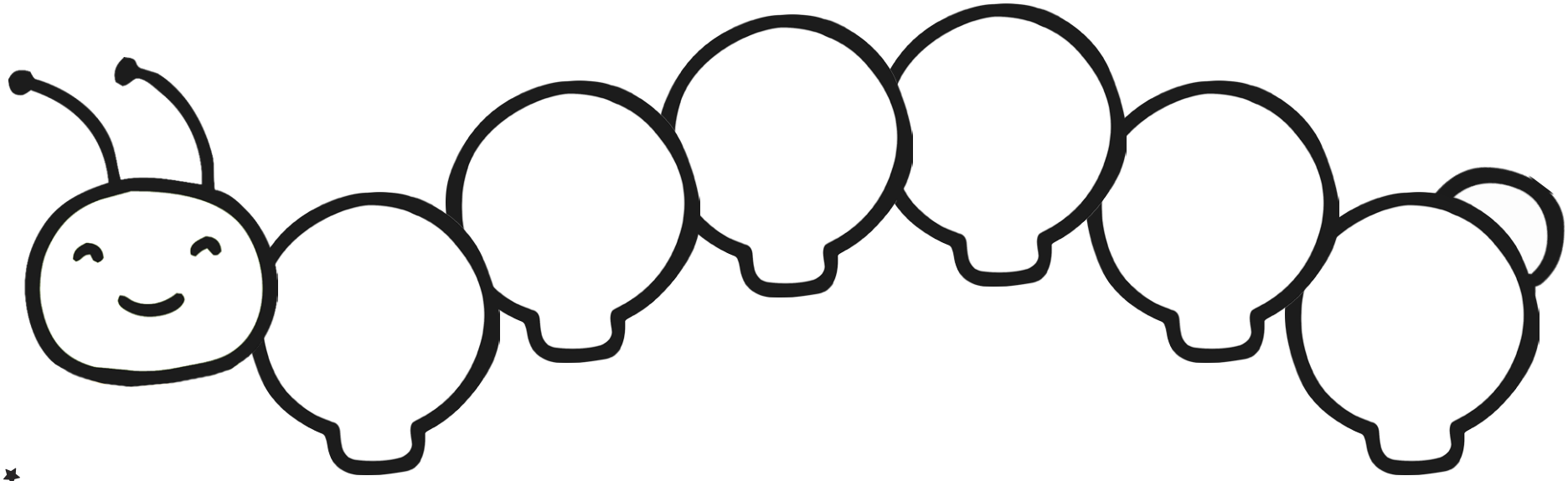

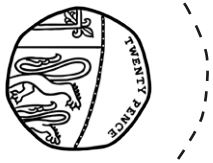

___p

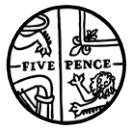

___p

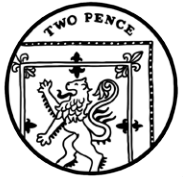

___p

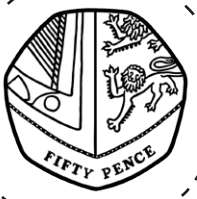

___p

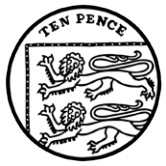

___p

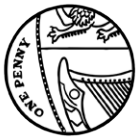

___p

Coin Caterpillar **Answers**

I can identify and say the value of notes and coins.

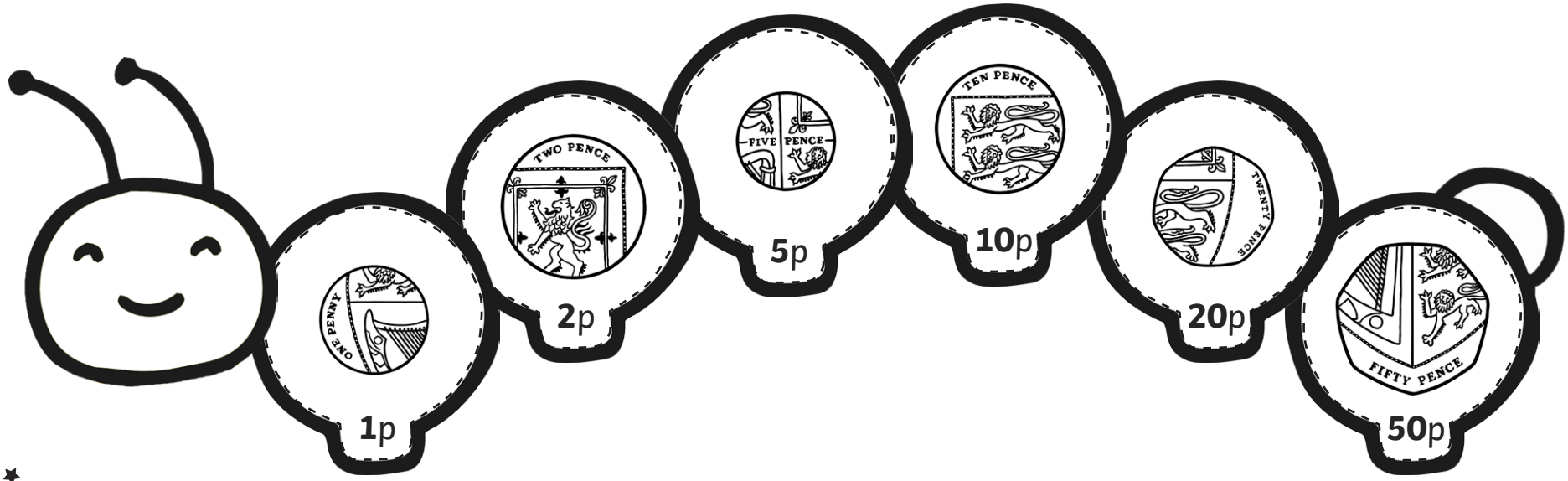

Cut the coins out and put them in order of value to complete the caterpillar. Write how much each coin is worth.

Coin Caterpillar

I can identify and say the value of notes and coins.

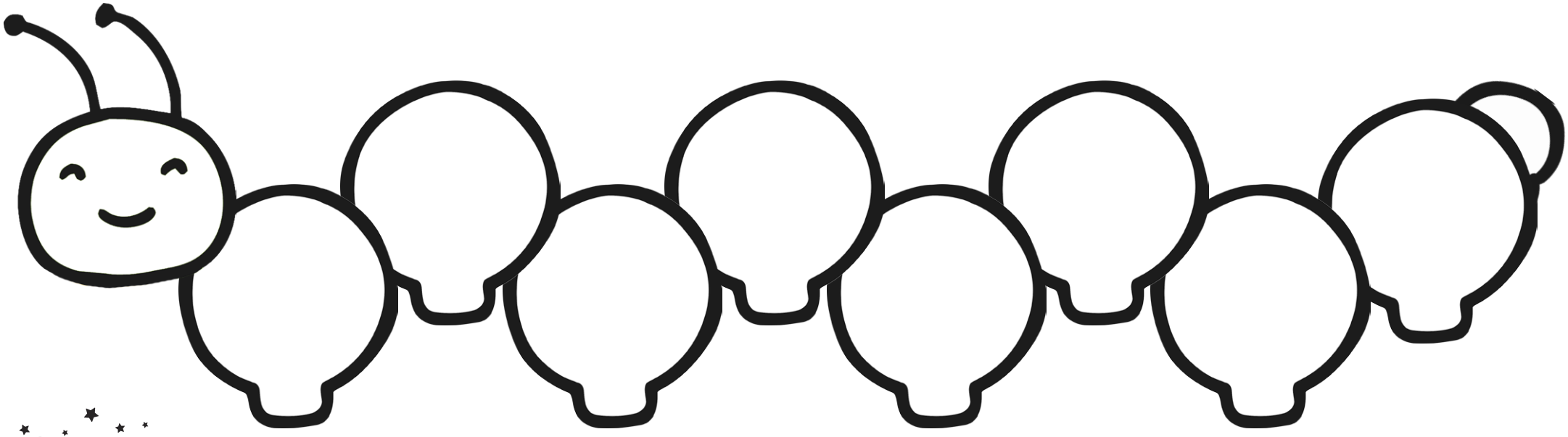

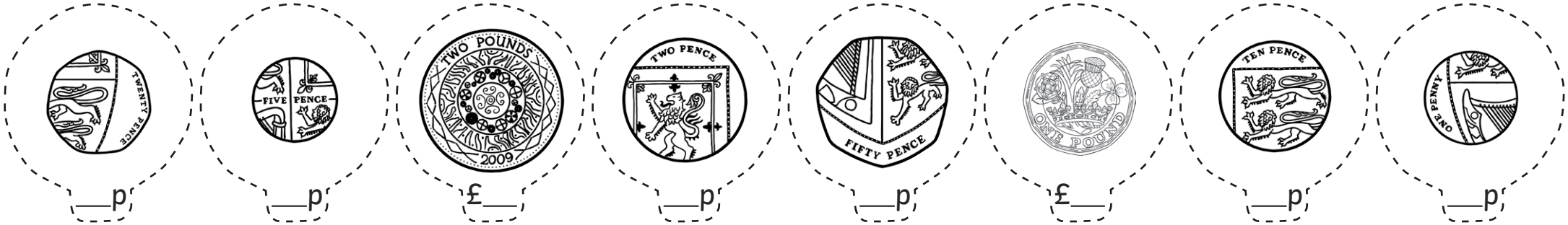

Cut the coins out and put them in order of value to complete the caterpillar. Write how much each coin is worth.

___p ___p £___ ___p ___p £___ ___p ___p

Coin Caterpillar **Answers**

I can identify and say the value of notes and coins.

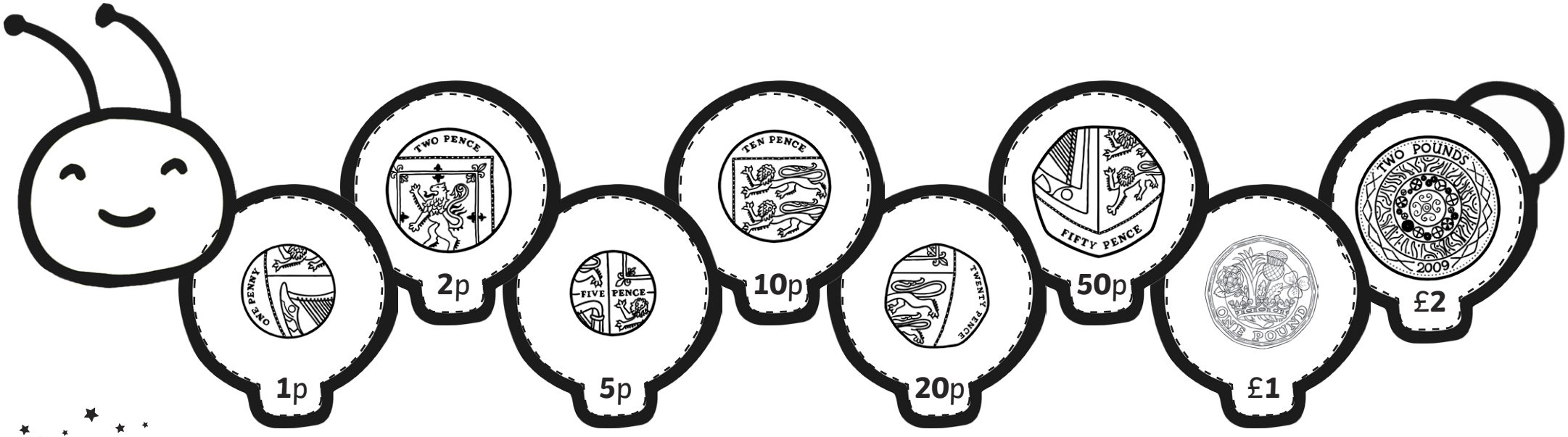

Cut the coins out and put them in order of value to complete the caterpillar. Write how much each coin is worth.

Coin Caterpillar

I can identify and say the value of notes and coins.

Cut the coins out and put them in order of value to complete the caterpillar. Write how much each coin is worth. Now cut out the notes and stick them in order inside the leaves. Write how much each note is worth.

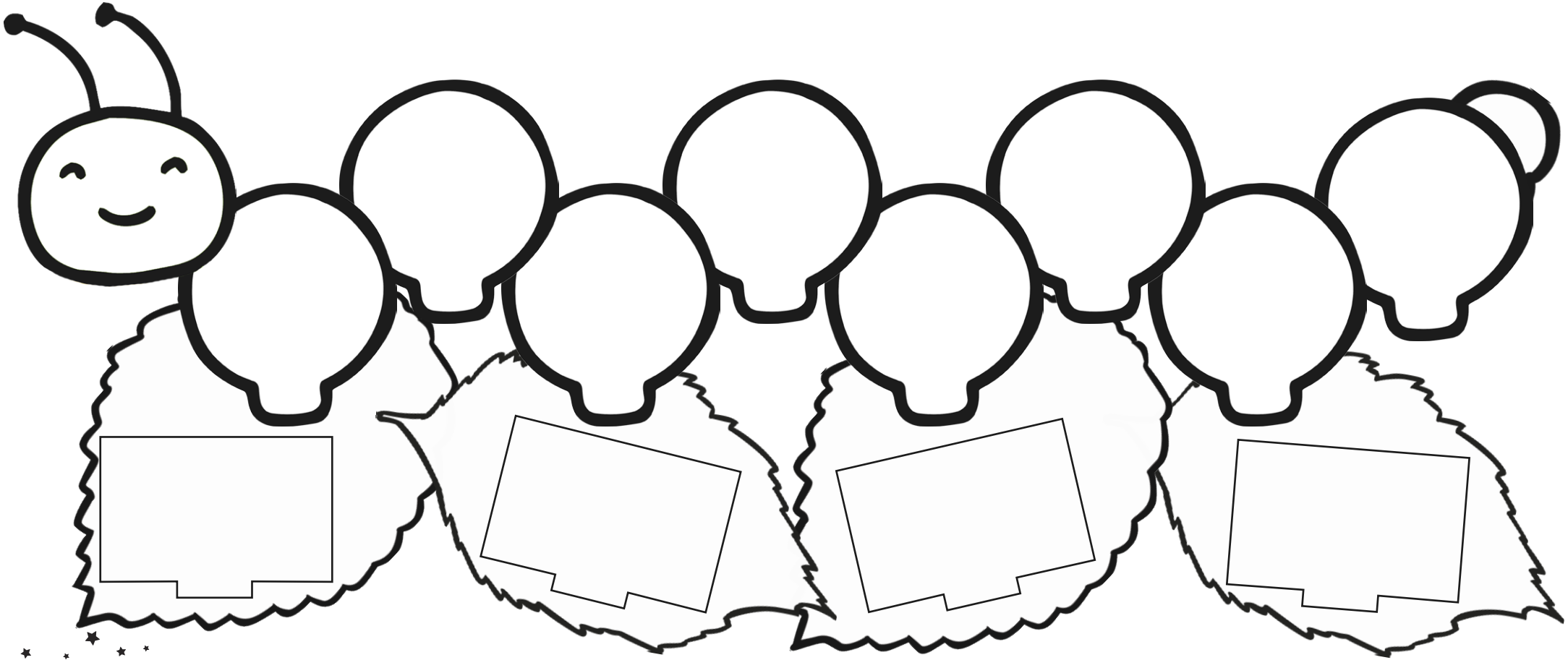

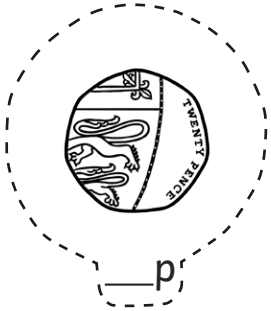

___p

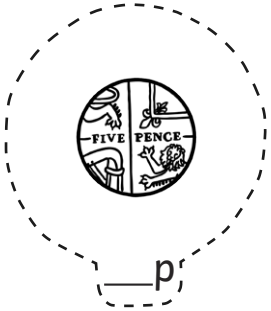

___p

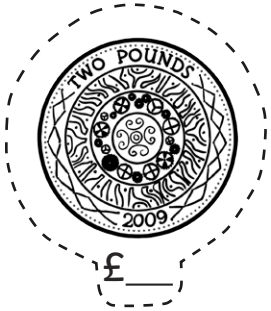

£___

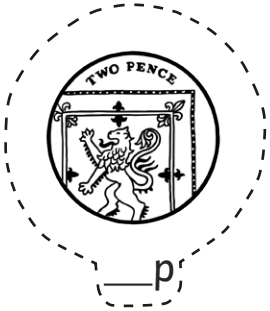

___p

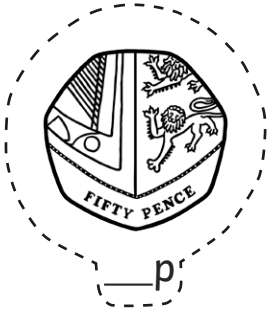

___p

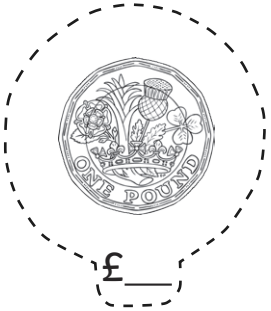

£___

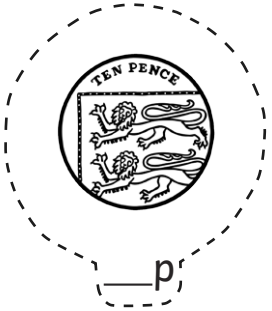

___p

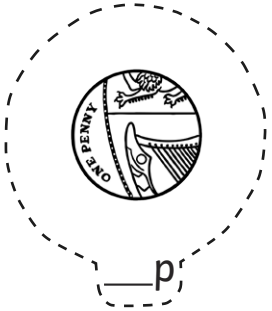

___p

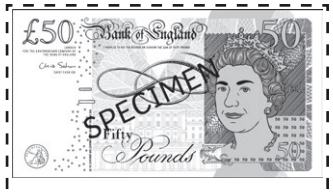

£___

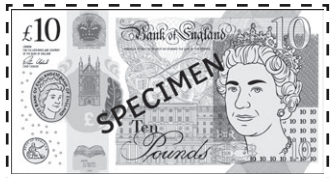

£___

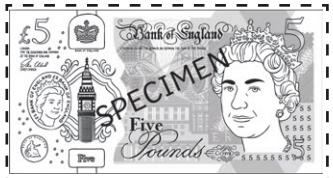

£___

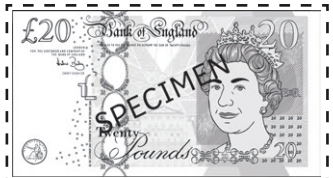

£___

twinkl.com

Coin Caterpillar **Answers**

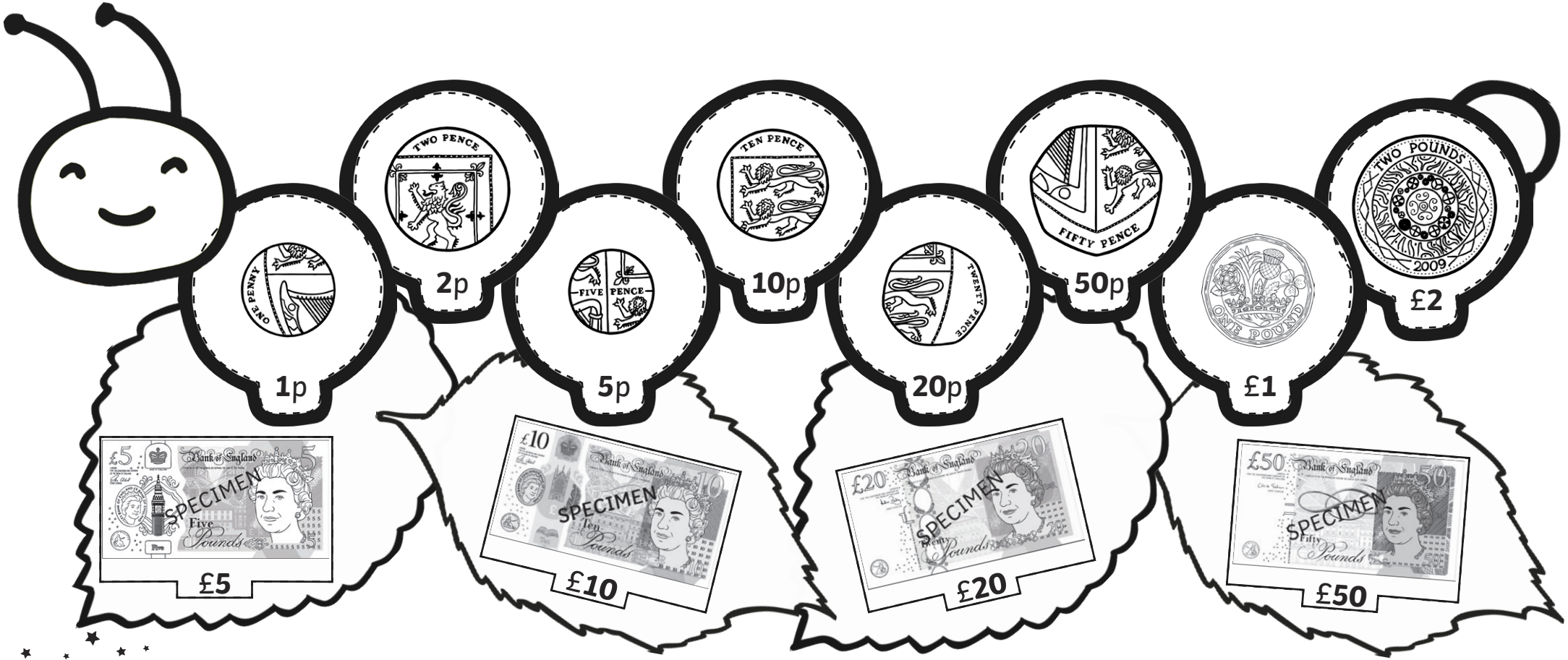

I can identify and say the value of notes and coins.

Cut the coins out and put them in order of value to complete the caterpillar. Write how much each coin is worth. Now cut out the notes and stick them in order inside the leaves. Write how much each note is worth.