'Big Maths, Beat That'

CLIC Level Tests

Weekly Key Assessments For Up-levelling

Actual 'Tests'

Week Five

Name: _____

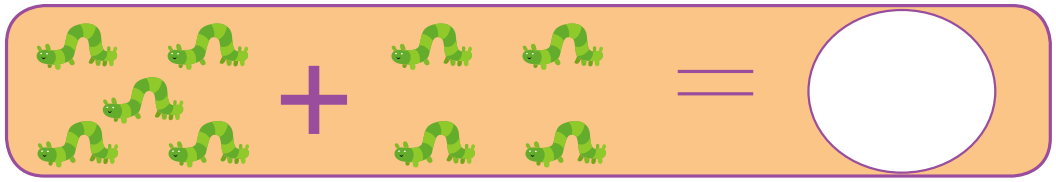

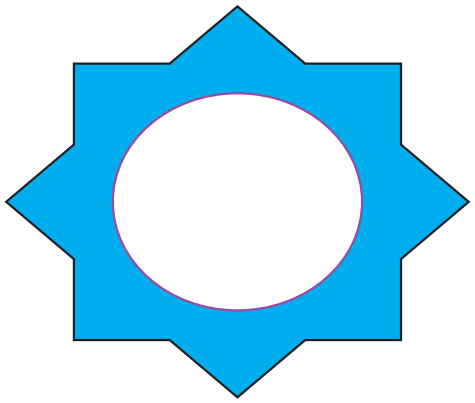

BIG MATHS BEAT THAT!

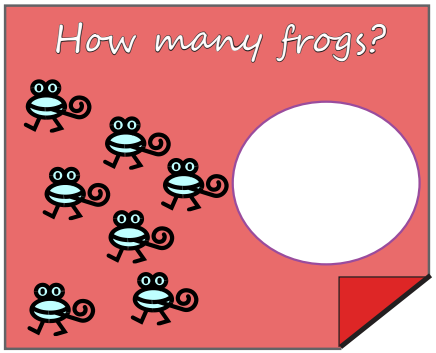

Write these numbers in order

2	9	1

1 more than 7 is?

Double 1 is

4 + ☐ = 10

7 take away 4 is...

6 + 3 =

Half of 14 is...

L1 5

Name: _____

BIG MATHS BEAT THAT!

84

Write out the fact family for: 8 + 9 = 17

40 + 40 =

Draw a ring around the **odd** numbers

97 45 68 5

4 x 4 =

Double 10 is

74 + ☐ = 80

Half of 16 is...

66 + 8 =

42 - 7 =

L2
5

Name: _____

BIG MATHS BEAT THAT!

Write out the fact family for:

43 + 29 = 72

707

87 x 10 =

530 ÷ 10 =

55 ÷ 3 =

3.2

57 + ☐ = 100

90 x 20 =

47 x 6 =

392 + 456 =

777 - 388 =

L3
5

Name: _____

BIG MATHS BEAT THAT!

$\frac{1}{4}$ = ○ = ○

fraction decimal percentage

8.296

92 x 100 = ○

823 ÷ 10 = ○

Write three *factors* of 32... ○ ○ ○

71 x 17 = ○

265 + □ = 1000

250 ÷ 3 = ○

3.94 + 9.45 = ○

3.45 – 1.65 = ○

3.5 x 5 = ○

L4
5

Name: _____

BIG MATHS BEAT THAT!

$\frac{8}{10}$ = ◯ = ◯

fraction decimal percentage

23.7 ÷ 3 = ◯

8.12 x 1000 = ◯

40.1 ÷ 1000 = ◯

Write these numbers in order...

7.39 7.779 7.97 7.79

☐ ☐ ☐ ☐

572 ÷ 26 = ◯

787 x 35 = ◯

2.8 + ☐ = 10

9.81 x 9 = ◯

95.7 + 11.11 = ◯

7.8 - 4.87 = ◯

L5
5

Answers

Week Five

Answers

5

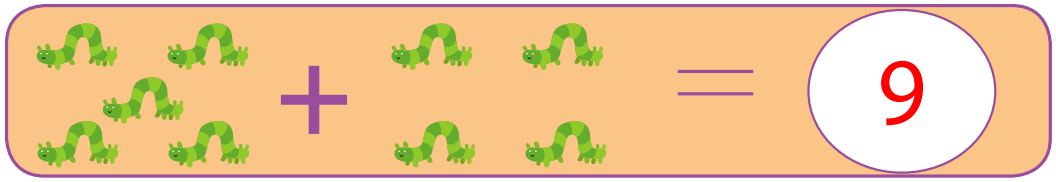

Name: _____

BIG MATHS BEAT THAT!

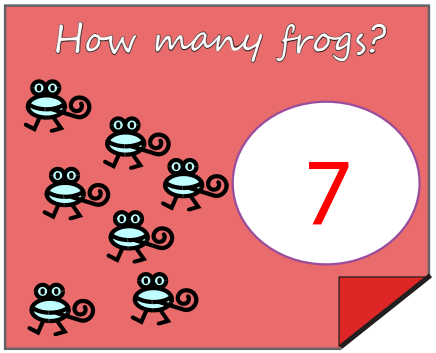

Write these numbers in order

2	9	1
1	2	9

1 more than 7 is?

8

Double 1 is 2

4 + 6 = 10

7 take away 4 is...

3

6 + 3 =

9

Half of 14 is...

7

L1
5

Answers

84

80 4

Write out the fact family for:

8 + 9 = 17

17 - 9 = 8

9 + 8 = 17

17 - 8 = 9

Name: _____

BIG MATHS BEAT THAT!

40 + 40 =

80

Draw a ring around the **odd** numbers

97 45 68 5

4 x 4 =

16

Double 10 is 20

74 + 6 = 80

66 + 8 =

74

42 - 7 =

35

Half of 16 is...

8

L2
5

Answers

707

700 | 0 | 7

Write out the fact family for:

43 + 29 = 72

72 - 43 = 29

29 + 43 = 72

72 - 29 = 43

Name: _____

BIG MATHS BEAT THAT!

87 x 10 = 870

530 ÷ 10 = 53

55 ÷ 3 = 18 r 1

3.2

3 | 0.2

57 + 43 = 100

90 x 20 = 1800

47 x 6 = 282

392 + 456 = 848

777 - 388 = 389

L3
5

Answers

8.296

8 | 0.2 | 0.09 | 0.006

$\frac{1}{4}$ = 0.25 = 25%

fraction | decimal | percentage

Name: _____

BIG MATHS BEAT THAT!

92 x 100 = 9200

823 ÷ 10 = 82.3

Write three *factors* of 32...

1,2,4 | 8,16 | 32

71 x 17 = 1207

265 + 735 = 1000

250 ÷ 3 = 83 r 1

3.94 + 9.45 = 13.39

3.45 – 1.65 = 1.8

3.5 x 5 = 17.5

L4
5

Answers

Name: _____

BIG MATHS BEAT THAT!

$\frac{8}{10}$ = 0.8 = 80%

fraction decimal percentage

8.12 x 1000 = 8120

40.1 ÷ 1000 = 0.0401

÷ 3 = 7.9

Write these numbers in order...

7.39, 7.779, 7.97, 7.79

7.97
7.79
7.779
7.39

787 x 35 = 27545

2.8 + 7.2 = 10

572 ÷ 26 = 22

9.81 x 9 = 88.29

95.7 + 11.11 = 106.81

7.8 - 4.87 = 2.93

L5
5