Activity sheet

Football scores level 1

This activity can be completed with a pen/pencil and paper if you are not able to print the activity sheet.

Introduction

We can use bar charts to present data in a clear way. Can you create some bar charts to show some scores from Premier League matches?

Instructions

- Use the tables from each match to draw a bar chart showing how many goals each team scored.
- Use the checklist to make sure you have remembered everything.

Checklist:

- ☐ I have drawn my bars with a ruler.
- ☐ I have labelled my axes.
- ☐ I have labelled the bars.
- ☐ I have written the scale on the vertical axis.
- ☐ I have given my chart a title.

1.

Tottenham Hotspur	5
Burnley	0

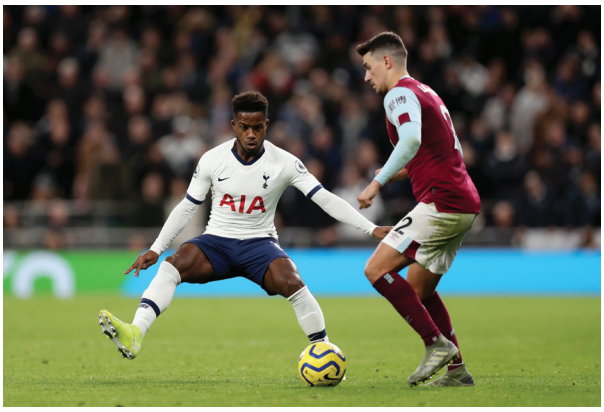

Title:_____

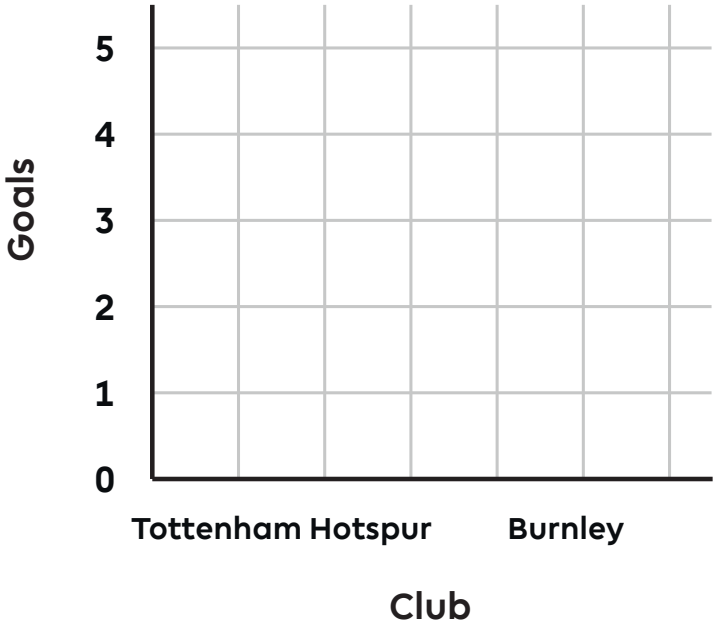

Activity sheet

Football scores level 1

2.

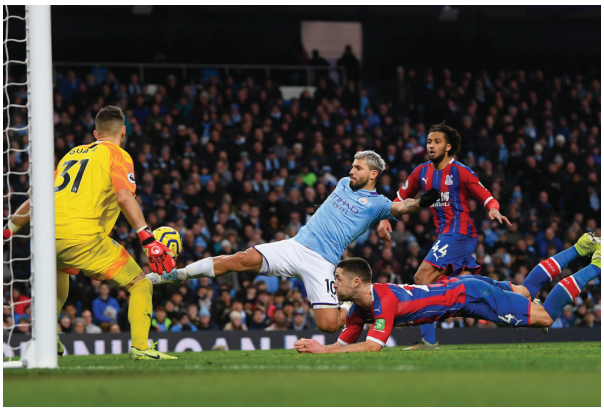

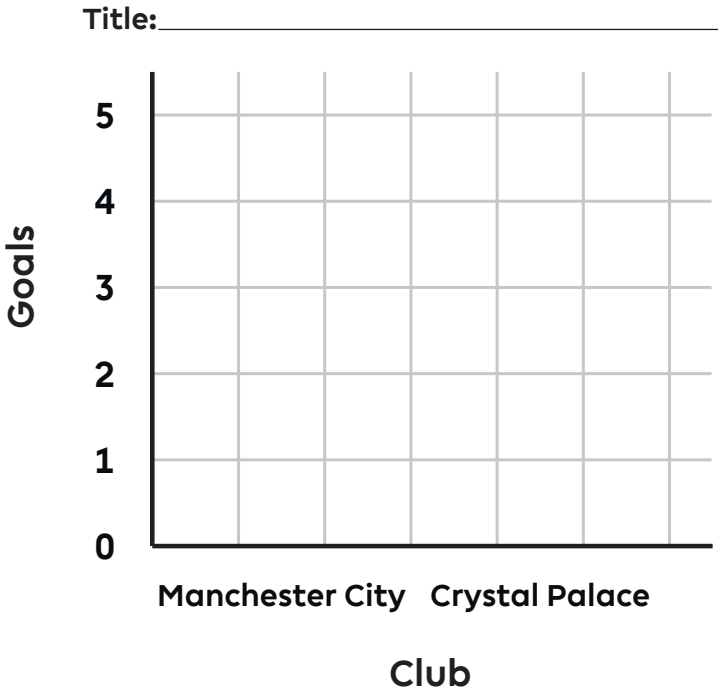

Manchester City	2
Crystal Palace	2

3.

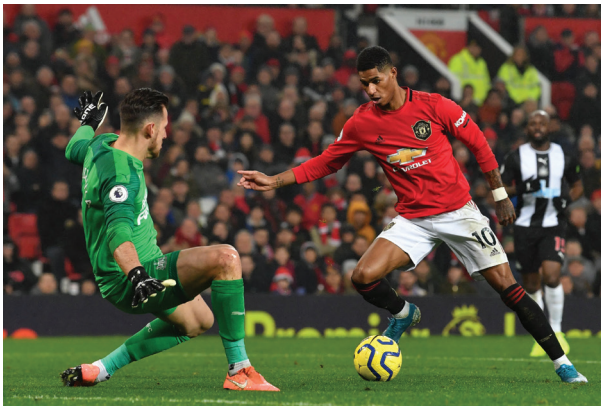

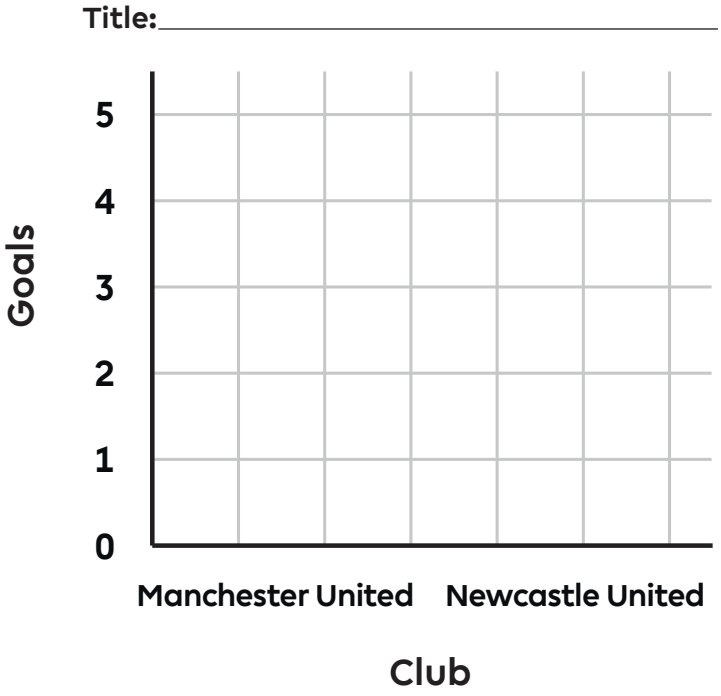

Manchester United	4
Newcastle United	1

Activity sheet
Football scores level 1

4.

Everton	3
Chelsea	1

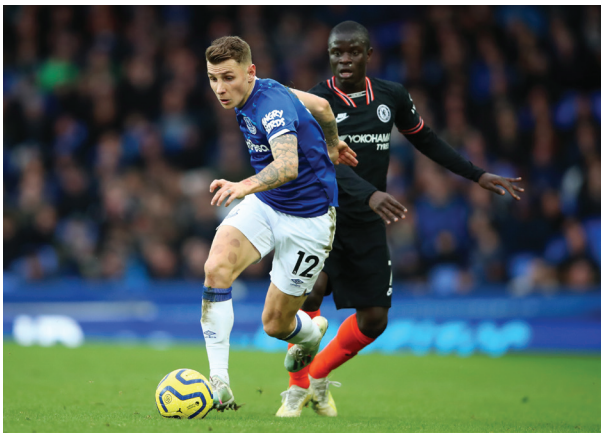

Title:_____

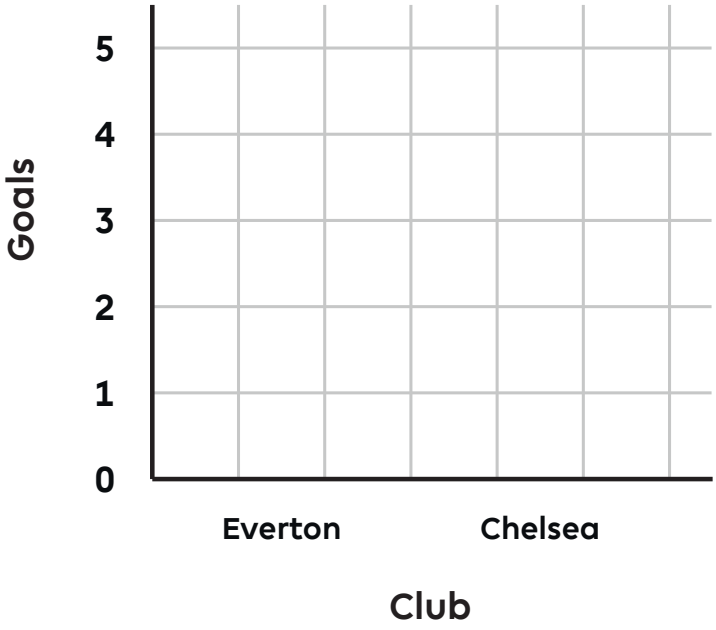

5. Which clubs won their matches? .....

.....

6. Which club scored the most goals? .....

7. Which match had the biggest difference in goals? .....

.....