Digital Time - Half Past

What is the time?

Write digits in the clocks to show the time. The first one has been done for you.

2 : 30

half past 2

:

half past 5

:

half past 10

:

half past 8

:

half past 12

:

half past 3

:

half past 9

:

half past 7

:

half past 1

:

half past 4

:

half past 11

:

half past 6

Digital Time - Half Past **Answer sheet**

What is the time?

Write digits in the clocks to show the time. The first one has been done for you.

2 : 30

half past 2

5 : 30

half past 5

10 : 30

half past 10

8 : 30

half past 8

12 : 30

half past 12

3 : 30

half past 3

9 : 30

half past 9

7 : 30

half past 7

1 : 30

half past 1

4 : 30

half past 4

11 : 30

half past 11

6 : 30

half past 6