Number Talks

Dot Patterns

How many different ways can you count the dots by looking at the patterns of them?
Write down your strategies and then compare them to Miss Daun's answers!

1)

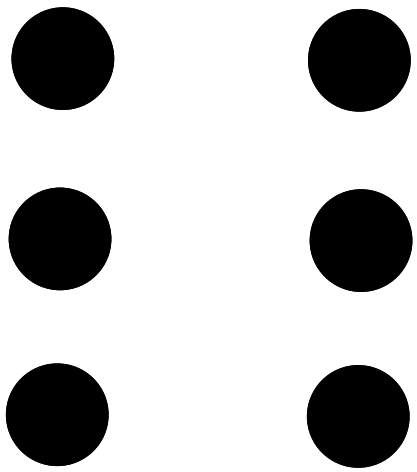

2)

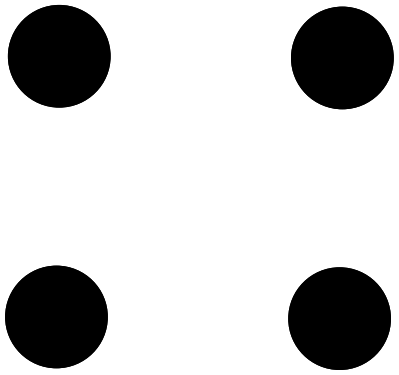

3)

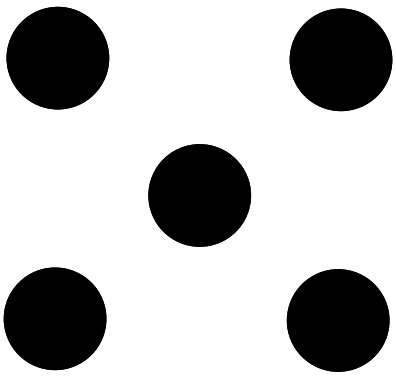

4)

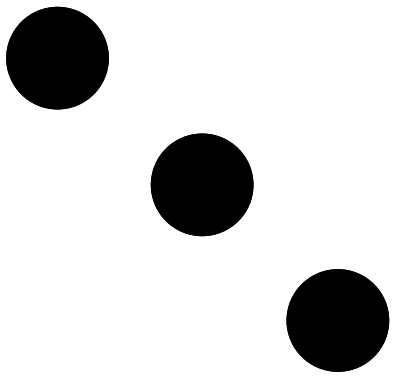