Finding the Change

Score out the coins that you would need to pay for each item and count how much change you would be given from 10p. Write the answer in the box!

I paid with	I bought	my change
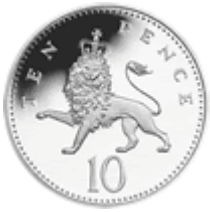	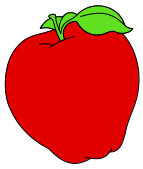 4p 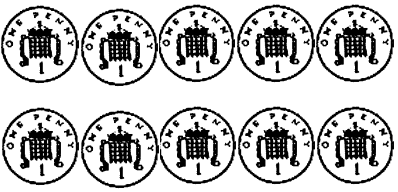	
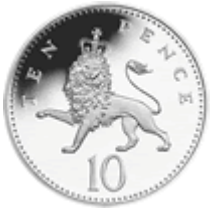	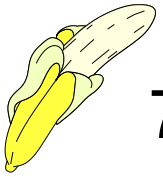 7p 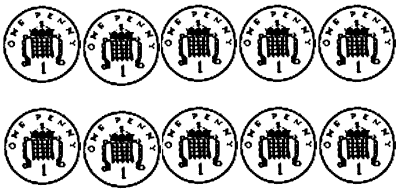	
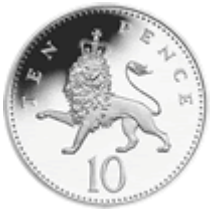	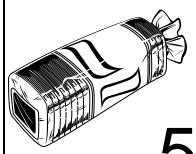 5p 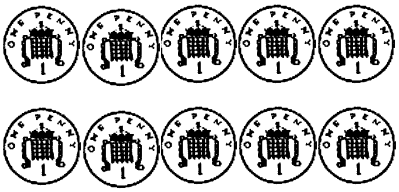	
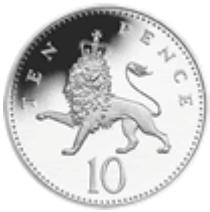	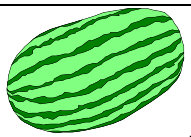 9p 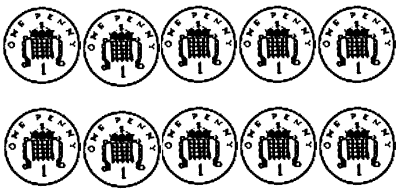	
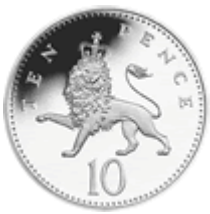	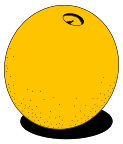 3p 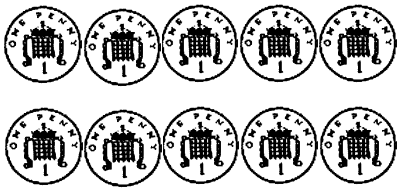	
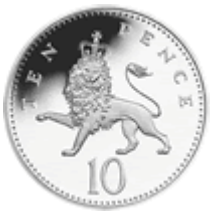	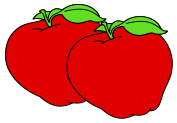 8p 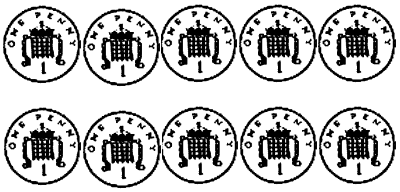	
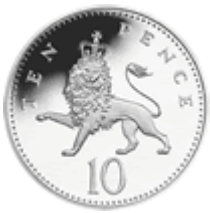	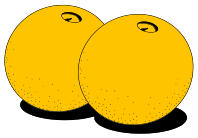 6p 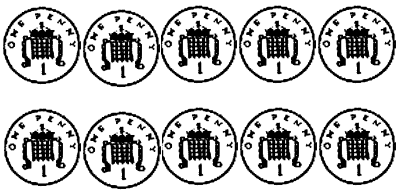	