Zoo Coordinates

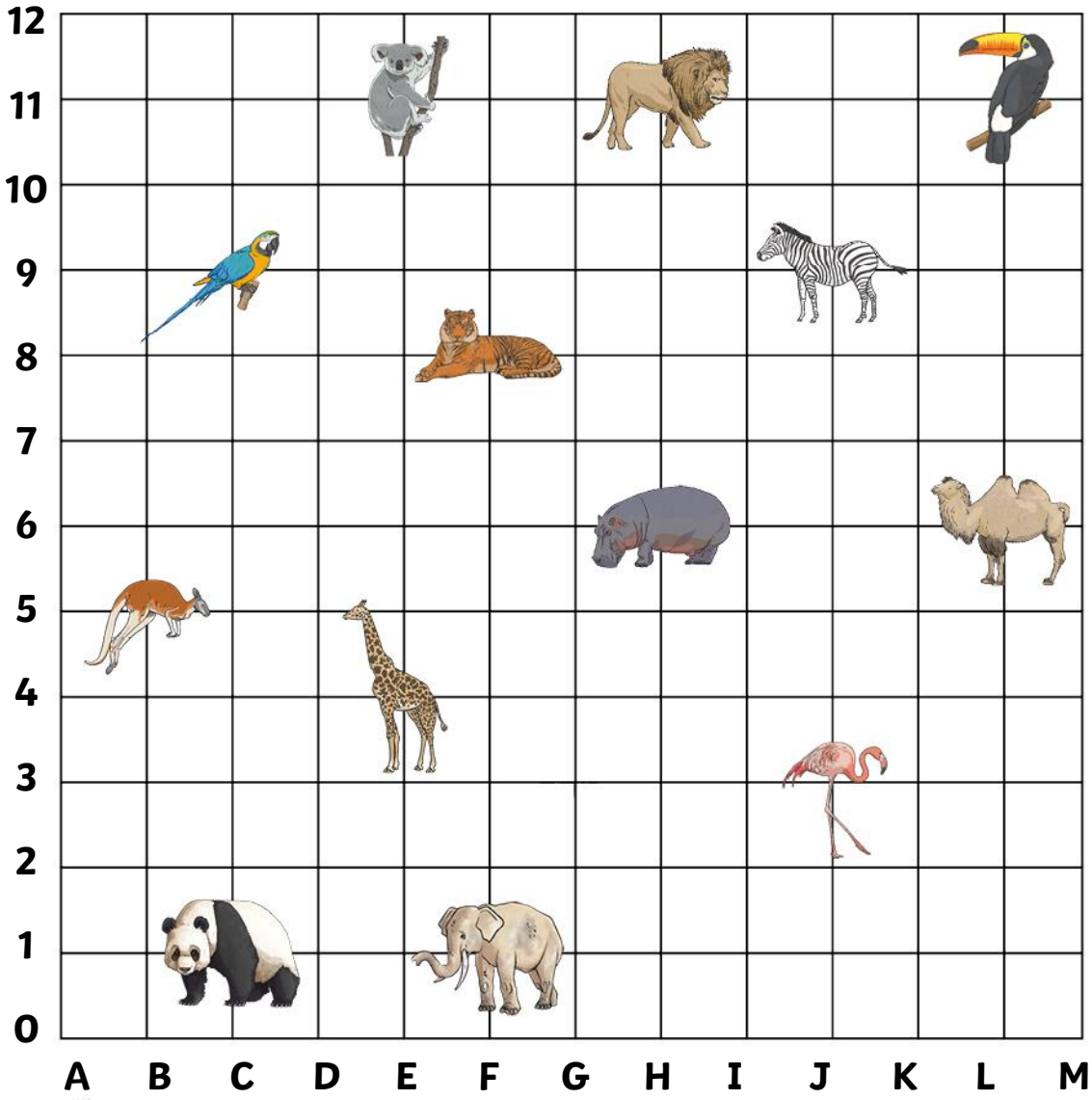

Which zoo animal is at the following coordinates?

(H,11)= _____ (H,6)= _____

(C,1)= _____ (L,6)= _____

(L,11)= _____ (B,5)= _____

(J,3)= _____ (J,9)= _____

(E,11)= _____ (F,8)= _____

parrot	kangaroo	panda
koala	tiger	giraffe
elephant	flamingo	hippo
camel	zebra	lion
toucan		

Zoo Coordinates

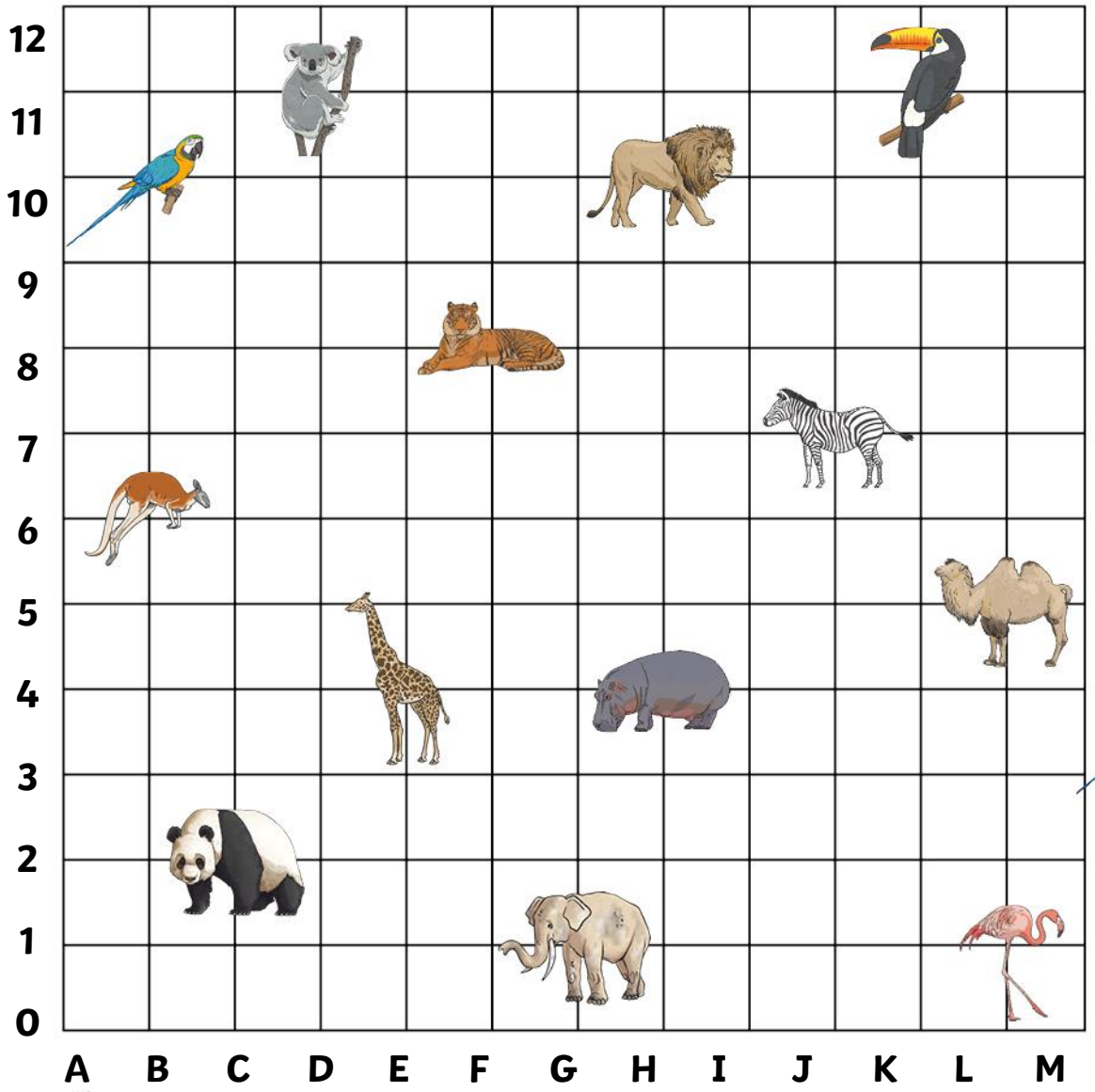

Write the coordinates for the zoo animals:

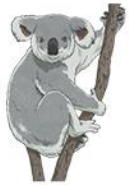
= (,)

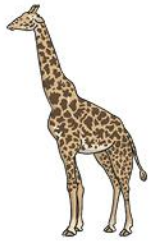
= (,)

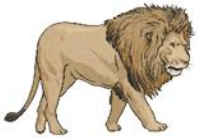
= (,)

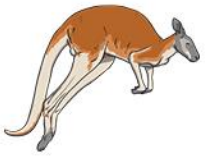
= (,)

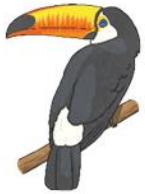
= (,)

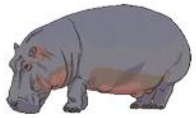
= (,)

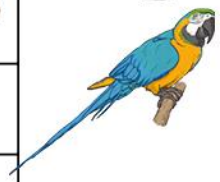
= (,)

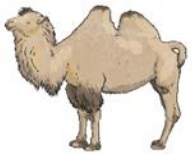
= (,)

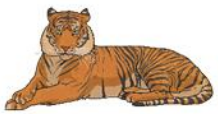
= (,)

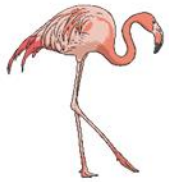
= (,)

Zoo Coordinates

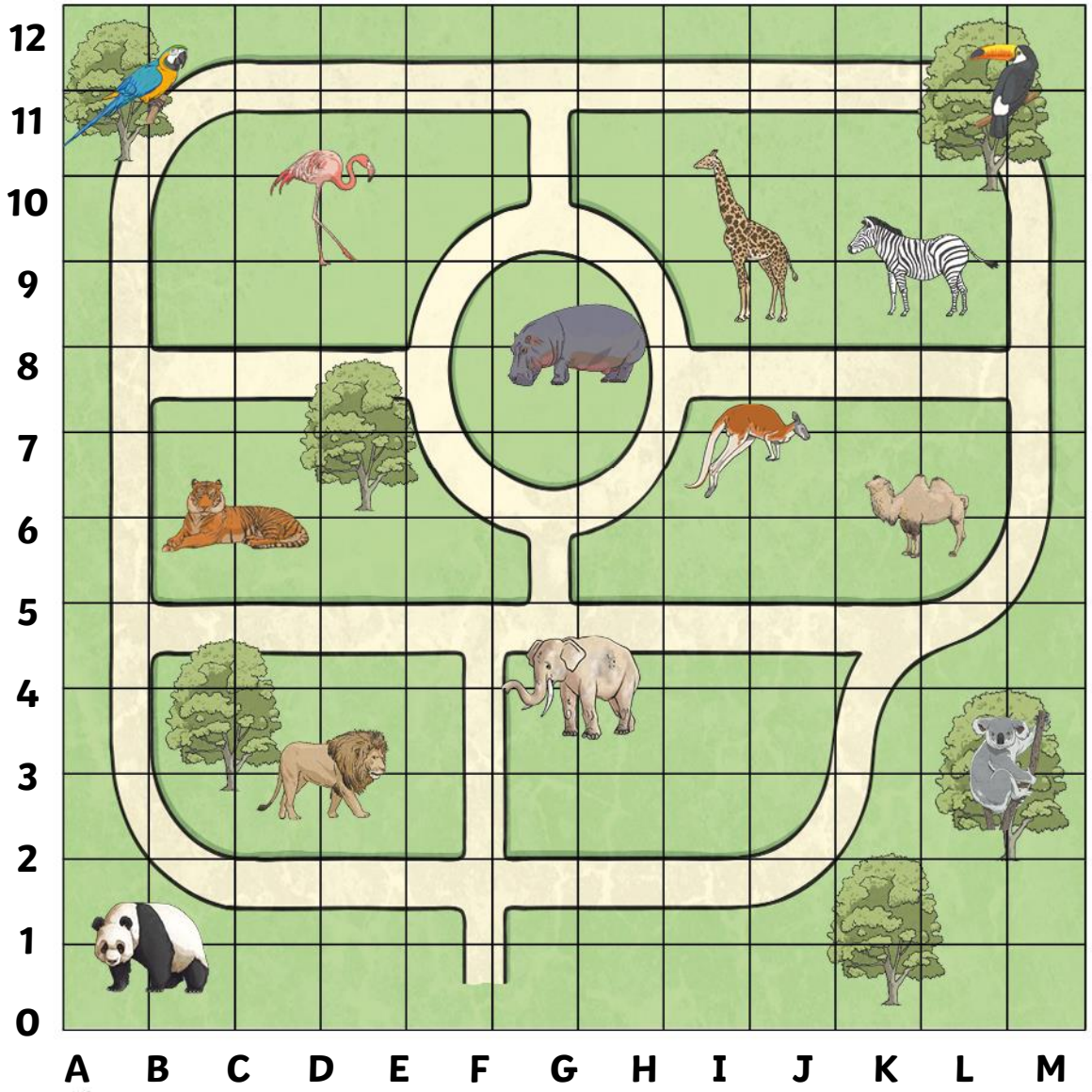

Which animal is at these coordinates on the zoo map?

(L,11)= _____ (C,6)= _____

(G,8)= _____ (D,10)= _____

(L,3)= _____ (B,1)= _____

Write the coordinates of these animals on the zoo map:

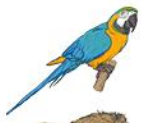 _____ 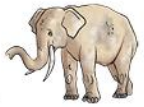 _____

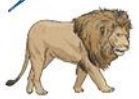 _____ 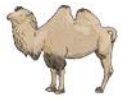 _____

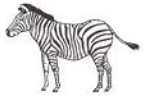 _____ 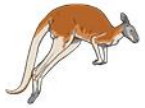 _____

Draw your own zoo animals at these coordinates on the map:

(G,1) **(B,9)** **(H,3)**

(I,3) **(I,6)** **(L,1)**