Missing Number Bonds of 100 Jigsaw Worksheet

Write in the missing number to make each jigsaw pair add to 10.

50			60
25		31	
	72		98
13			86
	43	19	

Can you think of two other number bonds of 100?

70	30	45	55	84	16