Coins and Notes

I can identify and say the value of notes and coins.

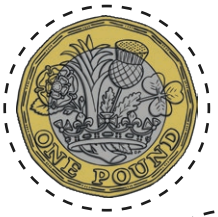

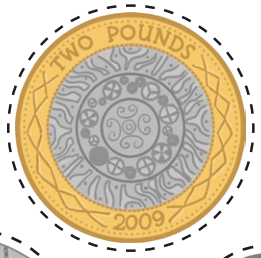

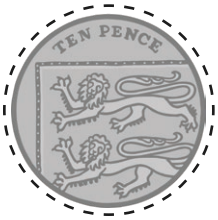

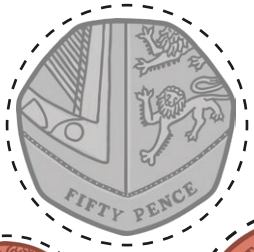

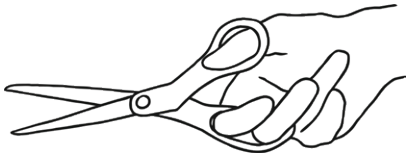

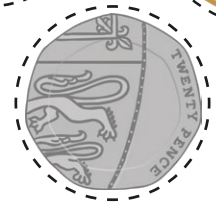

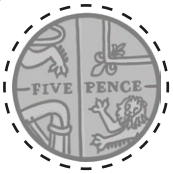

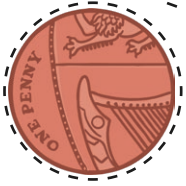

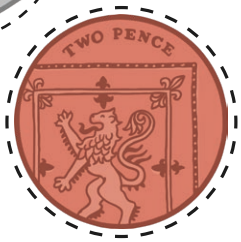

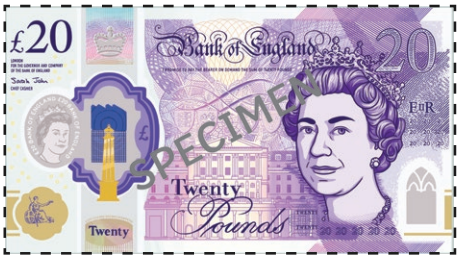

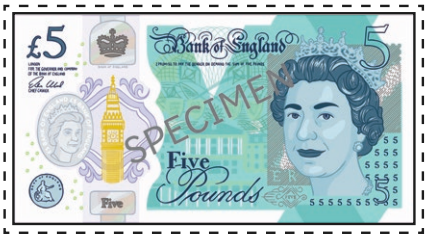

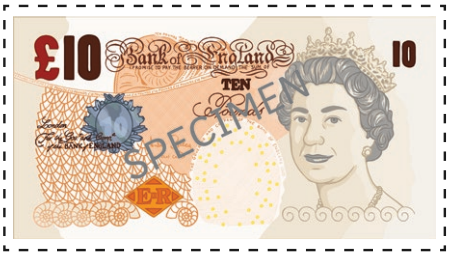

Cut and stick the coins and notes in the right place.

1p	
2p	
5p	
10p	
20p	
50p	

£1	
£2	
£5	
£10	
£20	

visit twinkl.com

Coins and Notes **Answers**

I can identify and say the value of notes and coins.

Cut and stick the coins and notes in the right place.

1p	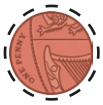
2p	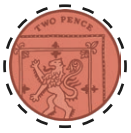
5p	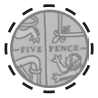
10p	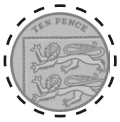
20p	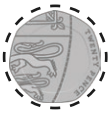
50p	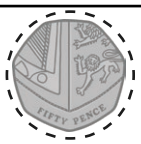
£1	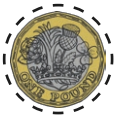
£2	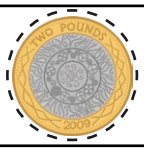
£5	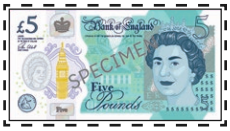
£10	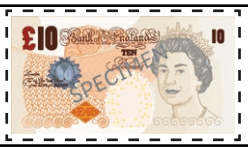
£20	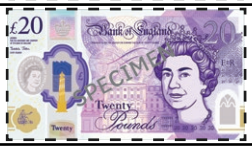

Coins and Notes

I can identify and say the value of notes and coins.

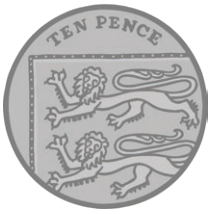	_____ p
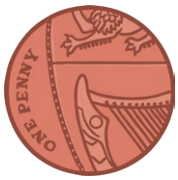	_____ p
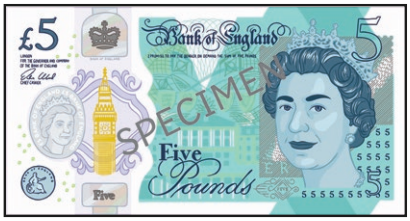	£ _____
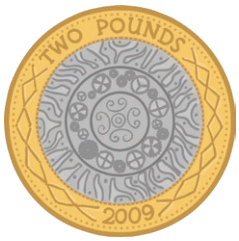	£ _____
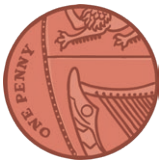	_____ p
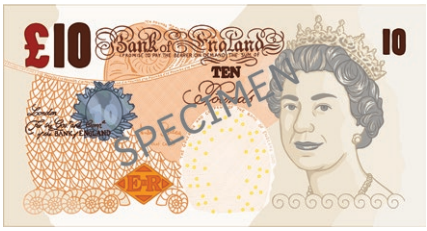	£ _____

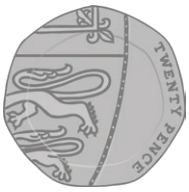 TWENTY PENCE	_____ p
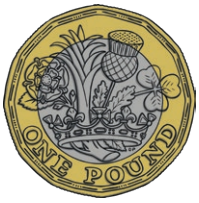 ONE POUND	£ _____
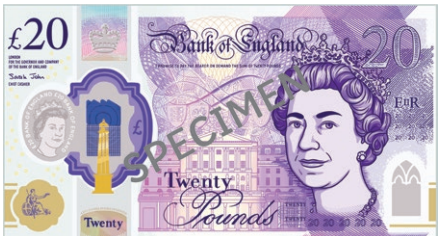 £20 Bank of England SPECIMEN Twenty Pounds Twenty	£ _____
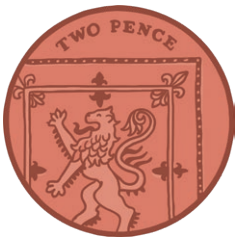 TWO PENCE	_____ p
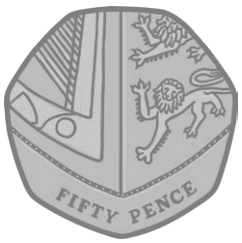 FIFTY PENCE	_____ p

Coins and Notes **Answers**

I can identify and say the value of notes and coins.

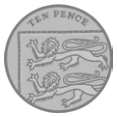	10p
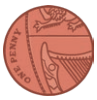	1p
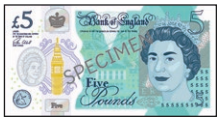	£5
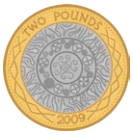	£2
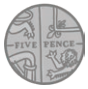	5p
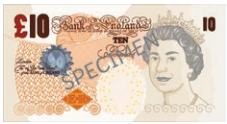	£10
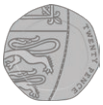	20p
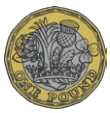	£1
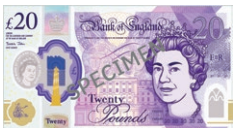	£20
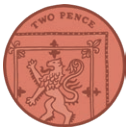	2p
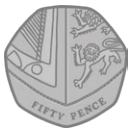	50p

Coins and Notes

I can identify and say the value of notes and coins.

Write the value of these notes and coins. Don't forget to write pounds (£) or pence (p).

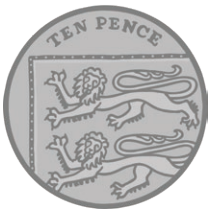	
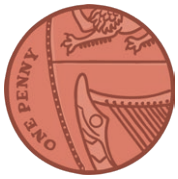	
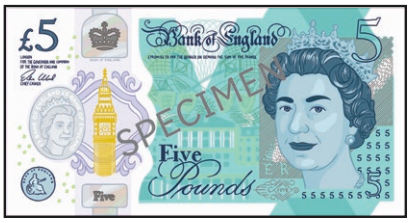	
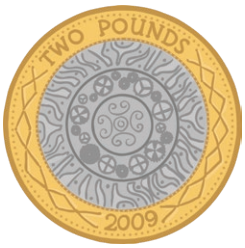	
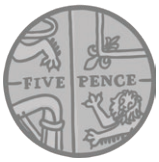	
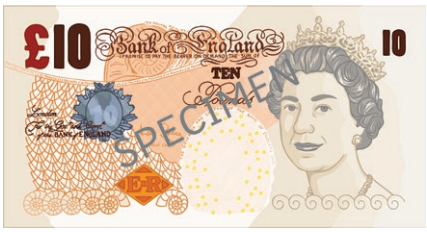	

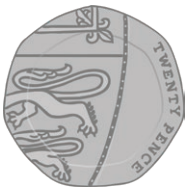 TWENTY PENCE	
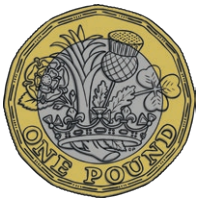 ONE POUND	
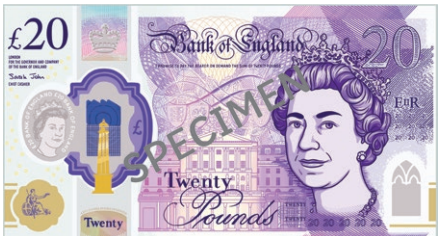 £20 Bank of England SPECIMEN Twenty Pounds Twenty	
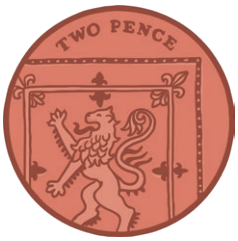 TWO PENCE	
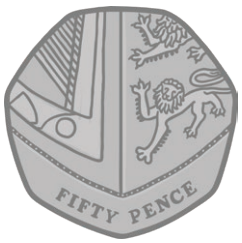 FIFTY PENCE	

Coins and Notes **Answers**

I can identify and say the value of notes and coins.

Write the value of these notes and coins. Don't forget to write pounds (£) or pence (p).

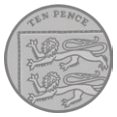	10p
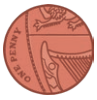	1p
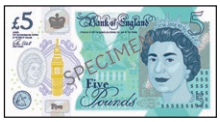	£5
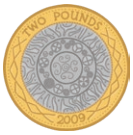	£2
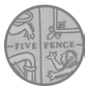	5p
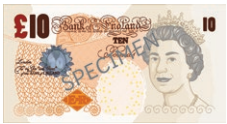	£10
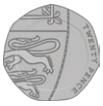	20p
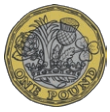	£1
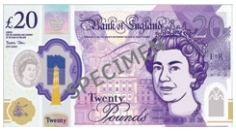	£20
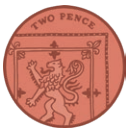	2p
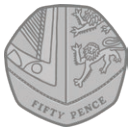	50p