
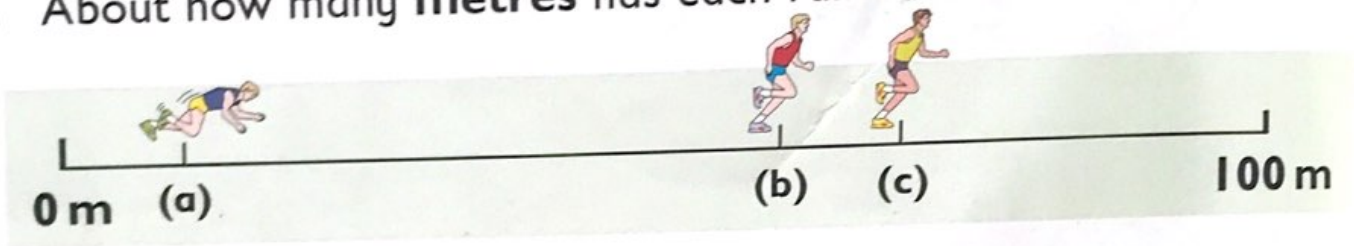


Estimate.


1 About how many **centimetres** has each snail travelled?



2 About how many **metres** has each runner travelled?



3 About how many **kilometres** has each car travelled?



4 The number on each lid shows how many sweets the jar holds when full.

About how many sweets are in each jar now?

