# Pyramid Puzzles

Use addition and subtraction calculations to complete these pyramids. The first one has been done for you.

1)

| | | | |
|---|---|---|---|
| 1940 | | | |
| 930 | 1010 | | |
| 370 | 560 | 450 | |
| 150 | 220 | 340 | 110 |

2)

| | | | |
|---|---|---|---|
| 1570 | | | |
| 900 | | | |
| | 370 | 300 | |
| 310 | 220 | | 150 |

3)

| | | | |
|---|---|---|---|
| | | | |
| 1010 | 1230 | | |
| 400 | | 620 | |
| 140 | 260 | 350 | |

4)

| | | | |
|---|---|---|---|
| 3320 | | | |
| 1540 | | | |
| 830 | 710 | 1070 | |
| 390 | | | 800 |

5)

| | | | |
|---|---|---|---|
| | | | |
| 2280 | | | |
| 980 | 1300 | | |
| 550 | | 870 | 240 |

6)

| | | | | |
|---|---|---|---|---|
| | | 185 358 | | |
| | | | | |
| | 59 015 | 39 084 | 48 175 | |
| 39 523 | 19 492 | | 28 583 | |

7)

| | | | | |
|---|---|---|---|---|
| | | | | |
| | 3730 | 3130 | | |
| | 1650 | | 1050 | |
| | 1200 | 680 | | |

Extension: Create your own pyramid puzzle for a partner to solve.

| | | | | |
|---|---|---|---|---|
| | | | | |
| | | | | |
| | | | | |
| | | | | |

# Pyramid Puzzles

Use addition and subtraction calculations to complete these pyramids. The first one has been done for you.

1)

| | | | |
|---|---|---|---|
| 2265 | | | |
| 1215 | 1050 | | |
| 646 | 569 | 481 | |
| 194 | 452 | 117 | 364 |

2)

| | | | |
|---|---|---|---|
| 3480 | | | |
| 1631 | | | |
| | 974 | 875 | |
| 411 | 246 | | 147 |

3)

| | | | |
|---|---|---|---|
| | | | |
| 2320 | 2235 | | |
| 934 | | 849 | |
| 289 | 645 | 741 | |

4)

| | | | |
|---|---|---|---|
| 3091 | | | |
| 1414 | | | |
| 893 | 521 | 1156 | |
| 577 | | | 951 |

5)

| | | | |
|---|---|---|---|
| | | | |
| 2704 | | | |
| 981 | 1723 | | |
| 395 | | 1137 | 779 |

6)

| | | | | |
|---|---|---|---|---|
| | | 3627 | | |
| | | | | |
| | 1170 | 833 | 791 | |
| 672 | 498 | | | 456 |

7)

| | | | | |
|---|---|---|---|---|
| | | | | |
| | 2222 | 2127 | | |
| | 1285 | | 1190 | |
| | 588 | 349 | | |

Extension: Create your own pyramid puzzle for a partner to solve.

| | | | | |
|---|---|---|---|---|
| | | | | |
| | | | | |
| | | | | |
| | | | | |

# Pyramid Puzzles

Sort the numbers below into the correct positions on the blank pyramid. Remember to check your calculations once completed. The first question has been completed for you.

1)

| | | | | |
|---|---|---|---|---|
| 2610 | 1060 | 1540 | 2180 | 1120 |
| 4800 | 9170 | 1070 | 2190 | 4370 |

| | | | |
|---|---|---|---|
| 9170 | | | |
| 4800 | 4370 | | |
| 2610 | 2190 | 2180 | |
| 1540 | 1070 | 1120 | 1060 |

2)

| | | | | |
|---|---|---|---|---|
| 3440 | 1910 | 1530 | 5390 | 3860 |
| 840 | 8830 | 690 | 3170 | 1070 |

| | | | |
|---|---|---|---|
| | | | |
| | | | |
| | | | |
| | | | |

3)

| | | | | |
|---|---|---|---|---|
| 2401 | 4803 | 1347 | 2327 | 4728 |
| 2402 | 1054 | 1055 | 9531 | 1273 |

| | | | |
|---|---|---|---|
| | | | |
| | | | |
| | | | |
| | | | |

4)

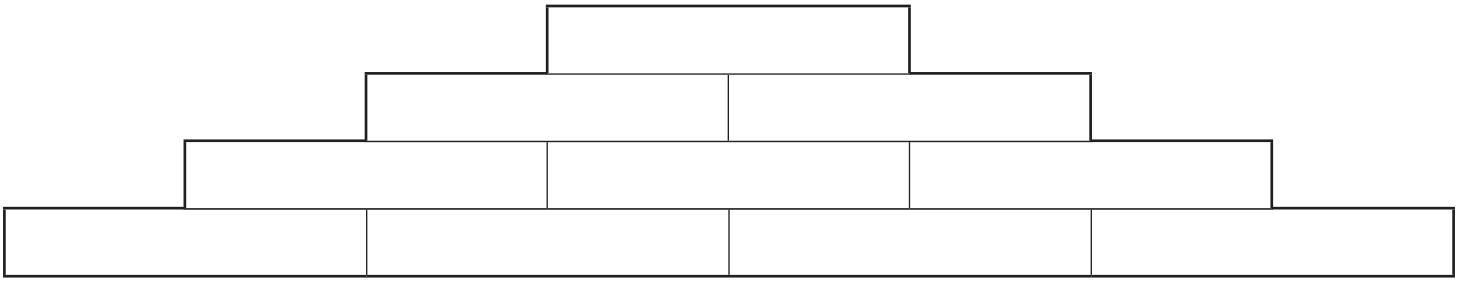

| | | | | |
|---|---|---|---|---|
| 5172 | 1101 | 2539 | 1007 | 2633 |
| 2171 | 1164 | 9882 | 4710 | 1532 |

5)

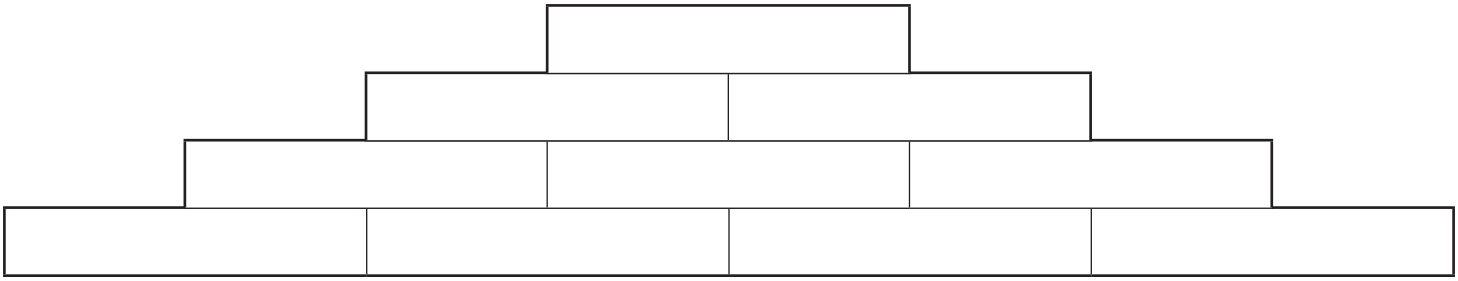

| | | | | |
|---|---|---|---|---|
| 2358 | 1046 | 4764 | 2406 | 1312 |
| 9372 | 2202 | 1108 | 1094 | 4608 |