Addition and Subtraction with Change

Challenge Cards

1.

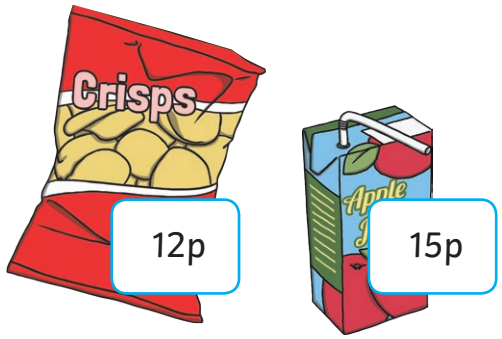

Jack buys a packet of crisps and a drink. How much do they cost altogether?

2.

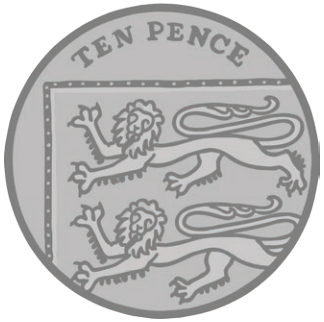

Janine has 18p in her purse. She puts 10p in the collection for Comic Relief. How much does she have left?

3.

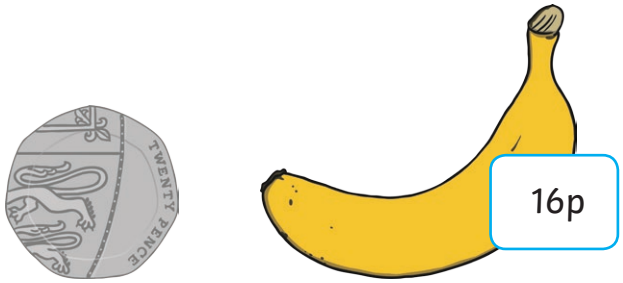

Sabina's mother gives her 20p to buy her brother a banana. She buys a banana for 16p. How much change will she receive?

Addition and Subtraction with Change

4.

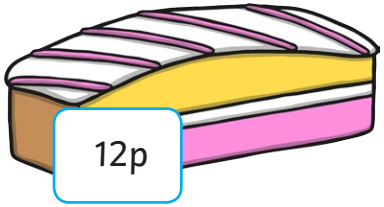

Annie has 20p. She gives her brother 12p to buy a cake at the school fair. How much money will she have left?

twinkl.com

Addition and Subtraction with Change

1.

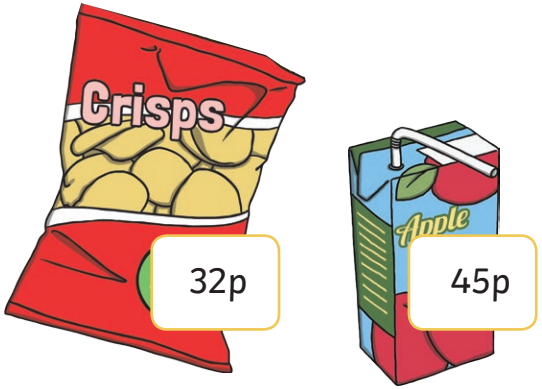

Annie buys a packet of crisps and a drink. How much do they cost altogether?

twinkl.com

Addition and Subtraction with Change

2.

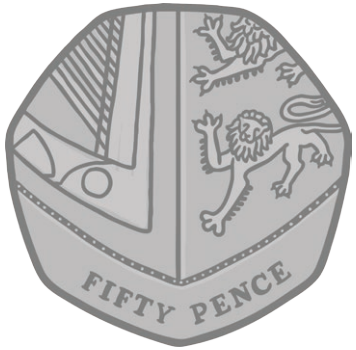

Poppy has 87p in her purse. She puts 50p in the collection for Children in Need. How much does she have left?

twinkl.com

Addition and Subtraction with Change

3.

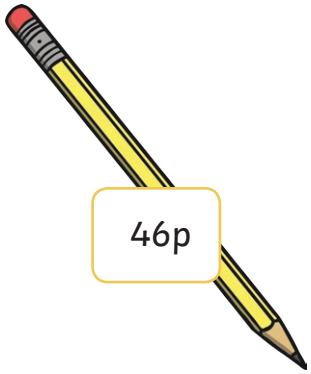

Halim's mother gives him £1 to buy his sister a birthday present. He buys a pencil for 46p. How much change will he receive?

twinkl.com

4.

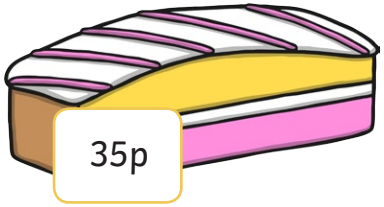

Elena has 90p. She gives her sister 35p to buy a cake at the school fair. How much money will she have left?

twinkl.com

5.

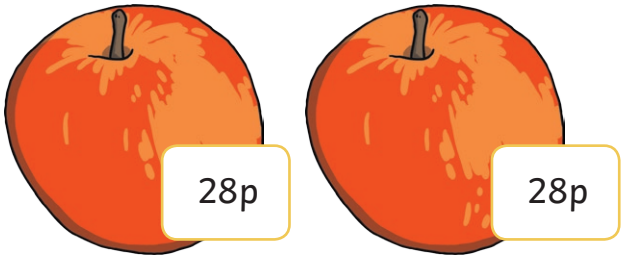

Ben buys 2 apples at the school fruit shop and gives one to his friend. How much does he spend?

twinkl.com

6.

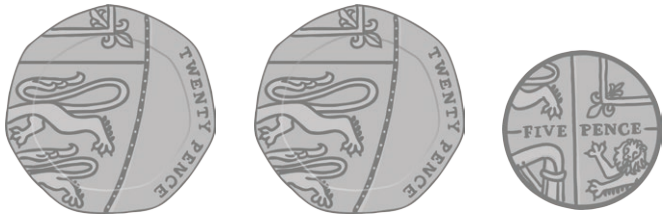

Grace puts 45p in the collection for a local charity. She has 52p left.
How much money did she have before making the donation?

twinkl.com

7.

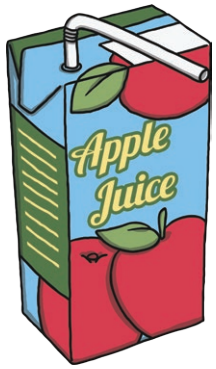

Sebastian has 78p and buys his sister a drink. He has 29p left. How much did the drink cost?

twinkl.com

Addition and Subtraction with Change

8.

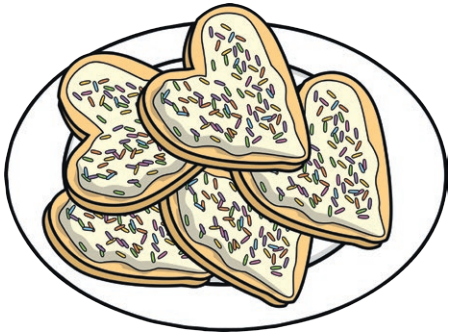

Amelia has 87p. She goes with her brother to the school fair. She gives him some money to buy a biscuit and has 53p left.How much did she give her brother?

twinkl.com

Addition and Subtraction with Change

1.

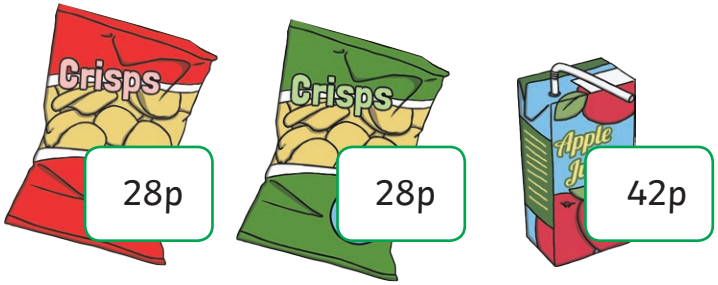

Oscar buys 2 packets of crisps. How much do they cost altogether?
He has £1 to spend altogether. He also wants to buy a drink. Has he got enough money left?

twinkl.com

Addition and Subtraction with Change

2.

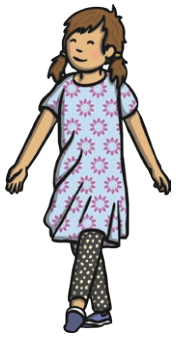

Monika has £1.15. She sponsors her friend 40p per mile for a sponsored walk. Her friend walks 2 miles. How much will she have left after giving her friend the sponsor money?

twinkl.com

Addition and Subtraction with Change

3.

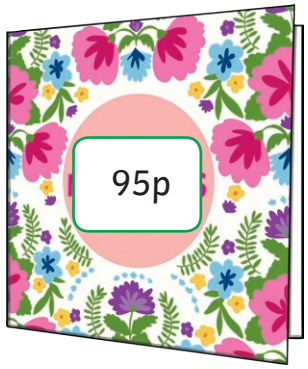

Hardeep buys his mother a birthday card for 95p. He has 32p left. How much did he have before buying the present?

twinkl.com

4. Lorna buys a drink and a packet of nuts. She pays with a £1 coin. How much change does she receive?

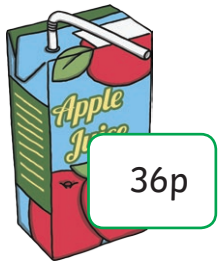

36p

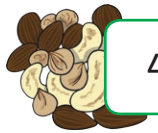

42p

twinkl.com

Addition and Subtraction with Change

5.

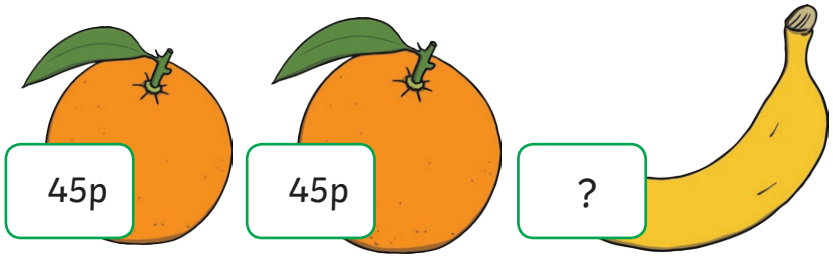

Michael spends £1.24 on one banana and two oranges. How much does the banana cost?

45p

45p

?

twinkl.com

Addition and Subtraction with Change

6.

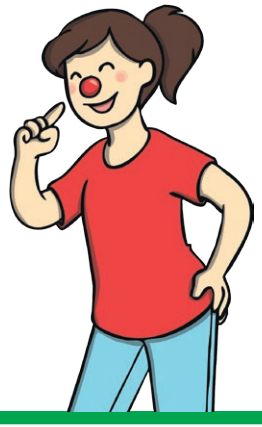

Selma buys a red nose for Comic Relief. She gets 25p change from £1. How much does the red nose cost?

twinkl.com

Addition and Subtraction with Change

7. Lucas takes £1.00 to the school fair. He buys a book and a set of playing cards. How much does he have left?

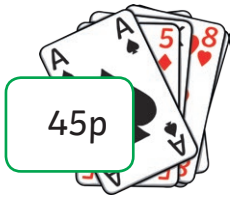

45p

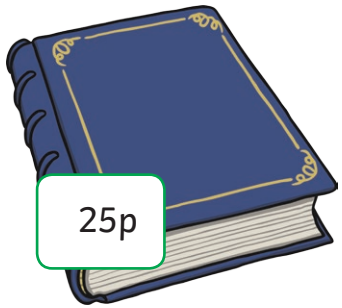

25p

twinkl.com

Year 2 Addition and Subtraction with Change ★★★

8. Ruby has the following coins in her purse: £1, 20p, 10p, 5p.
   She buys a drink and a cake.
   Which coins will she use to pay and what will be her change?

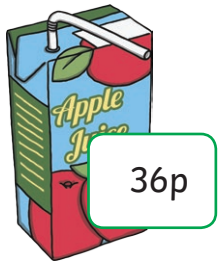

36p

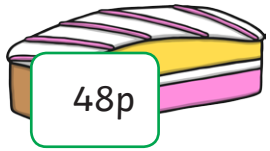

48p

twinkl.com

Addition and Subtraction with Change **Answers** ★

1. 27p
2. 8p
3. 4p
4. 8p

twinkl.com

Addition and Subtraction with Change **Answers** ★★

1. 77p
2. 37p
3. 54p
4. 55p
5. 56p
6. 97p
7. 49p
8. 34p

twinkl.com

Addition and Subtraction with Change **Answers** ★★★

1. 56p. Yes, he has 44p left.
2. 35p
3. £1.27
4. 22p
5. 34p
6. 75p
7. 30p
8. £1 with 16p change

twinkl.com