Addition and Subtraction Word Problems

Challenge Cards

twinkl

1.

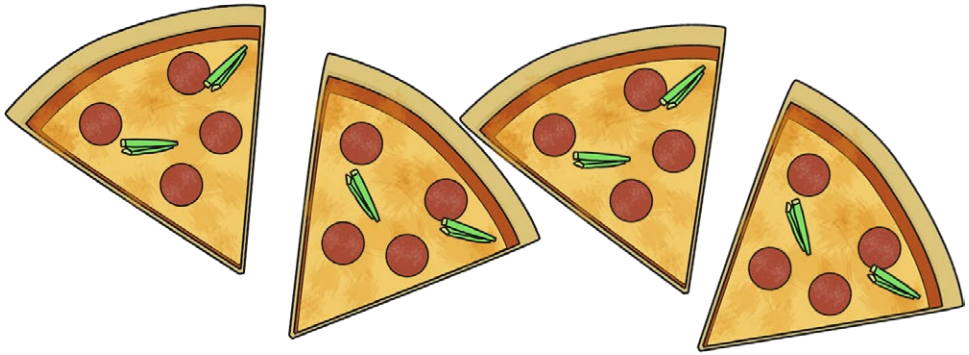

If you have 67 slices of pizza and 15 slices are eaten, how many slices would you have left?

twinkl.com

2.

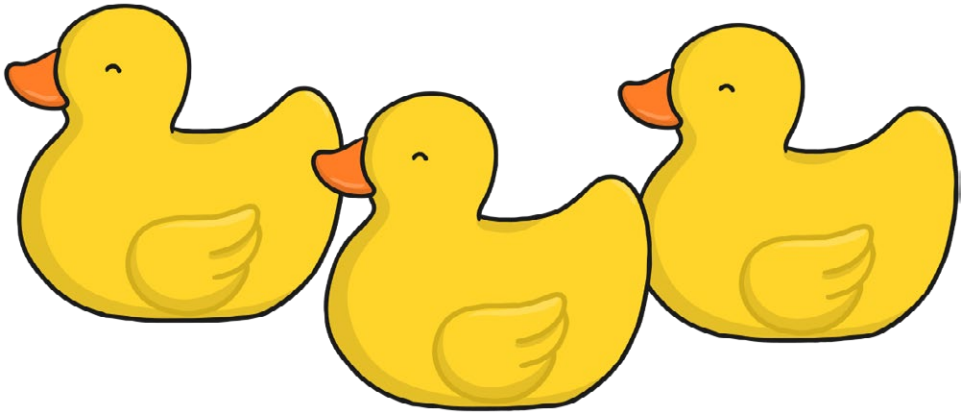

If you have 72 rubber ducks and are given another 17, how many rubber ducks would you have?

twinkl.com

3.

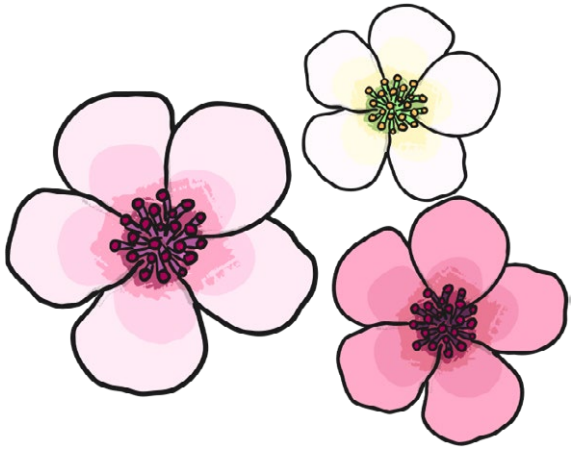

If you have 100 flowers and give 34 of them away, how many would you have left?

twinkl.com

4.

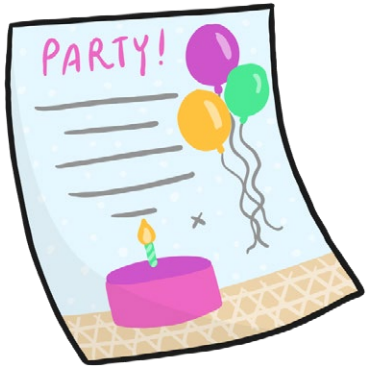

If you invite 53 people to a party and 24 of them say they can't come, how many people will be at the party?

twinkl.com

5.

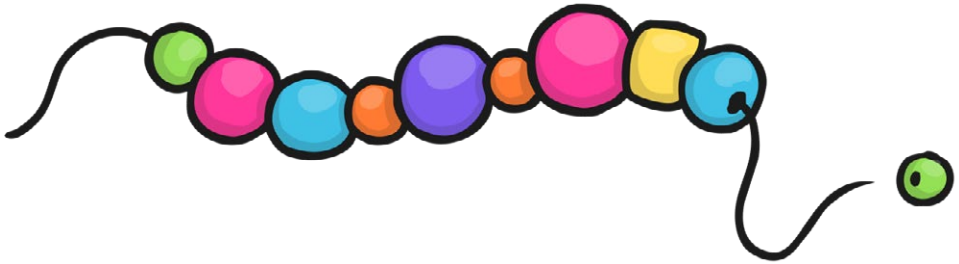

If you find 49 wooden beads under the sofa and then find another 50 in a box, how many beads would you have?

twinkl.com

6.

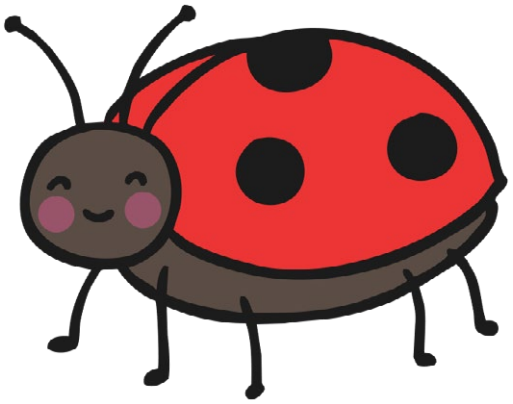

If you count 85 ladybirds in your garden and 21 fly away, how many ladybirds would be left?

twinkl.com

7.

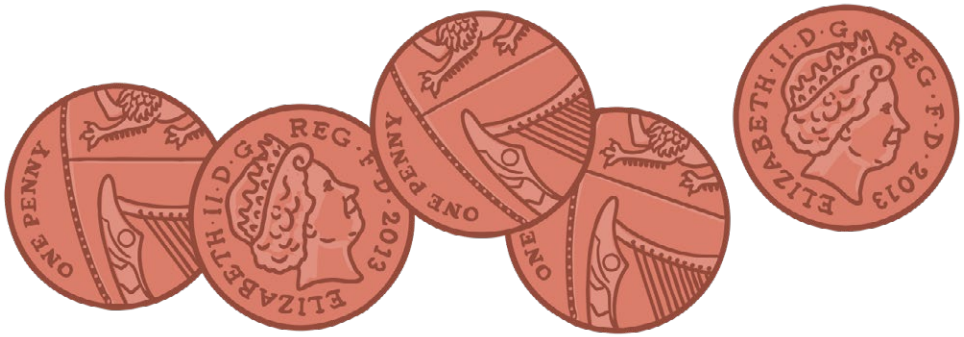

If you have 47 pennies and you find another 13 in your pocket, how many pennies would you have?

twinkl.com

8.

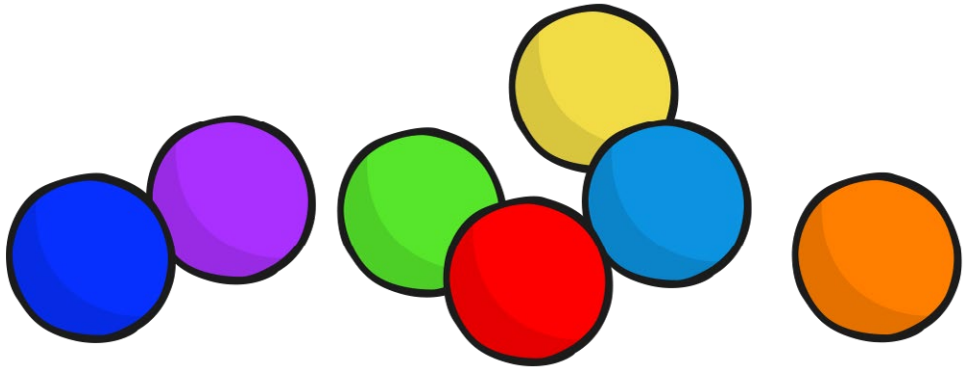

If you have 57 gobstoppers and eat 18 of them, how many would you have left?

twinkl.com

9.

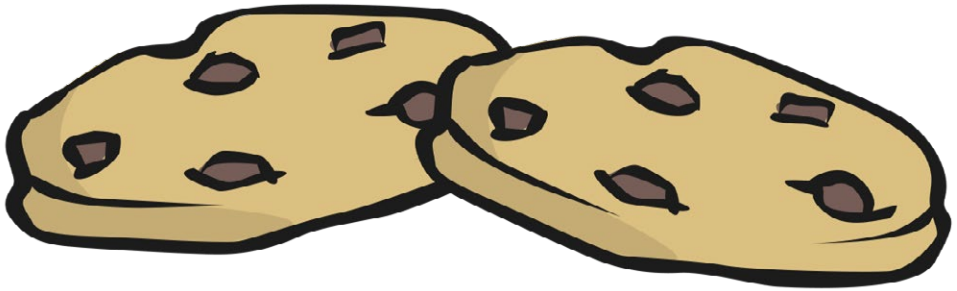

If you bake 50 cookies and then bake another 45, how many cookies would you have baked?

twinkl.com

10.

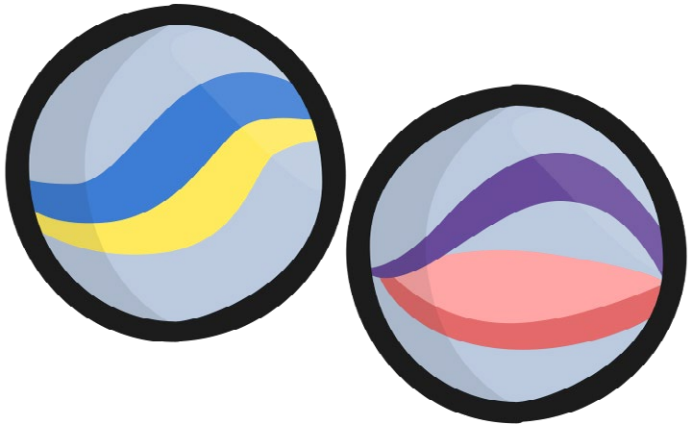

If you have 28 marbles and win another 29, how many marbles would you have?

twinkl.com

11.

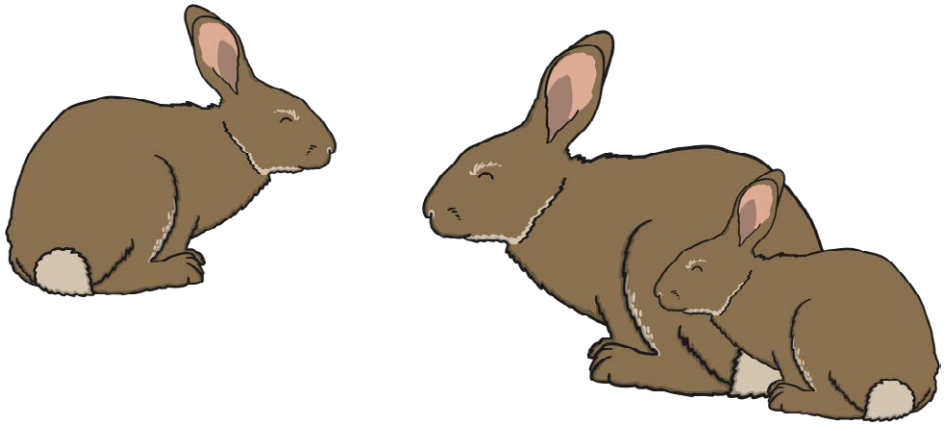

If you count 67 rabbits in a field and 52 of them hop away, how many rabbits would be left?

twinkl.com

12.

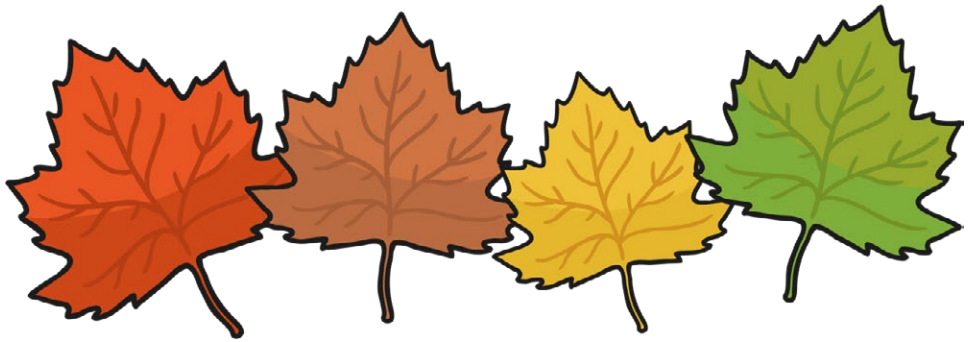

If you count 70 leaves on a path and another 24 leaves fall to the ground, how many leaves would there be?

twinkl.com

13.

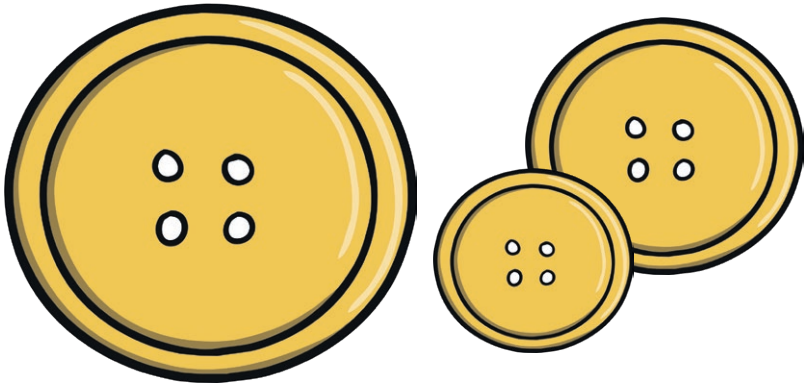

If you have 54 buttons but lose 14 of them, how many are left?

twinkl.com

14.

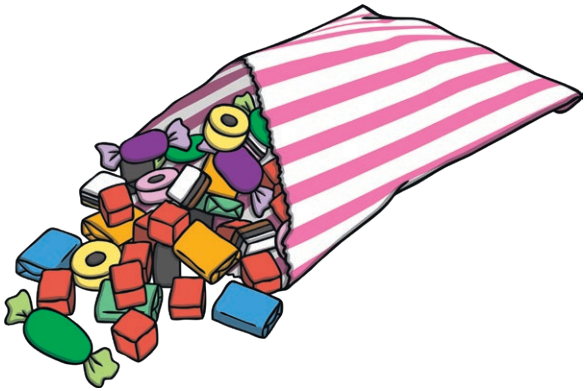

If you have 38 sweets and buy 19 more, how many sweets will you have?

twinkl.com

15.

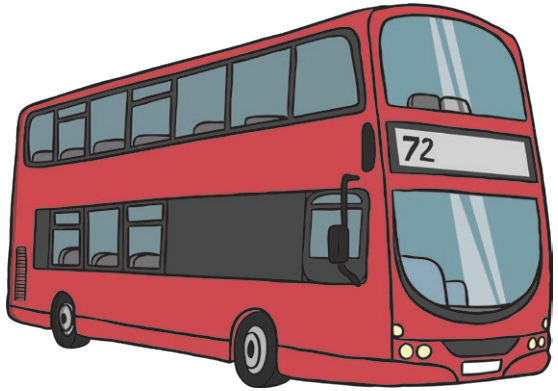

If you have 68 people on the bus and 26 get off, how many people are left?

twinkl.com

16.

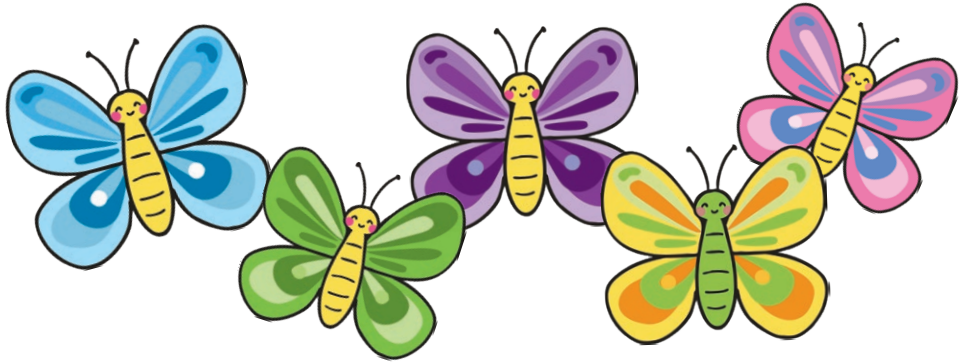

If you spot 36 butterflies in your garden and 11 more join them, how many butterflies would there be altogether?

twinkl.com

Addition and Subtraction to 100 Word Problems

17.

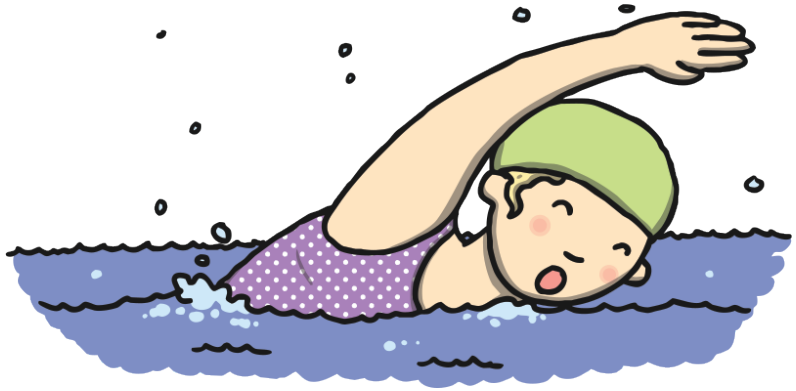

If 96 people are sunbathing on the beach and 18 go for a swim, how many people are left sunbathing?

twinkl.com

Addition and Subtraction to 100 Word Problems

18.

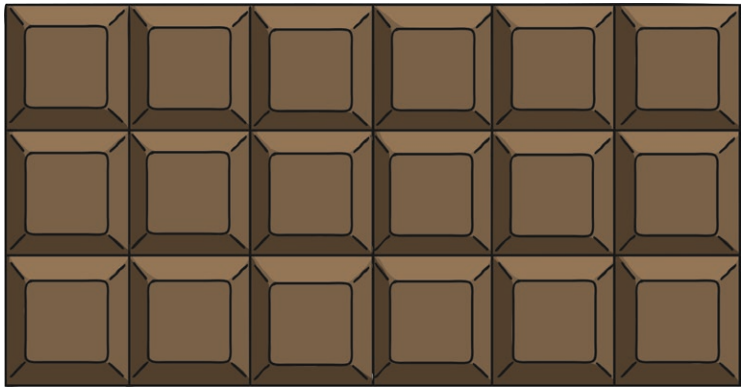

If you have 49 pieces of chocolate and give 24 pieces away, how many pieces of chocolate do you have left?

twinkl.com

Addition and Subtraction to 100 Word Problems

19.

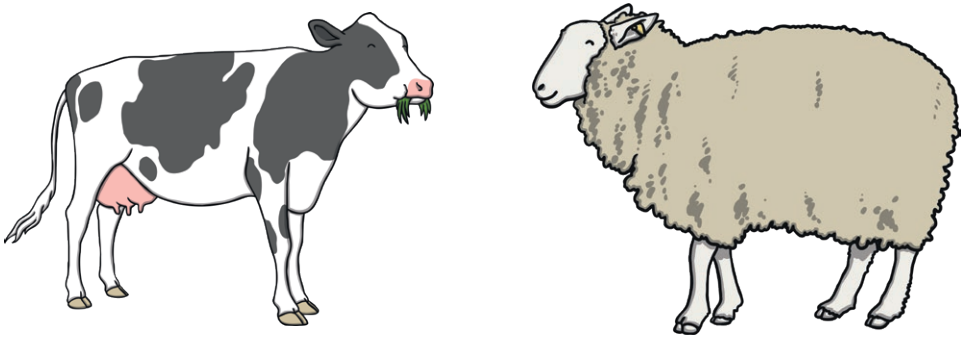

If you count 62 sheep in a field and 24 cows, how many animals are there altogether?

twinkl.com

20.

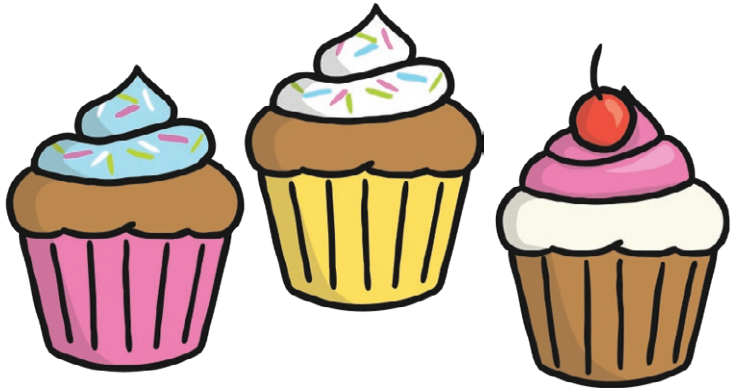

If you make 43 cupcakes for a party and eat 14 of them, how many cupcakes are left?

twinkl.com

21.

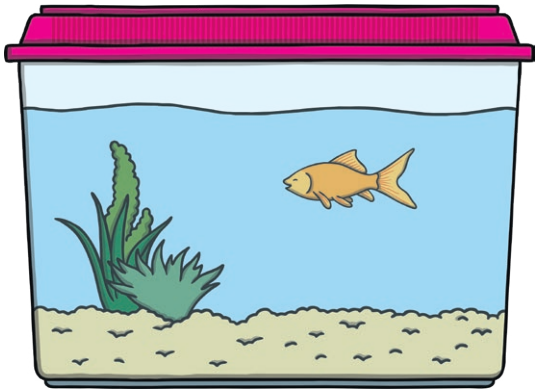

If you see 34 fish in a fish tank and 7 more are put in, how many fish are there altogether?

twinkl.com

Answers

1. **67 - 15 = 52**
2. **72 + 17 = 89**
3. **100 - 34 = 66**
4. **53 - 24 = 29**
5. **49 + 50 = 99**
6. **85 – 21 = 64**
7. **47 + 13 = 60**
8. **57 – 18 = 39**
9. **50 + 45 = 95**
10. **28 + 29 = 57**
11. **67 – 52 = 15**
12. **70 + 24 = 94**
13. **54 - 14 = 40**
14. **38 + 19 = 57**
15. **68 – 26 = 42**
16. **36 + 11 = 47**
17. **96 – 18 = 78**
18. **49 – 24 = 25**
19. **62 + 24 = 86**
20. **43 – 14 = 29**
21. **34 + 7 = 41**

twinkl.com