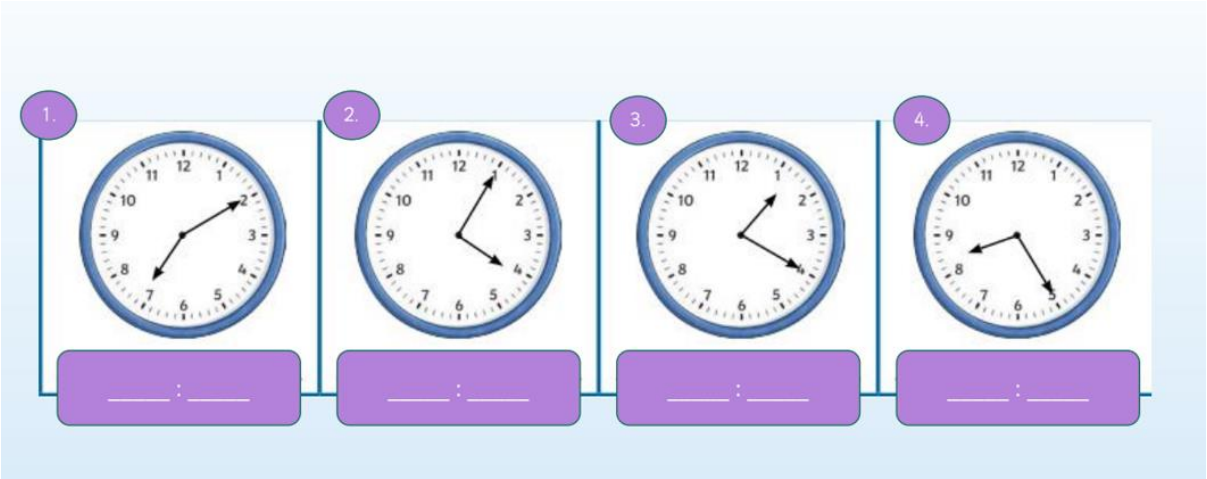

The first four clocks all show 'minute past' the hour. Have a go at recording these using digital time.

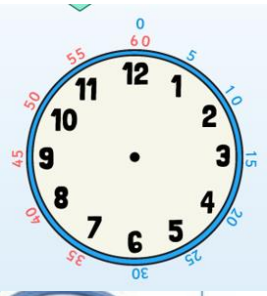

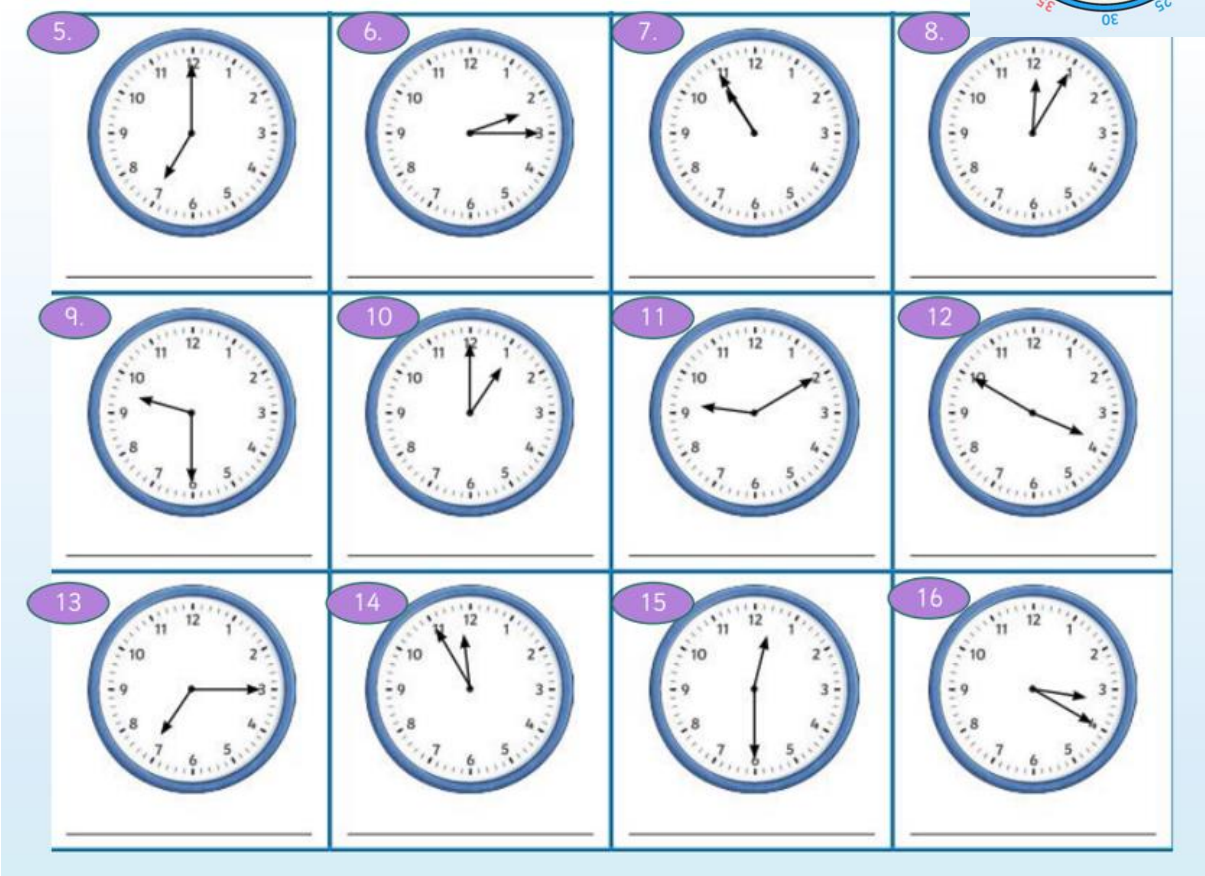

Now have a go at these mixed times. Remember digital time is ALWAYS minutes past. Use the clock below to help you.