Money Totals 2

Name _____

Count the coins then draw the coins needed to make the amounts.

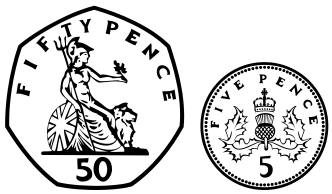

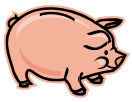

70p

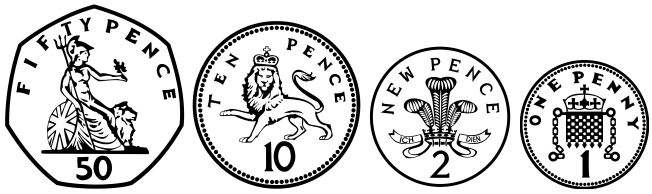

79p

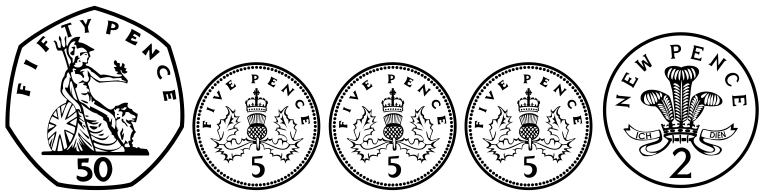

87p

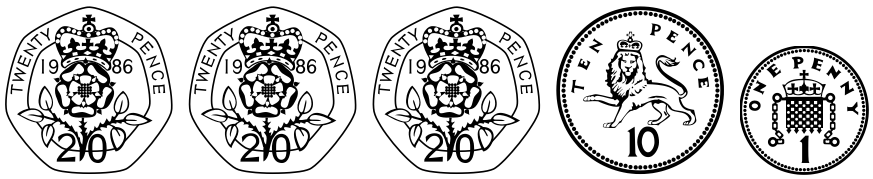

94p

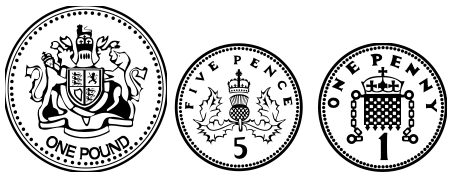

£1.22

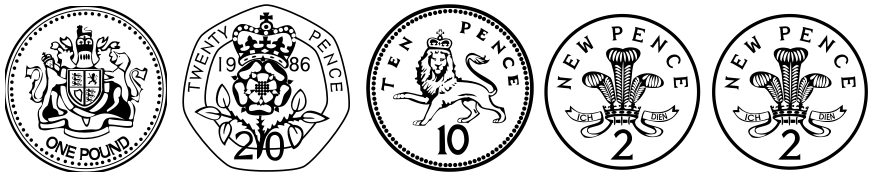

£1.56

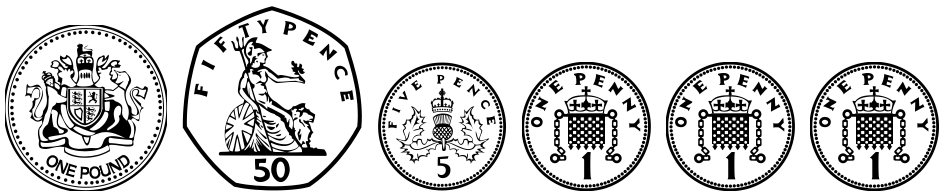

£1.76