Money: Change

Name _____

Add up the totals then work out the change.

Coins	Total	Change from £1
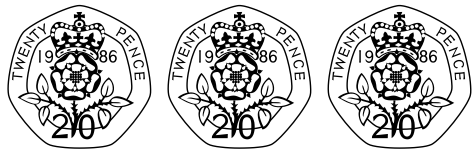		
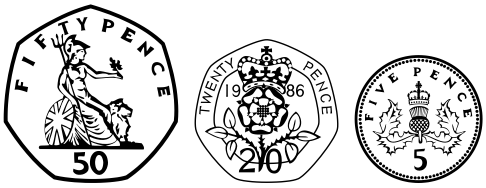		
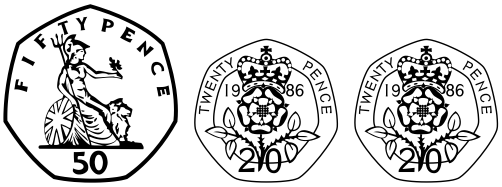		
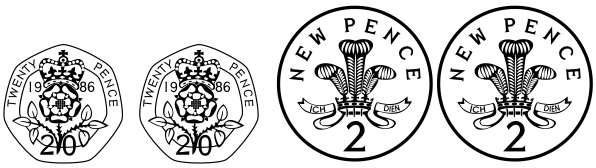		
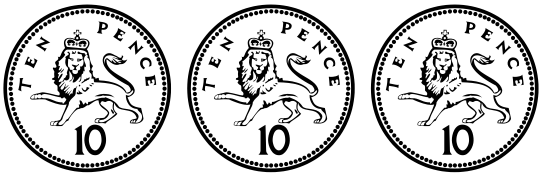		
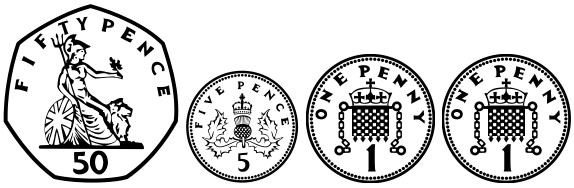		
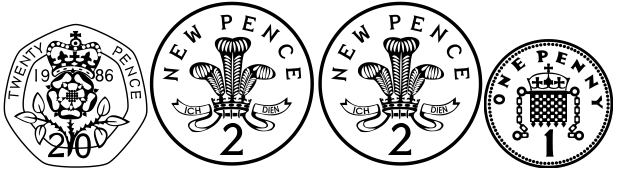		
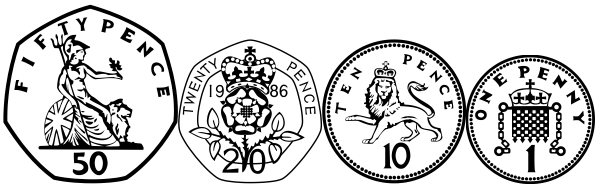		