Visual Representations of Percentages

Aim: I can recognise a percentage relates to 'number of parts per hundred'.

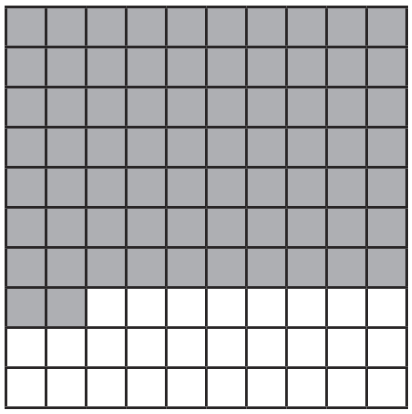

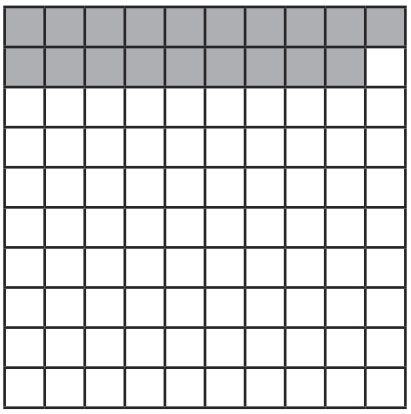

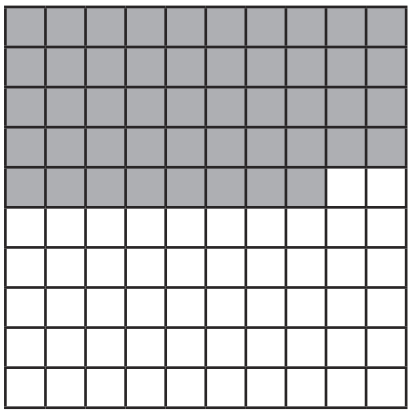

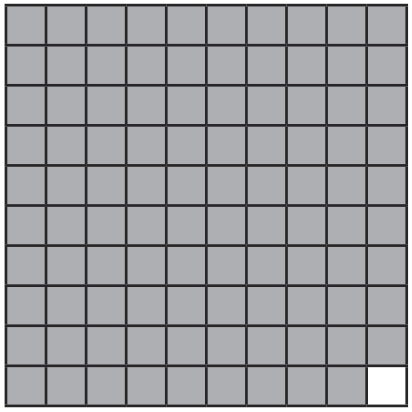

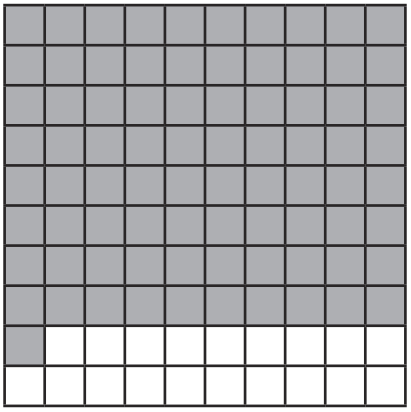

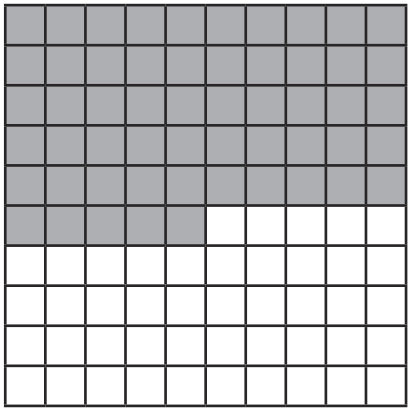

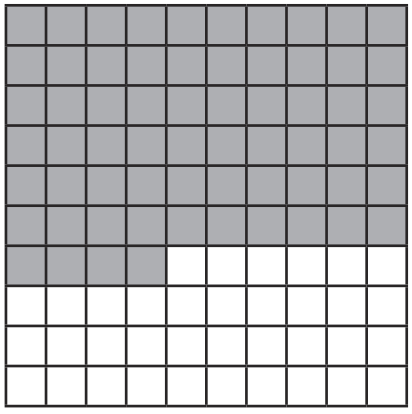

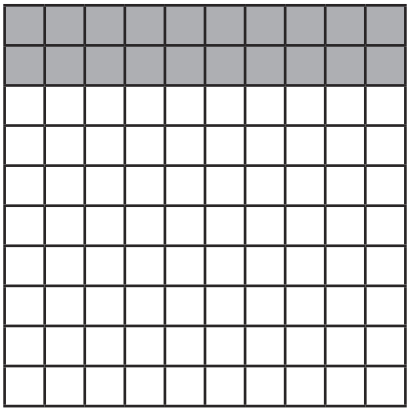

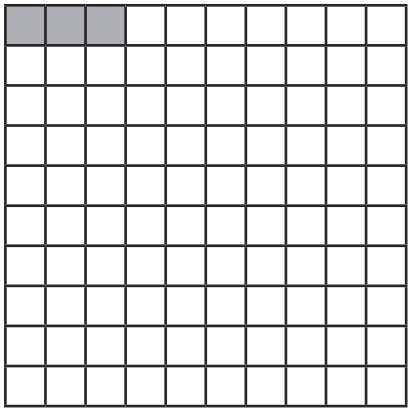

Write the percentage represented by the following:

Visual Representations of Percentages

Aim: I can recognise a percentage relates to 'number of parts per hundred'.

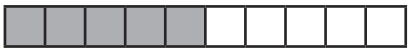

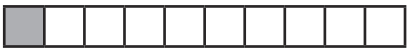

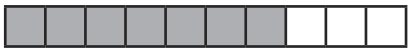

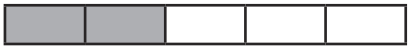

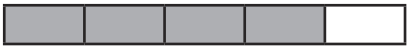

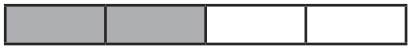

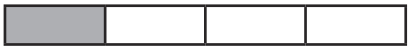

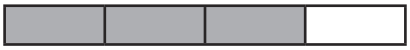

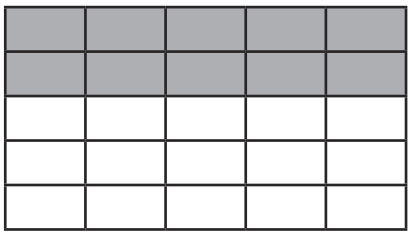

Write the percentage represented by the following:

Visual Representations of Percentages

Aim: I can recognise a percentage relates to 'number of parts per hundred'.

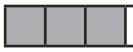

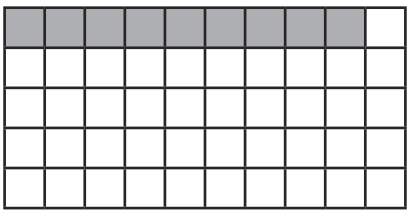

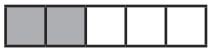

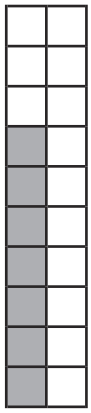

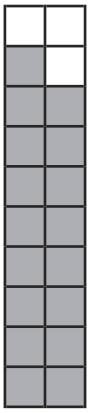

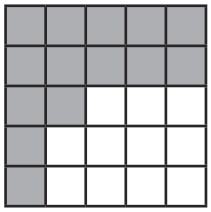

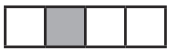

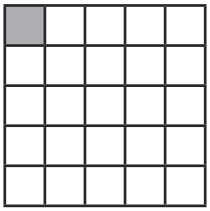

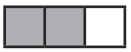

Write the percentage represented by the following:

Visual Representations of Percentages **Answers**

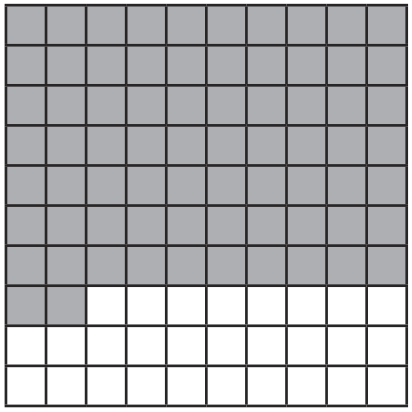

72%

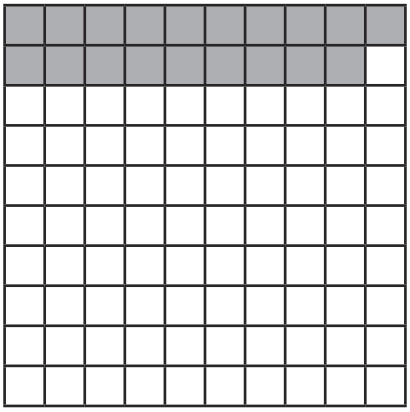

19%

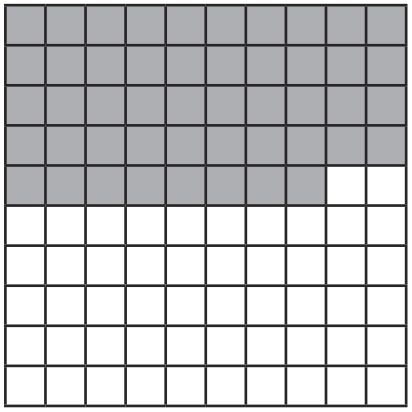

48%

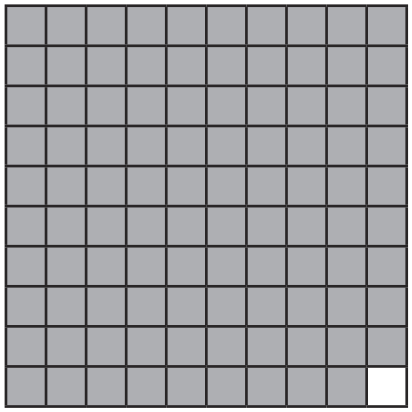

99%

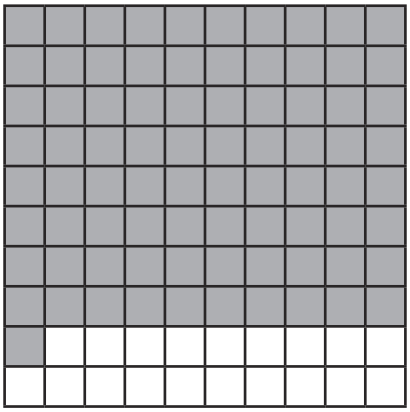

81%

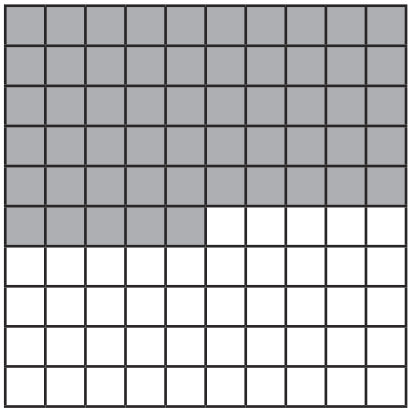

55%

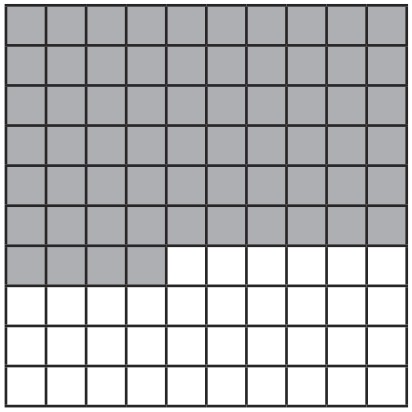

64%

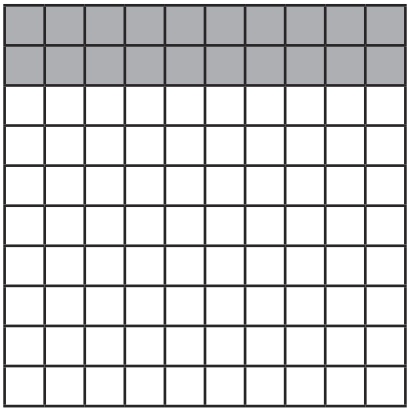

20%

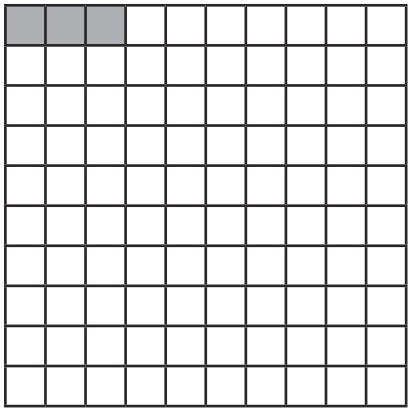

3%

Visual Representations of Percentages **Answers**

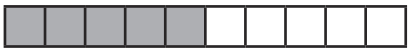

50%

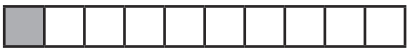

10%

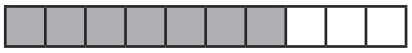

70%

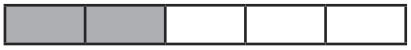

20%

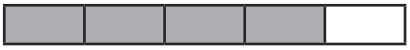

80%

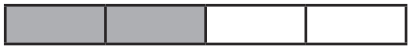

50%

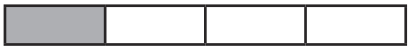

25%

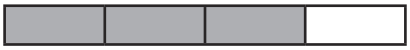

75%

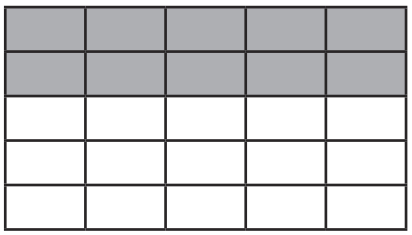

40%

Visual Representations of Percentages **Answers**

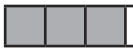

75%

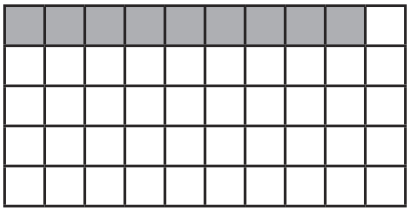

18%

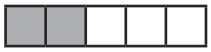

40%

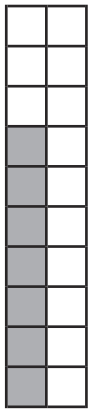

35%

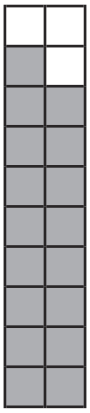

85%

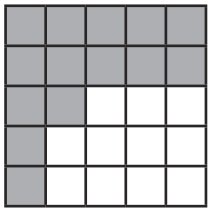

56%

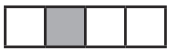

25%

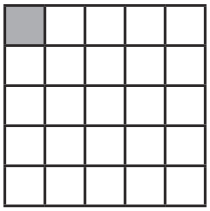

4%

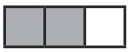

67%