Ladybird Doubles

Write the number sentence for each ladybird double.

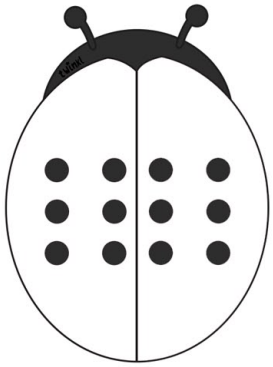

6+6= ___

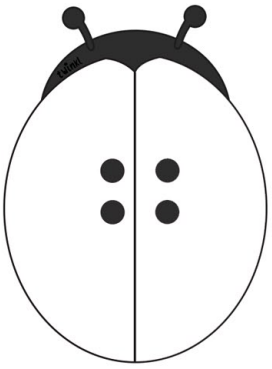

2+2= ___

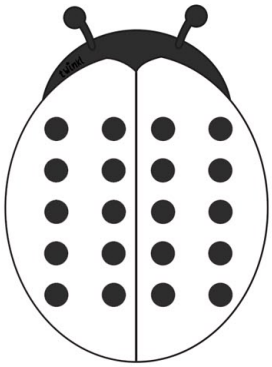

10+10= ___

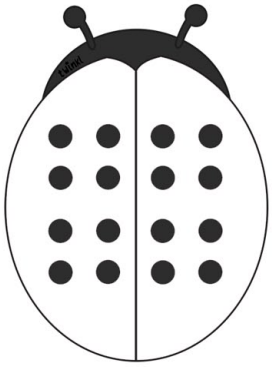

8+8= ___

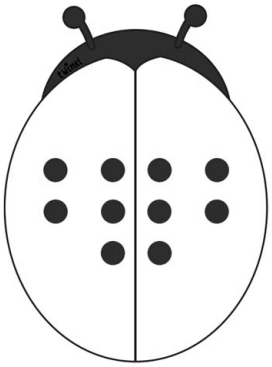

5+5= ___

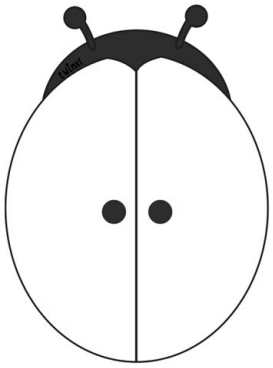

1+1= ___

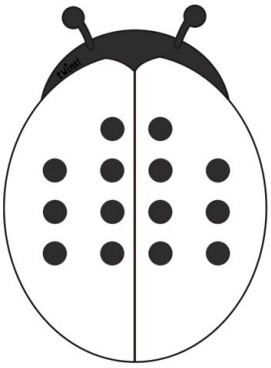

7+7= ___

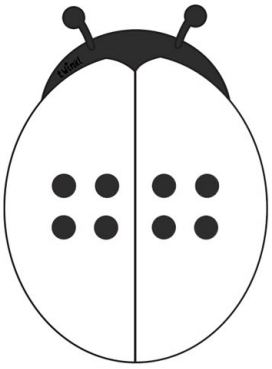

4+4= ___

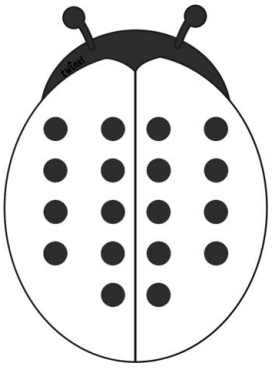

9+9= ___

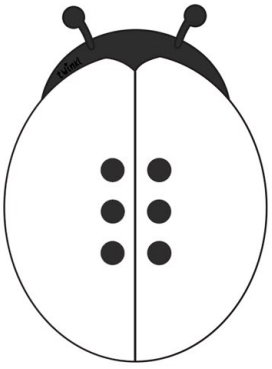

3+3= ___

Ladybird Doubles

Write the number sentence for each ladybird double.

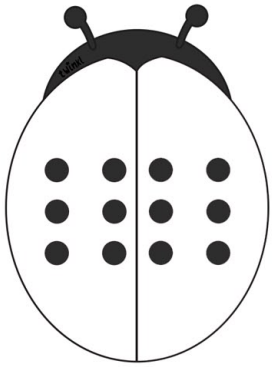

Double 6 is __

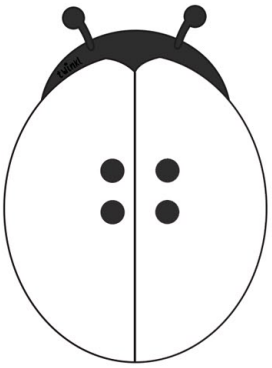

Double 2 is __

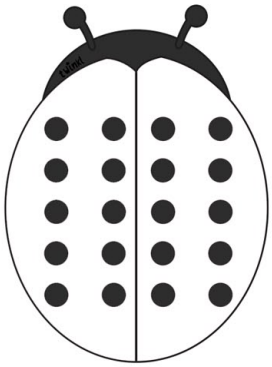

Double 10 is __

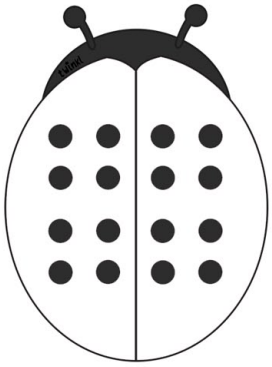

Double 8 is __

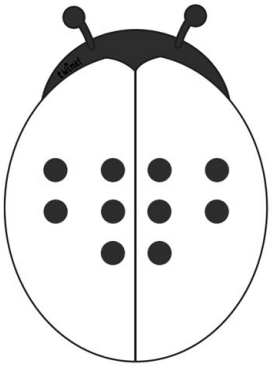

Double 5 is __

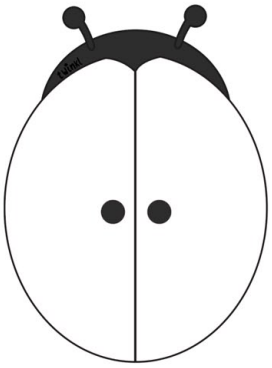

Double 1 is __

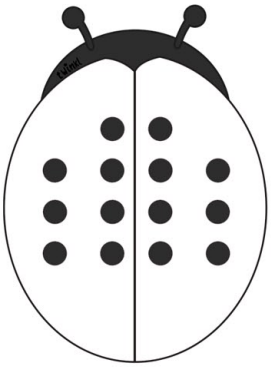

Double 7 is __

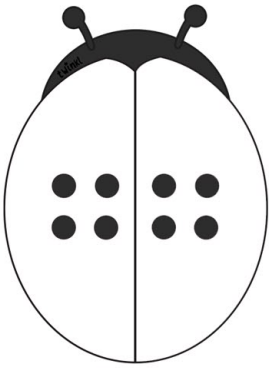

Double 4 is __

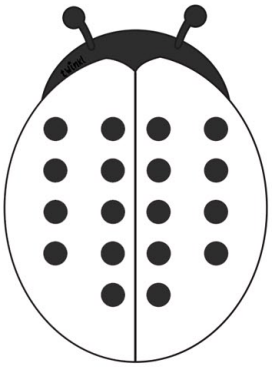

Double 9 is __

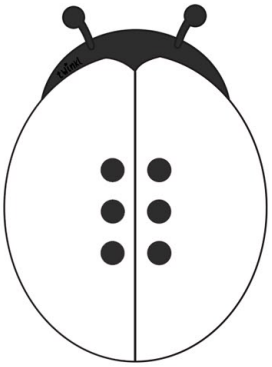

Double 3 is __

Ladybird Doubles

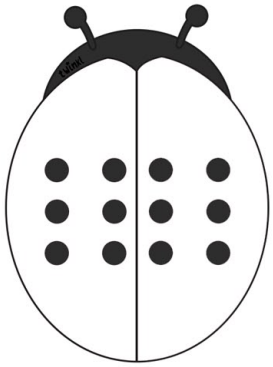

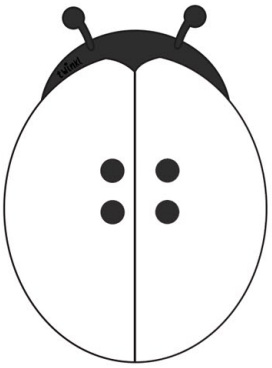

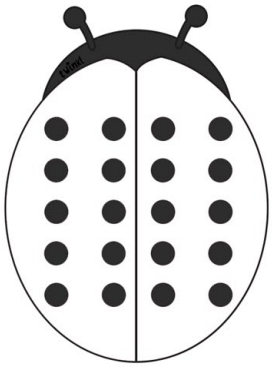

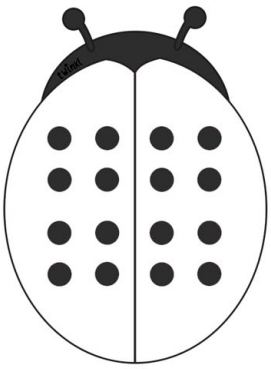

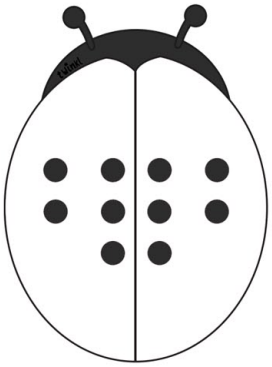

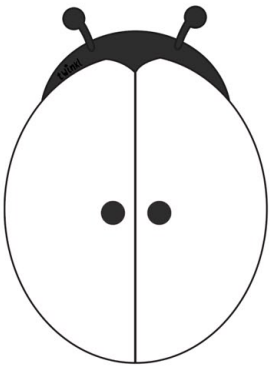

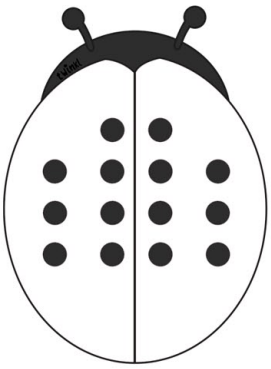

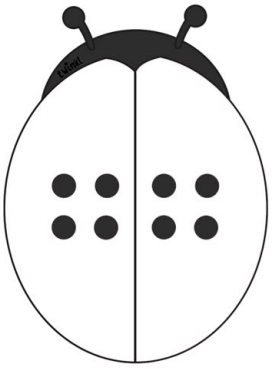

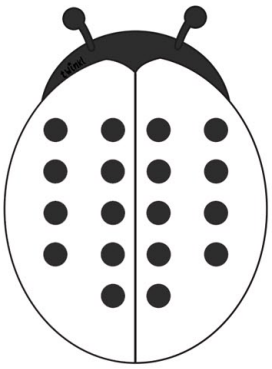

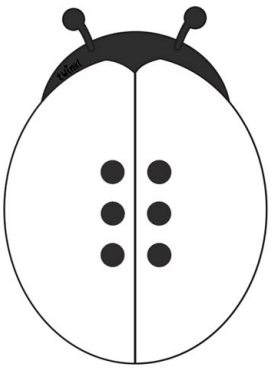

Write the number sentence for each ladybird double.